TABLE OF CONTENTS

ROUNDED SHAPES	pg 3
TRIANGLES	pg 22
QUADRILATERALS	pg 39
POLYGONS	pg 58

ROUNDED SHAPES

SHAPE PROFILE:

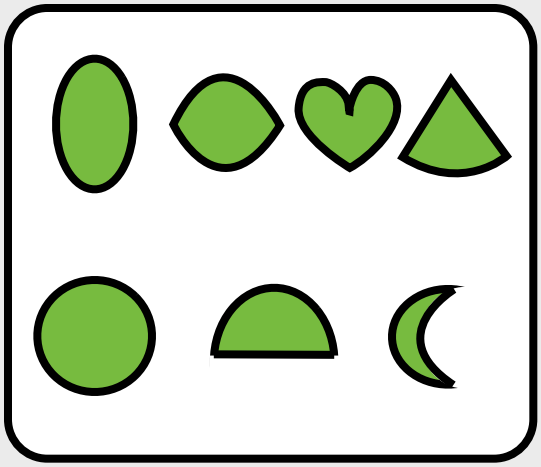

WHAT MAKES A ROUNDED SHAPE?

1. It must be a closed figure.
2. It must have at least 1 curved line.

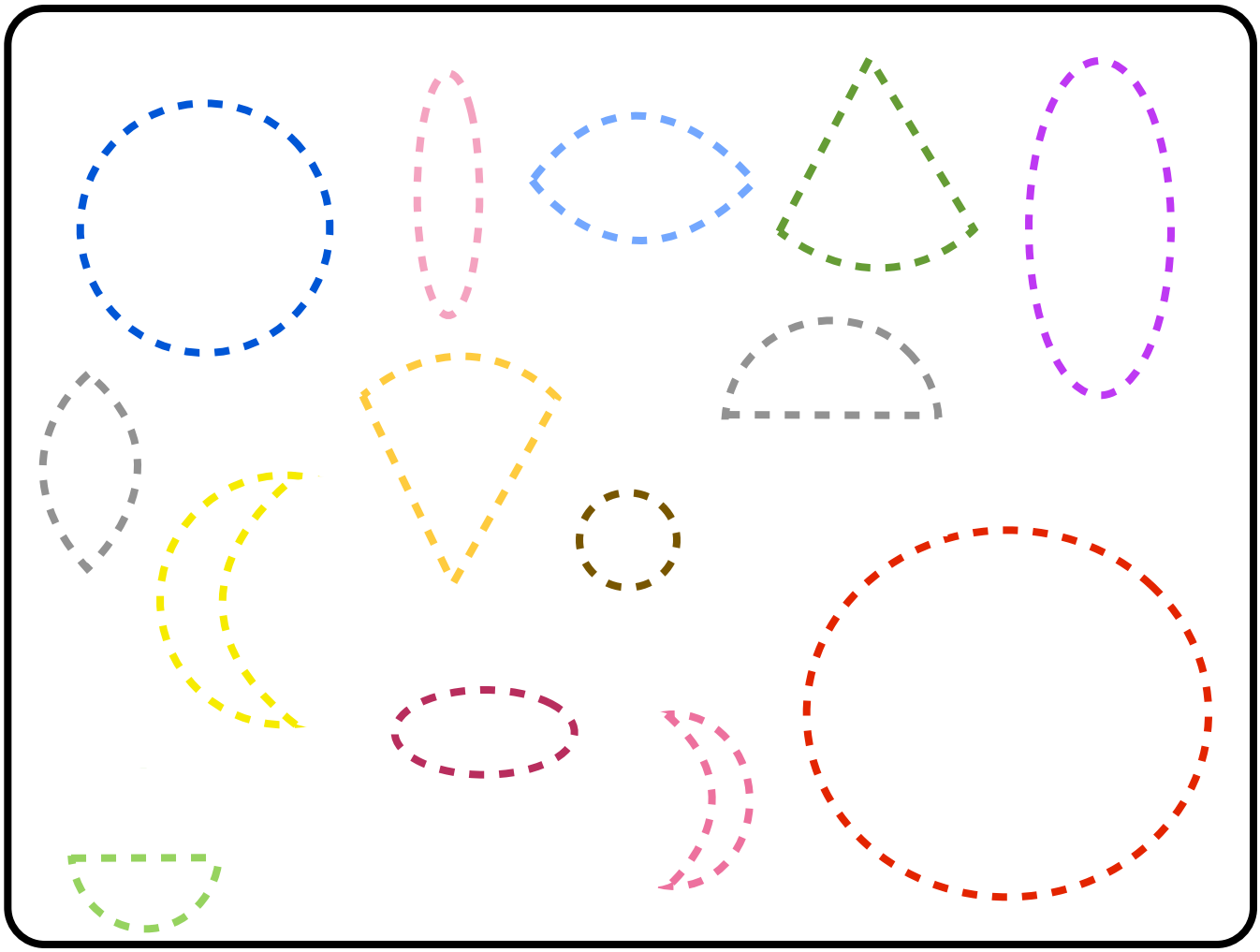

DIRECTIONS: Trace all of the rounded shapes and then color them in.

CIRCLES

SHAPE PROFILE:

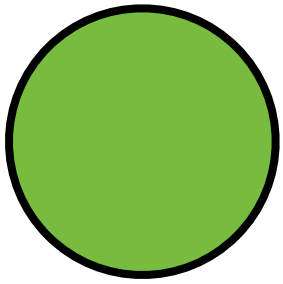

WHAT MAKES A CIRCLE?

1. It must be a closed figure.
2. It must have only 1 continuous curved line.
3. All points on the outer line are exactly the same distance from the center point.
4. It is perfectly round.

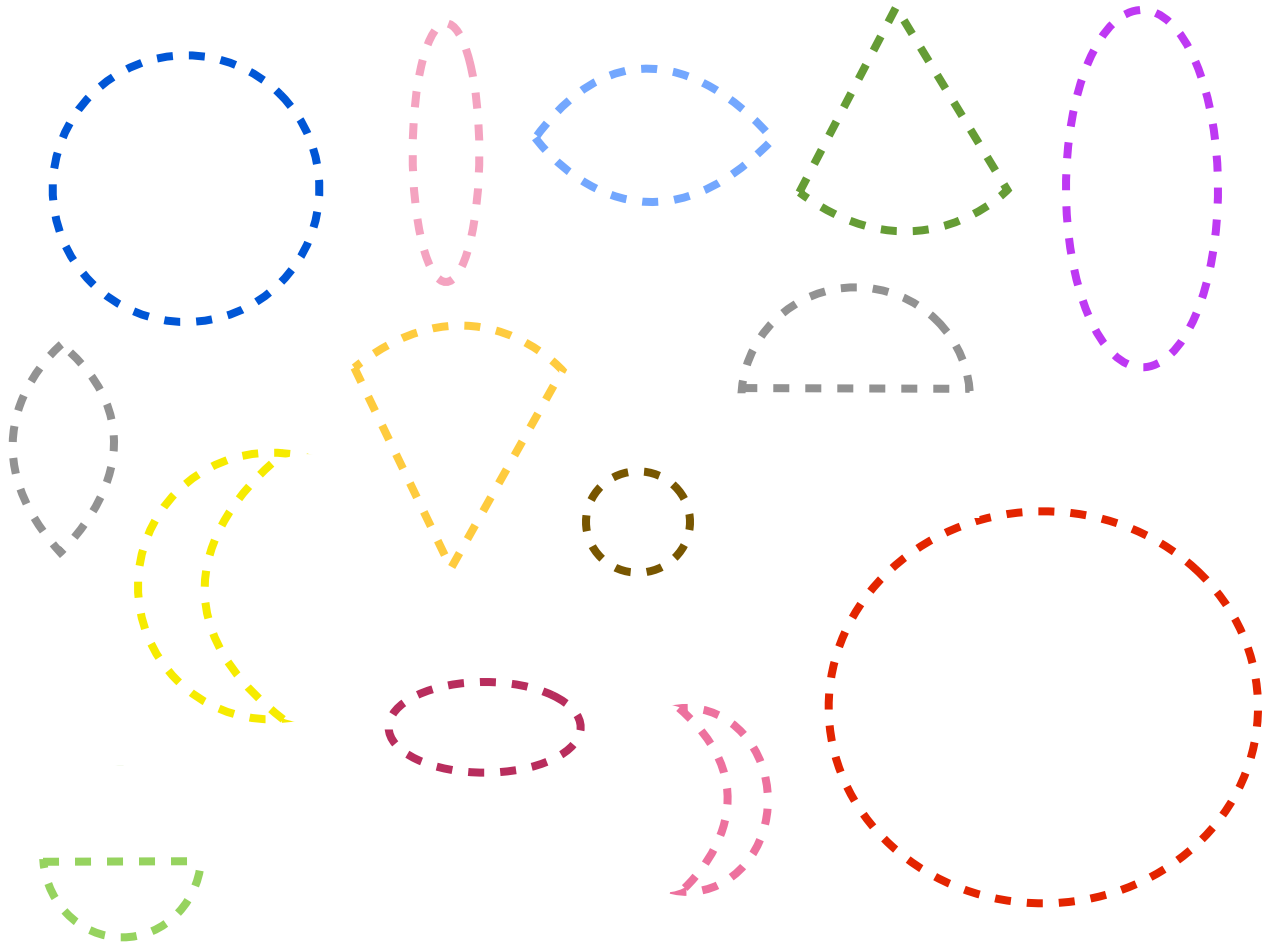

DIRECTIONS: Trace and color in ONLY the circles.

CIRCLES

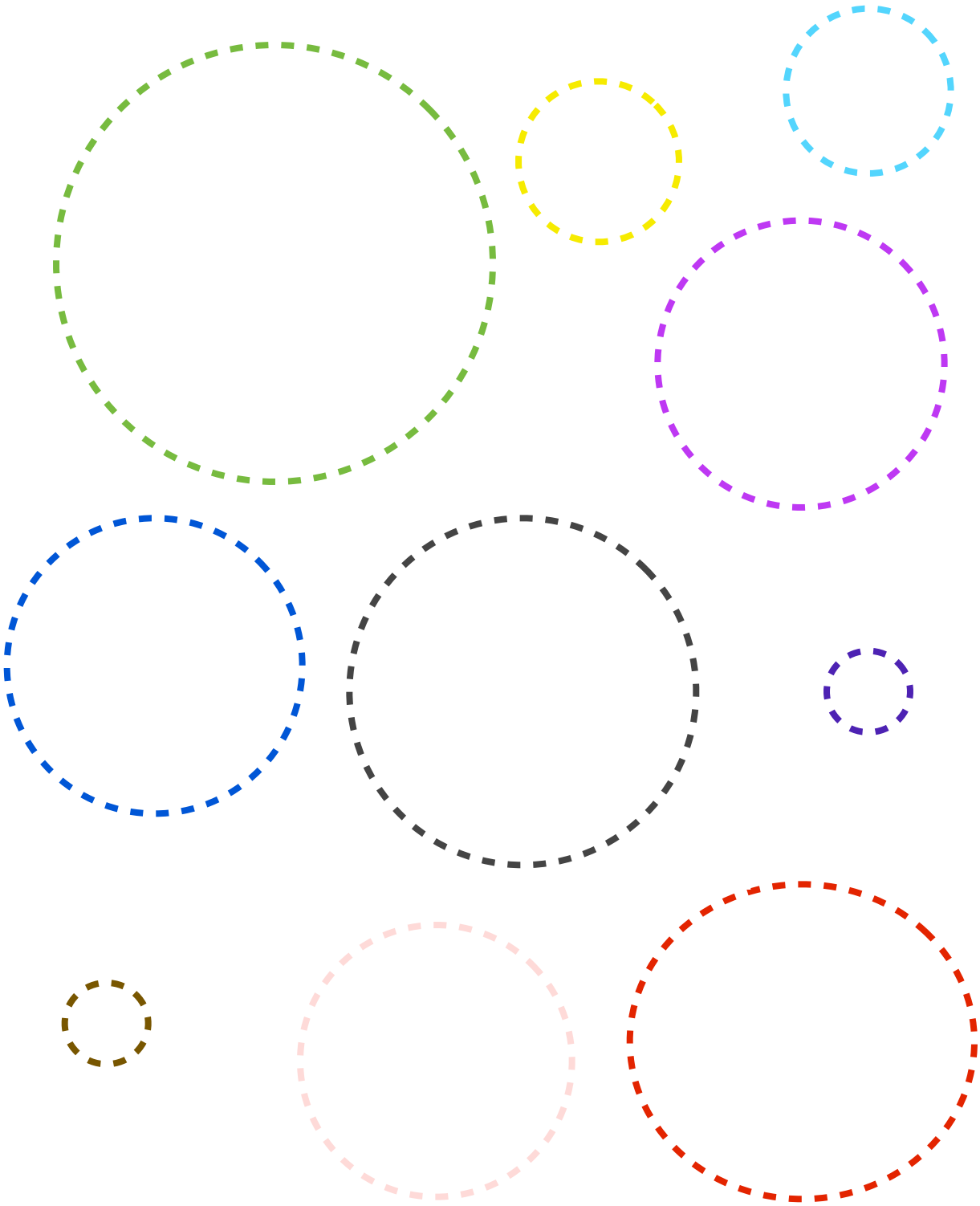

DIRECTIONS: Trace and color in the circles.

OVALS

SHAPE PROFILE:

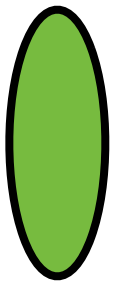

WHAT MAKES AN OVAL?

1. It must be a closed figure.
2. It must have only 1 continuous curved line.
3. It is not perfectly round.

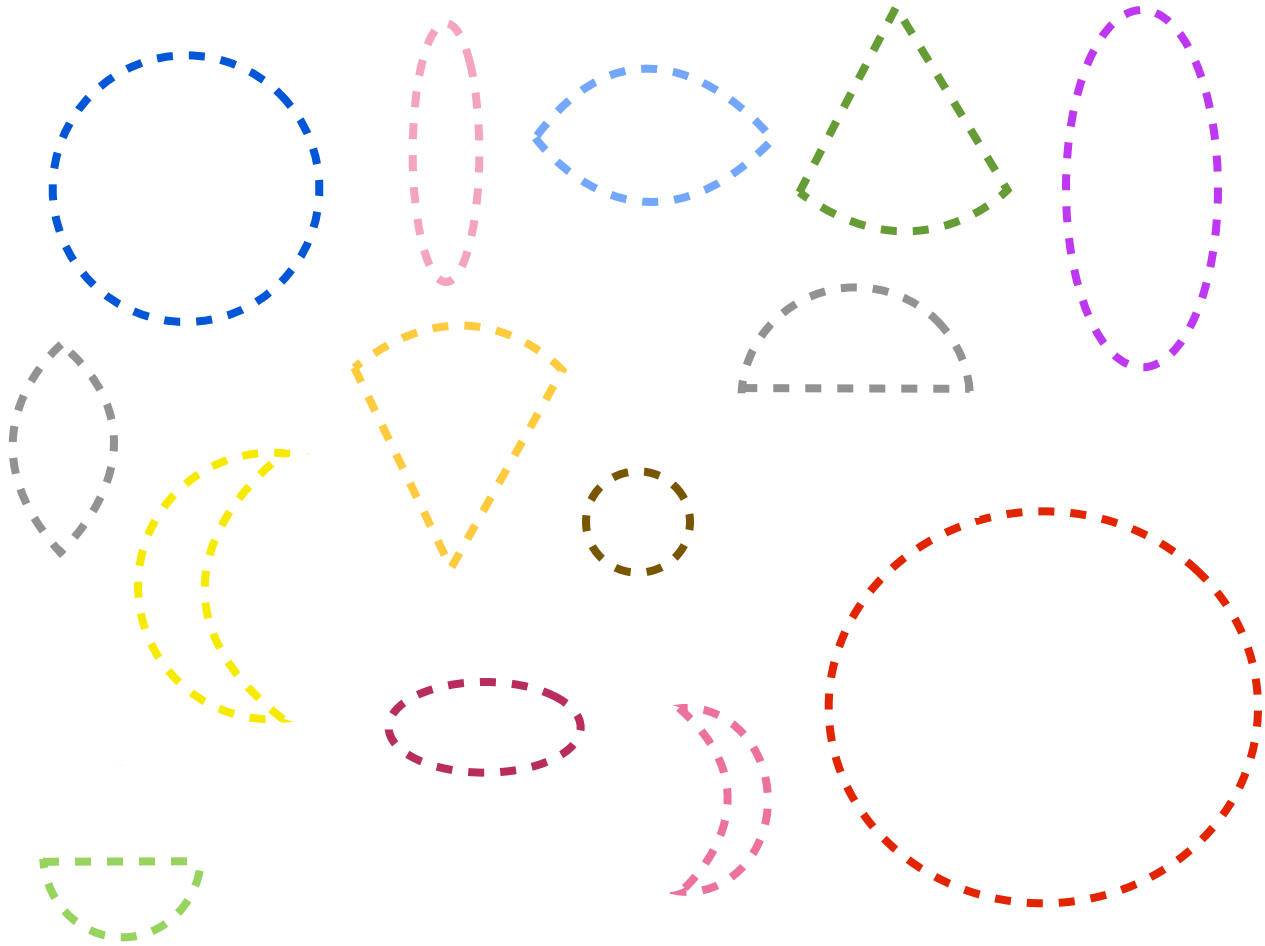

DIRECTIONS: Trace and color in ONLY the ovals.

OVALS

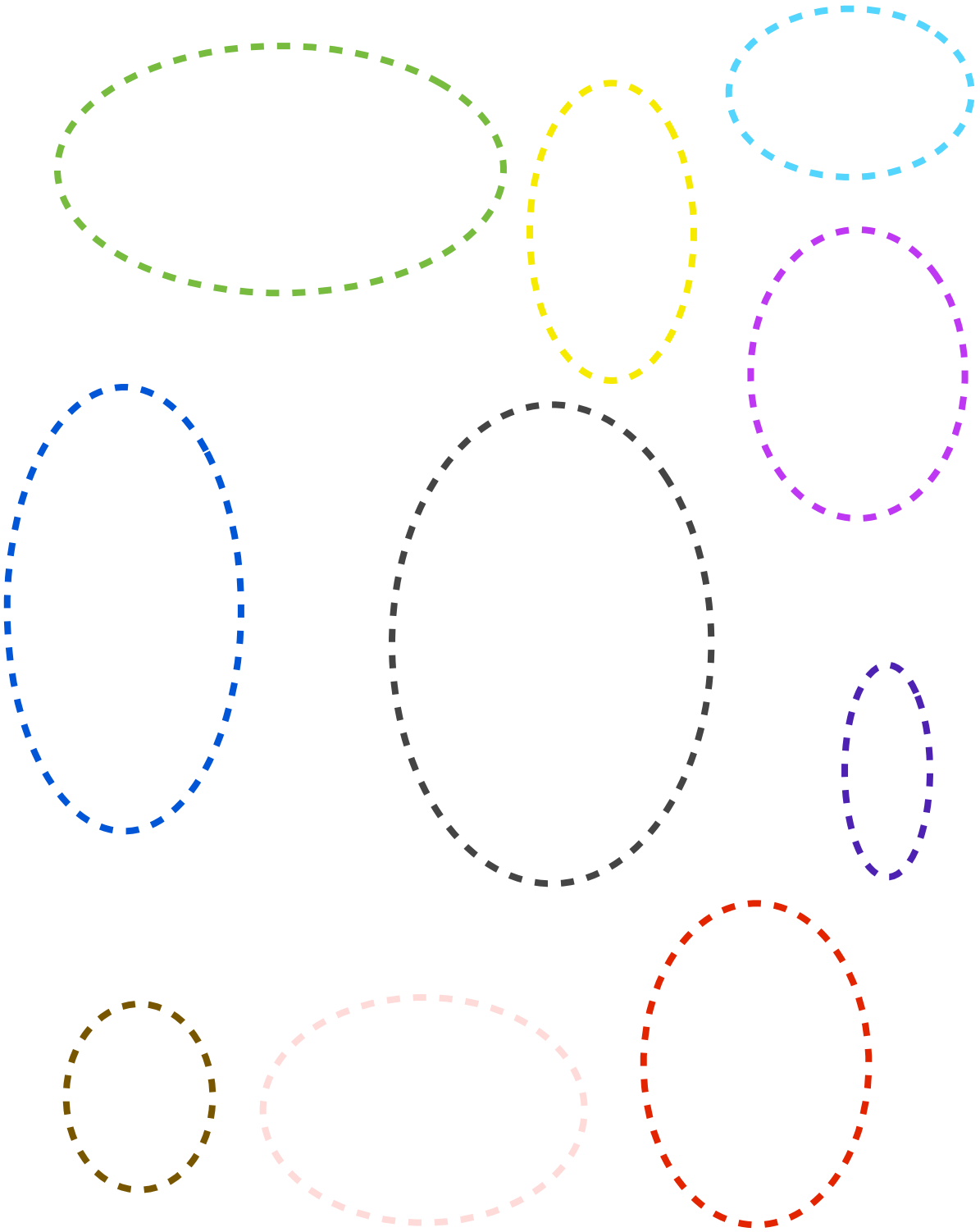

DIRECTIONS: Trace and color in the ovals.

LENSES

SHAPE PROFILE:

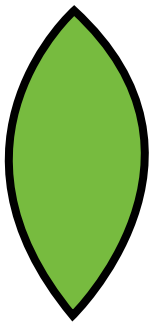

WHAT MAKES A LENS?

1. It must be a closed figure.
2. It must have only 2 curved lines that meet at points.
3. It is convex on both sides.

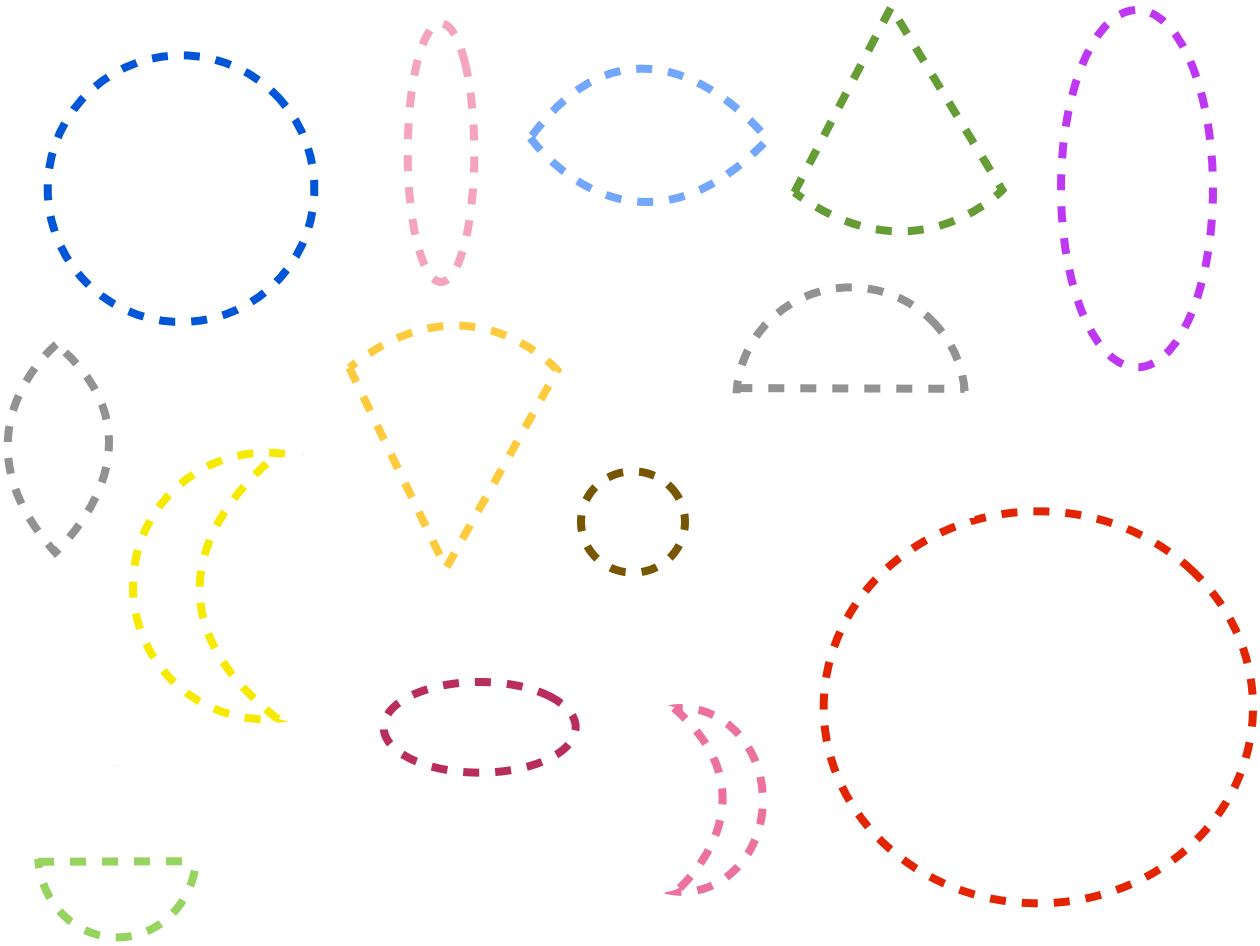

DIRECTIONS: Trace and color in ONLY the lenses.

LENSES

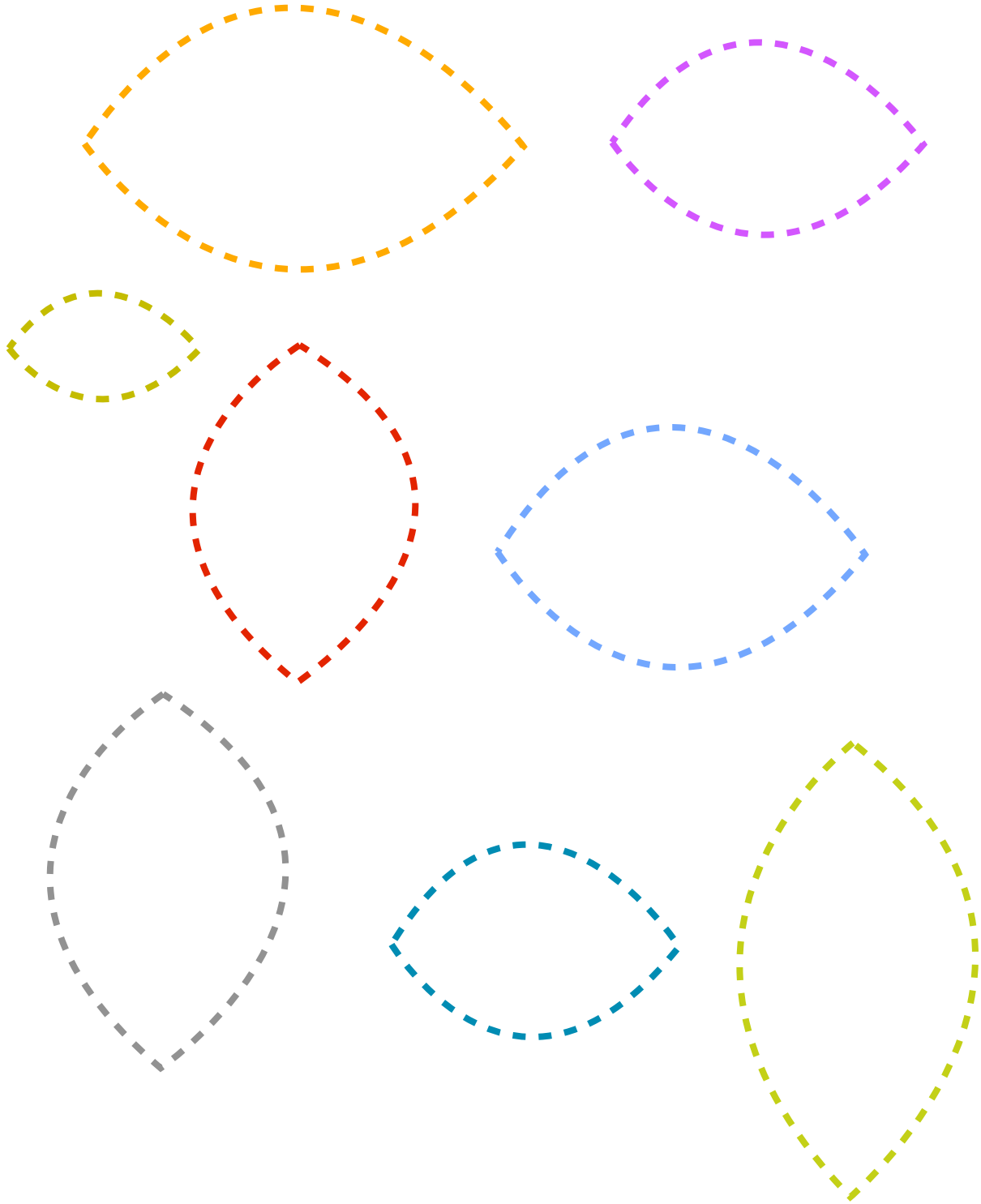

DIRECTIONS: Trace and color in the lenses.

CRESCENTS

SHAPE PROFILE:

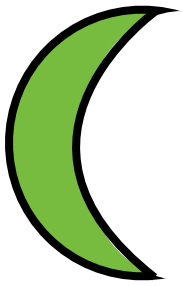

WHAT MAKES A CRESCENT?

1. It must be a closed figure.
2. It must have only 2 curved lines that meet at points.
3. It is concave.
4. It is a piece of a circle or oval.

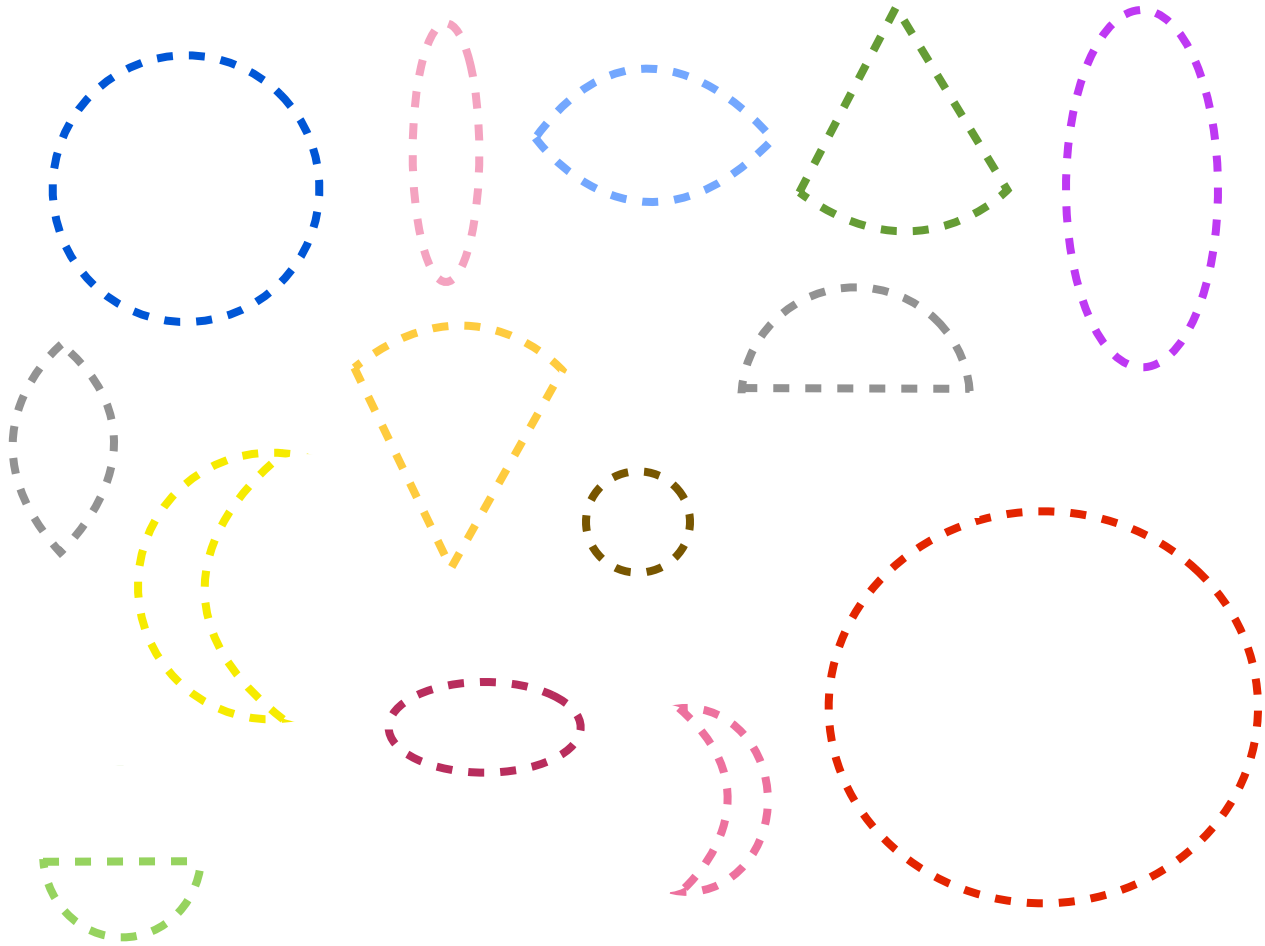

DIRECTIONS: Trace and color in ONLY the crescents.

CRESCENTS

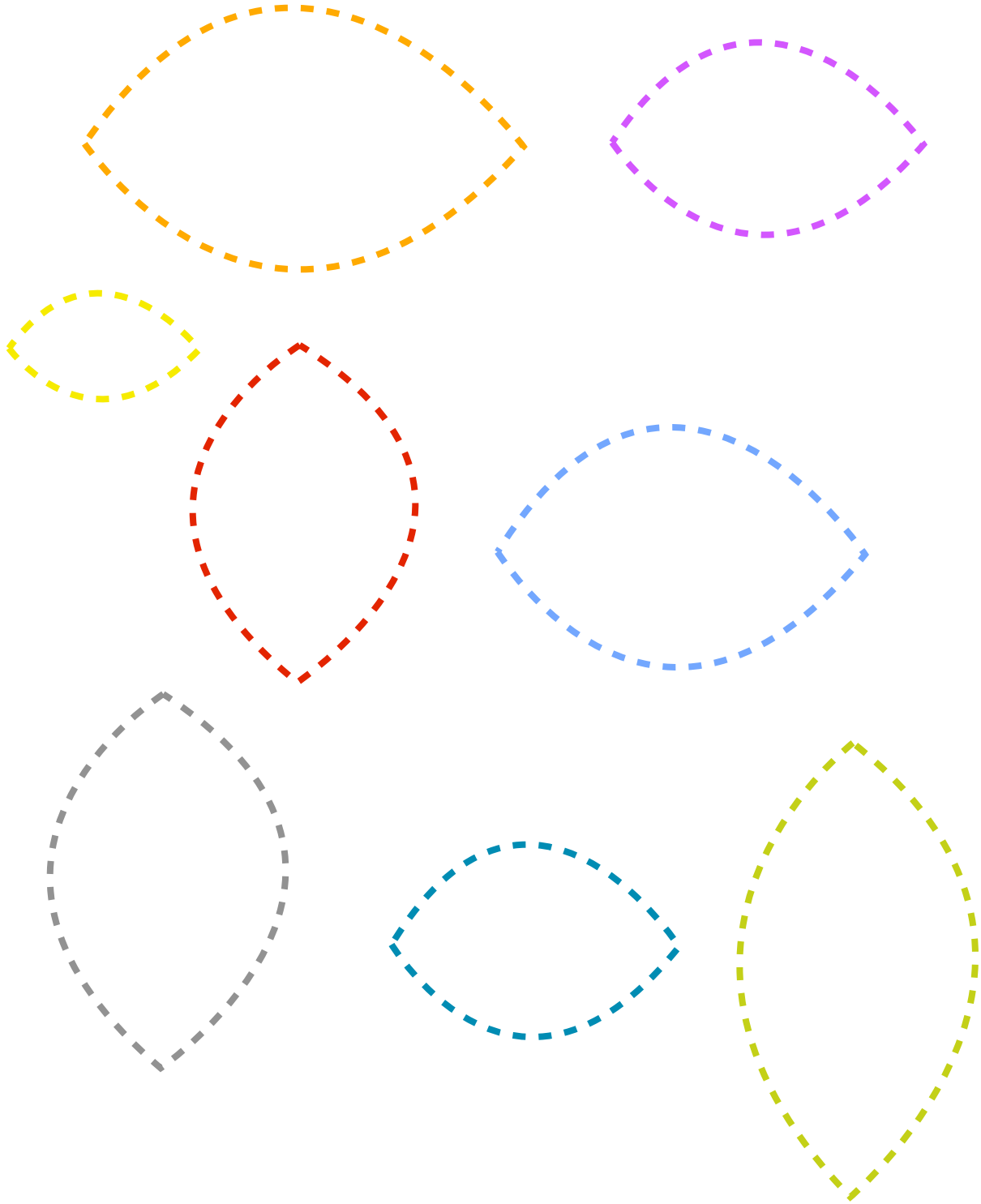

DIRECTIONS: Trace and color in the lenses.

SEMICIRCLES

SHAPE PROFILE:

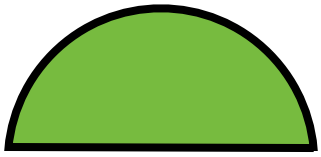

WHAT MAKES A CRESCENT?

1. It must be a closed figure.
2. It must have 1 straight line and 1 curved line.
3. It is half of a circle.

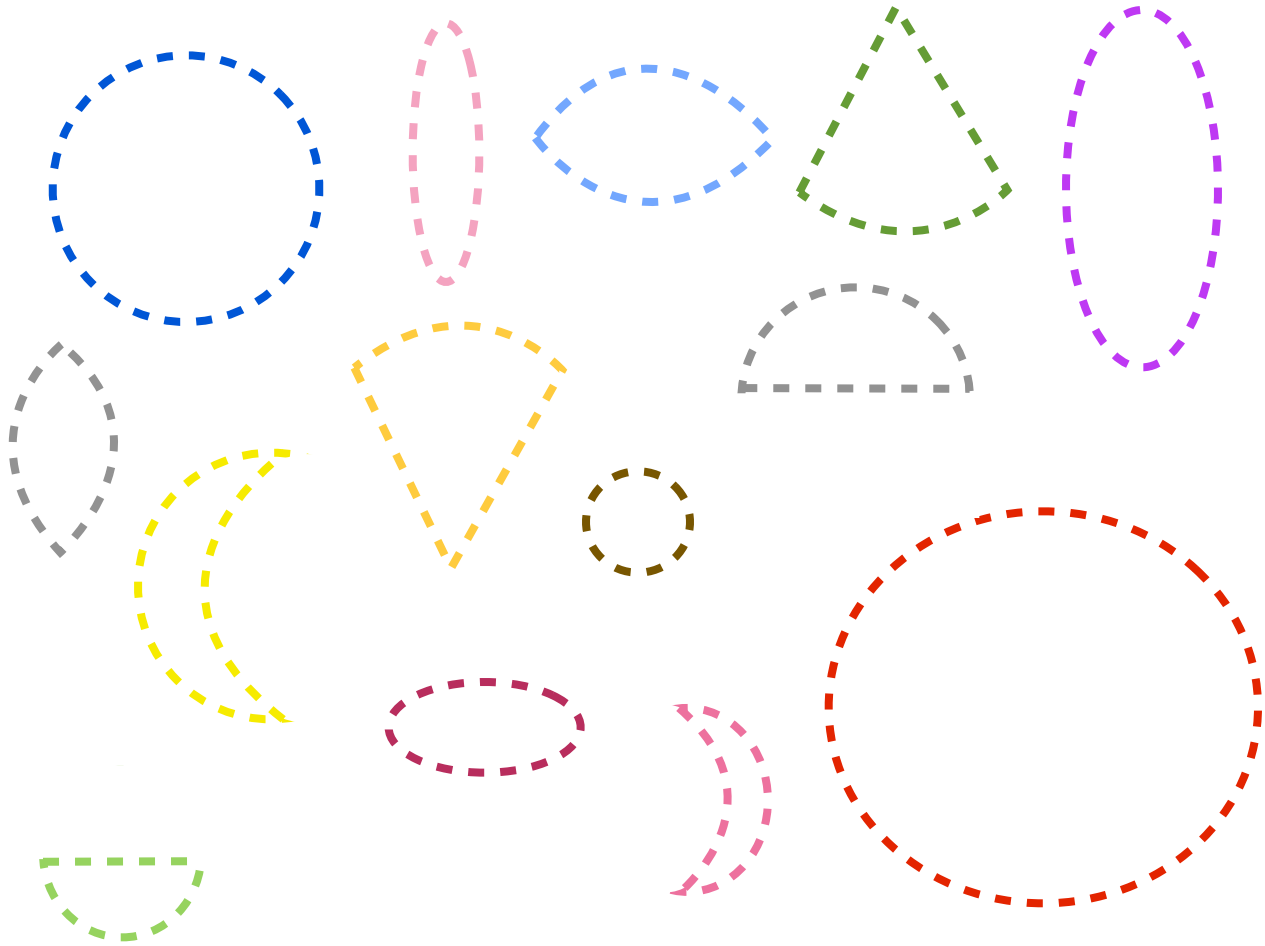

DIRECTIONS: Trace and color in ONLY the semicircles.

SEMICIRCLES

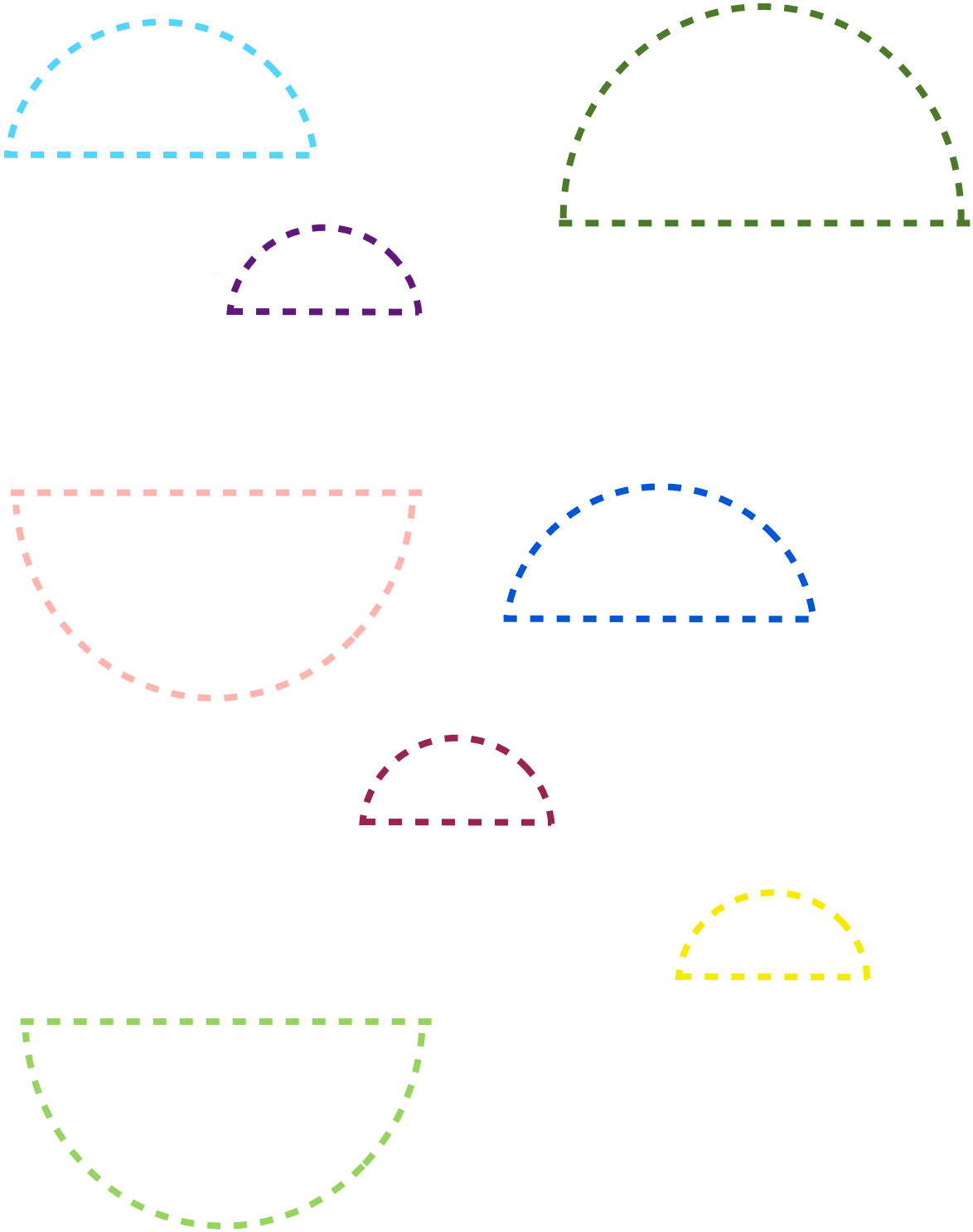

DIRECTIONS: Trace and color in the semicircles.

WEDGES

SHAPE PROFILE:

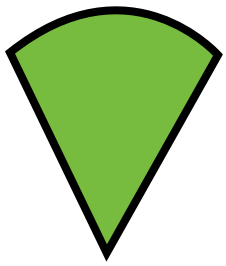

WHAT MAKES A CRESCENT?

1. It must be a closed figure.
2. It must have 2 straight lines and 1 curved line.
3. It is a piece of a circle.

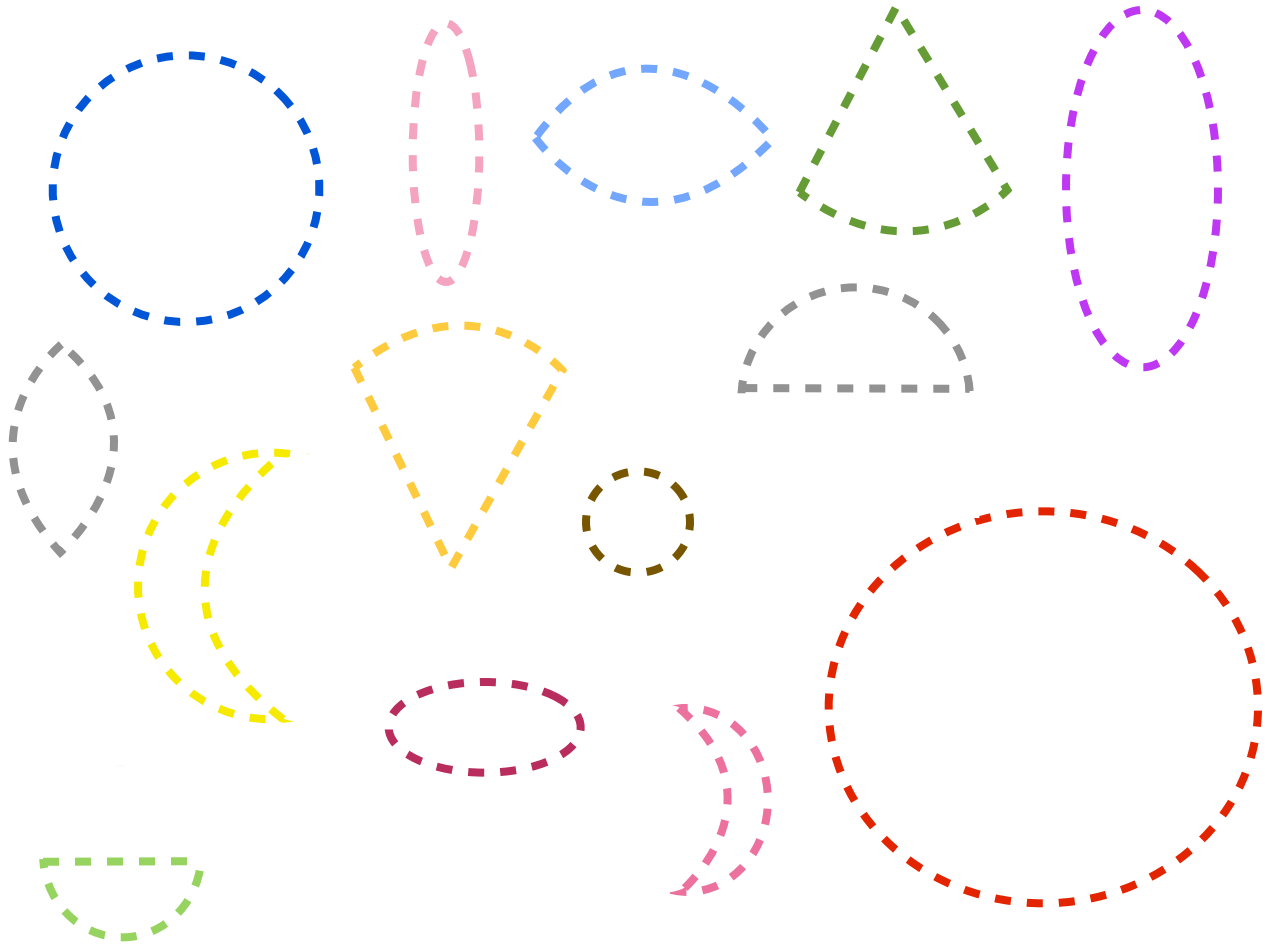

DIRECTIONS: Trace and color in ONLY the wedges.

WEDGES

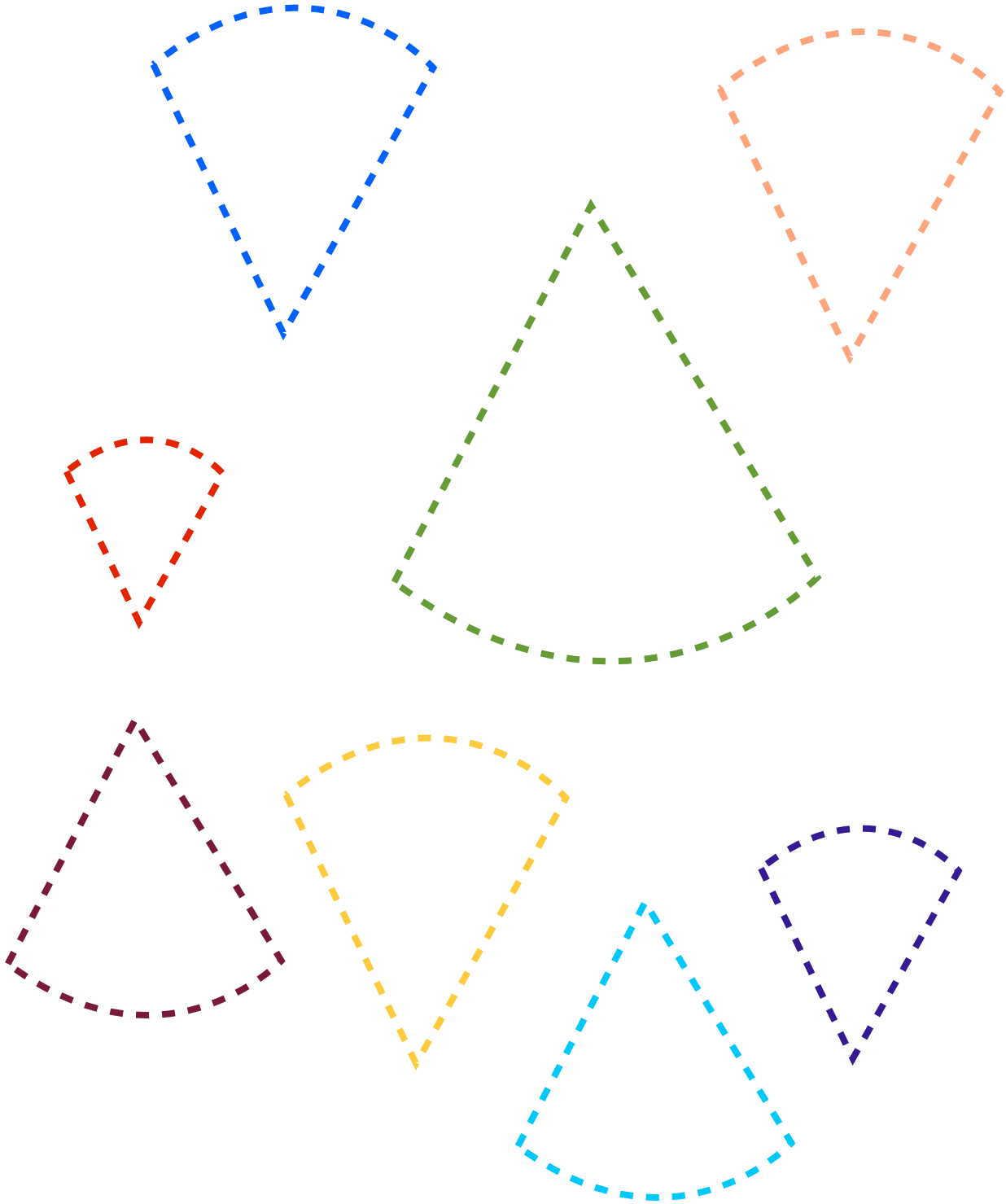

DIRECTIONS: Trace and color in the wedges.

HEARTS

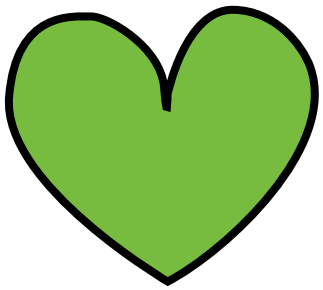

SHAPE PROFILE:

WHAT MAKES A HEART?

1. It must be a closed figure.
2. It must have 2 curved lines.
3. It comes together at a point on one end.
4. It is concave on one end.

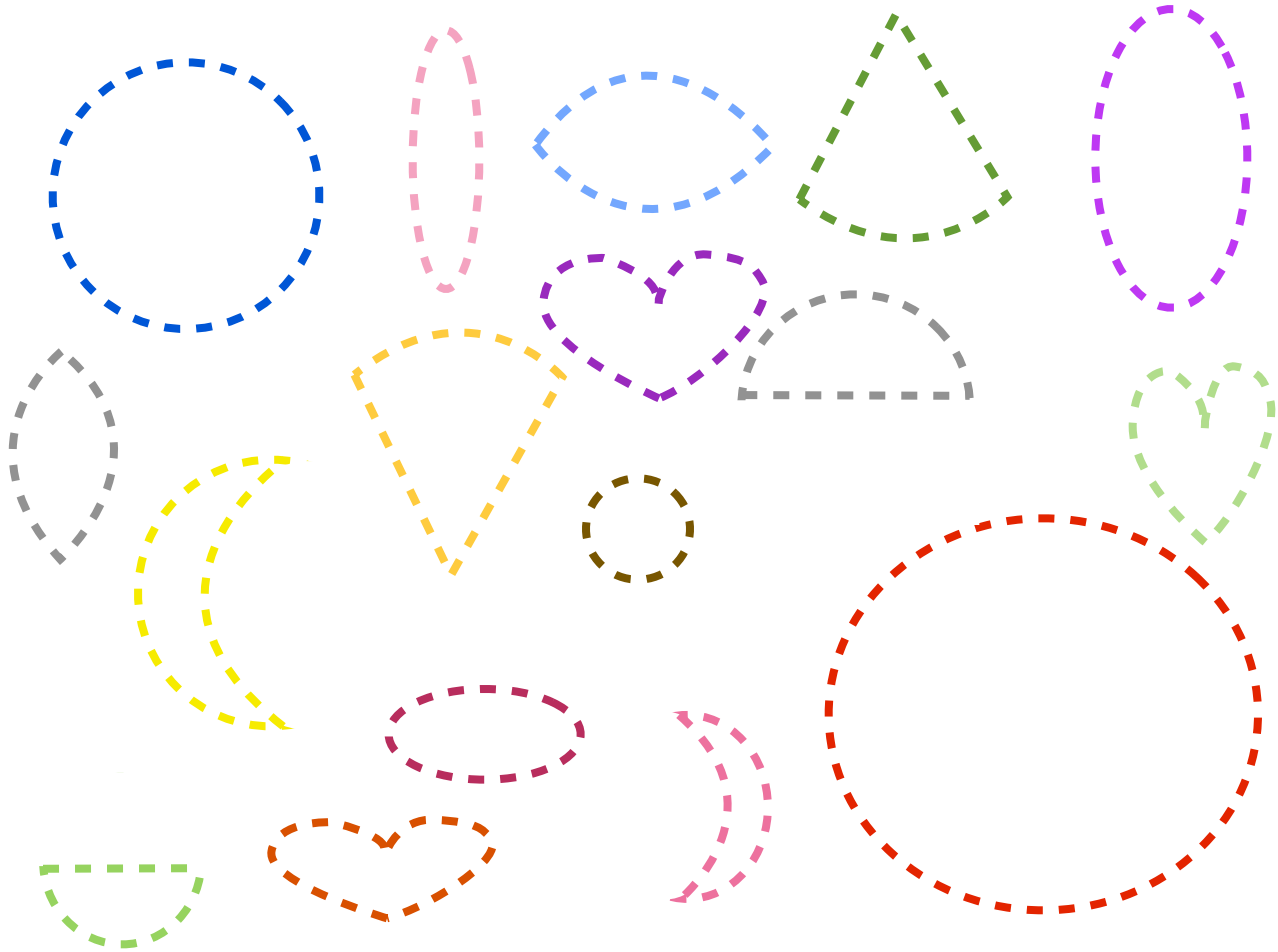

DIRECTIONS: Trace and color in ONLY the wedges.

HEARTS

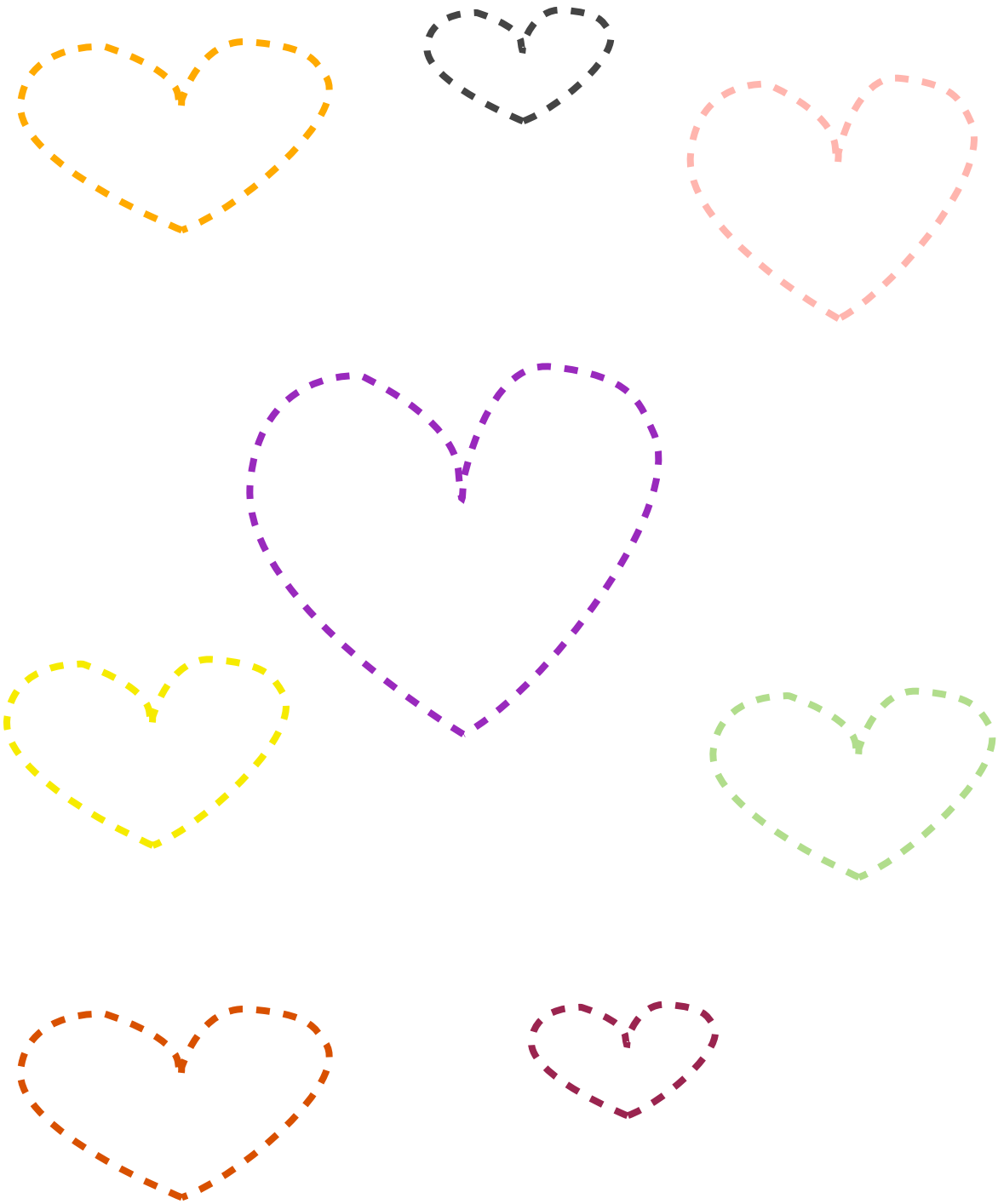

DIRECTIONS: Trace and color in the hearts.

ROUNDED SHAPES

DIRECTIONS: Draw an example of each shape.

CIRCLE:

OVAL:

LENS:

CRESCENT:

SEMICIRCLE:

WEDGE:

HEART:

DRAW YOUR OWN:

DRAW YOUR OWN:

ROUNDED SHAPES

DIRECTIONS: Trace one of each shape. Then draw two more on your own.

CIRCLES:

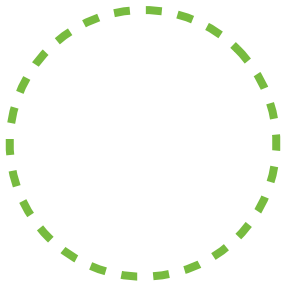

OVALS:

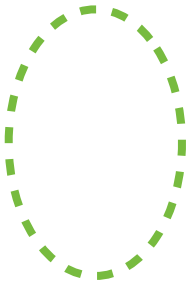

LENSES:

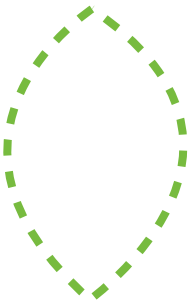

ROUNDED SHAPES

DIRECTIONS: Trace one of each shape. Then draw two more on your own.

CRESCENTS:

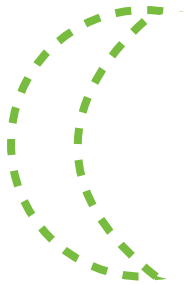

SEMICIRCLES:

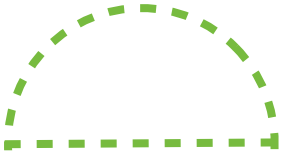

WEDGES:

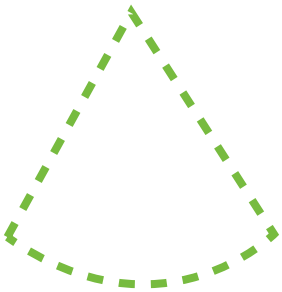

ROUNDED SHAPES

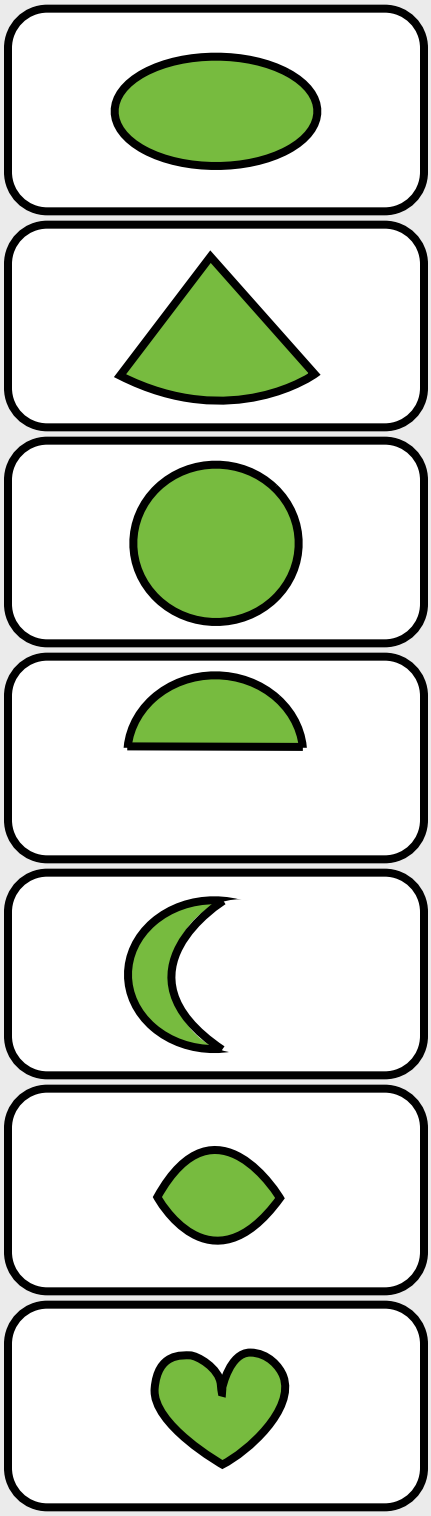

DIRECTIONS: Match the shapes to their names.

CIRCLE

OVAL

LENS

CRESCENT

SEMICIRCLE

WEDGE

HEART

TRIANGLES

SHAPE PROFILE:

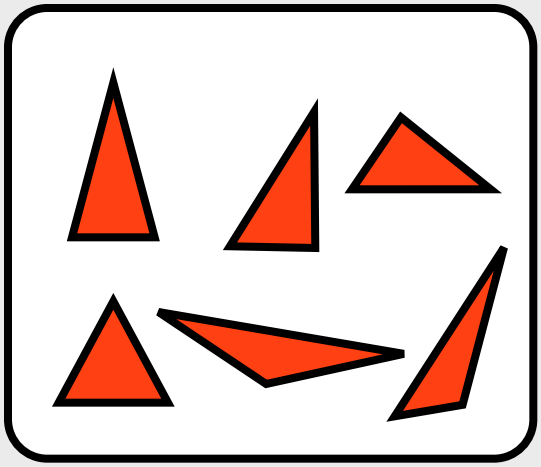

WHAT MAKES A TRIANGLE?

1. It must be a closed figure.
2. It must have 3 straight lines.
3. It must have 3 angles of any measure.
4. The interior angles add up to 180 degrees.

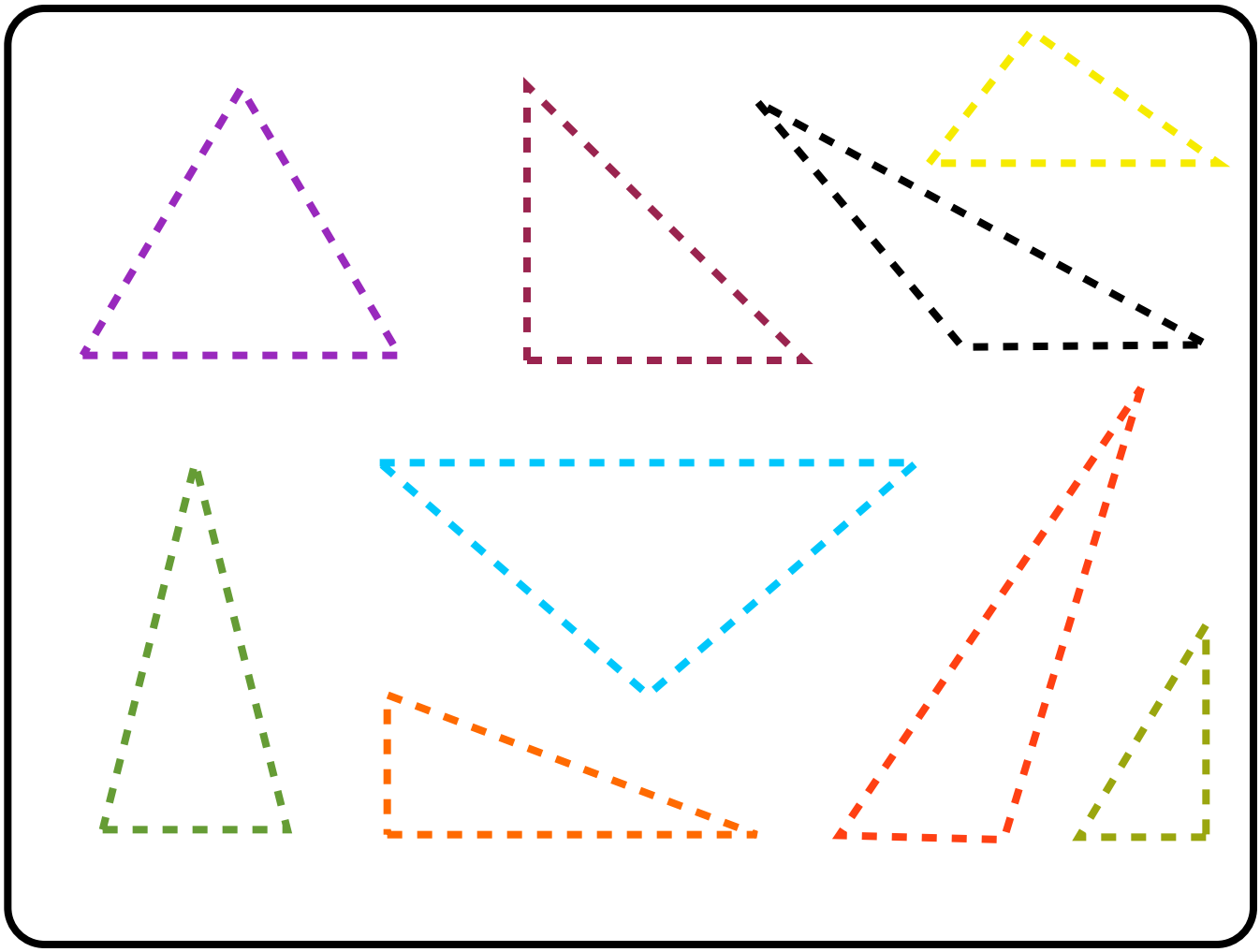

DIRECTIONS: Trace all of the triangles and then color them in.

ACUTE TRIANGLES

SHAPE PROFILE:

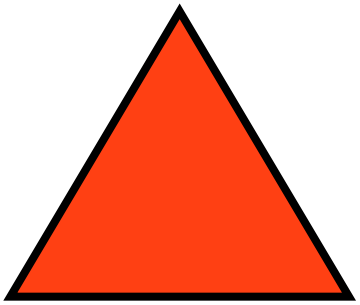

WHAT MAKES AN ACUTE TRIANGLE?

1. It must be a closed figure.
2. It must have 3 straight lines.
3. It must have 3 acute angles.
4. The interior angles add up to 180 degrees.

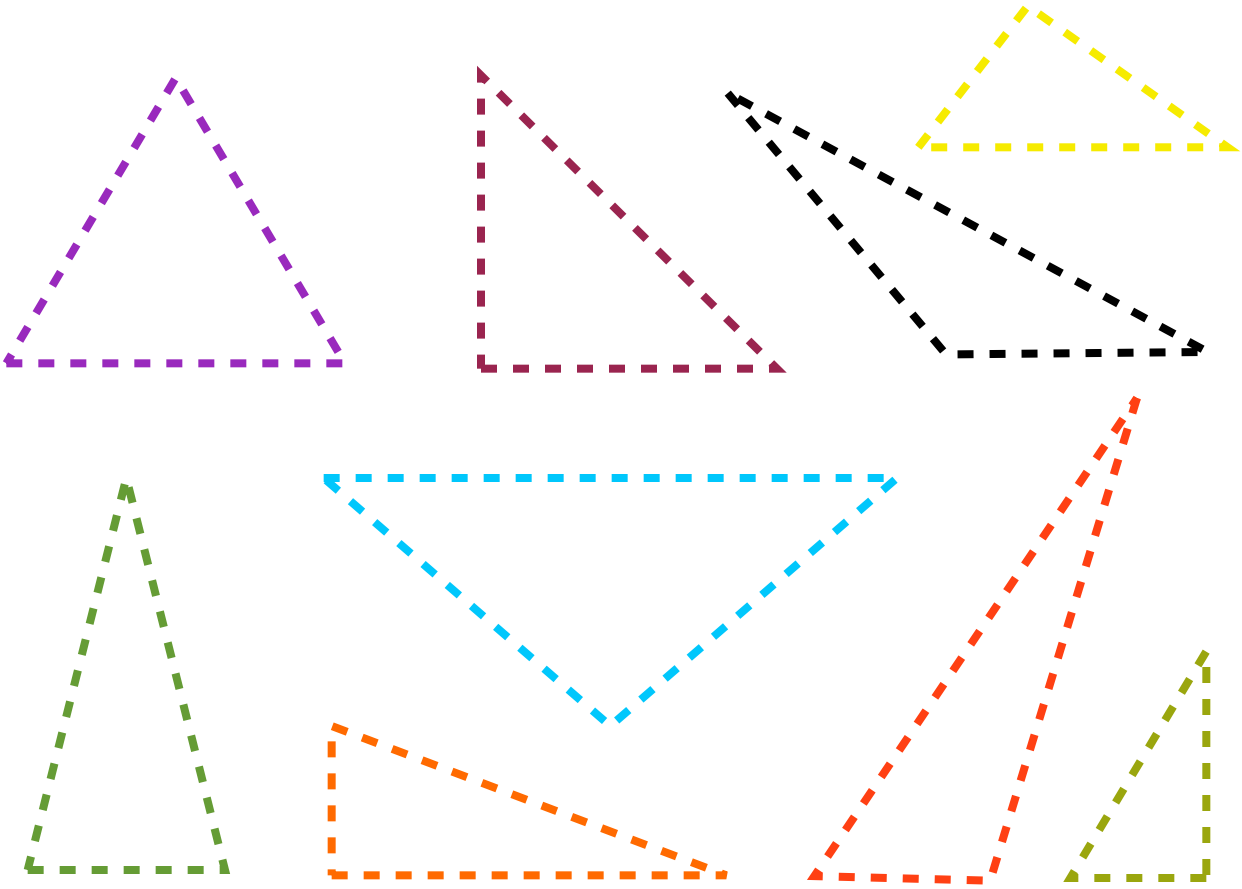

DIRECTIONS: Trace and color in ONLY the acute triangles.

ACUTE TRIANGLES

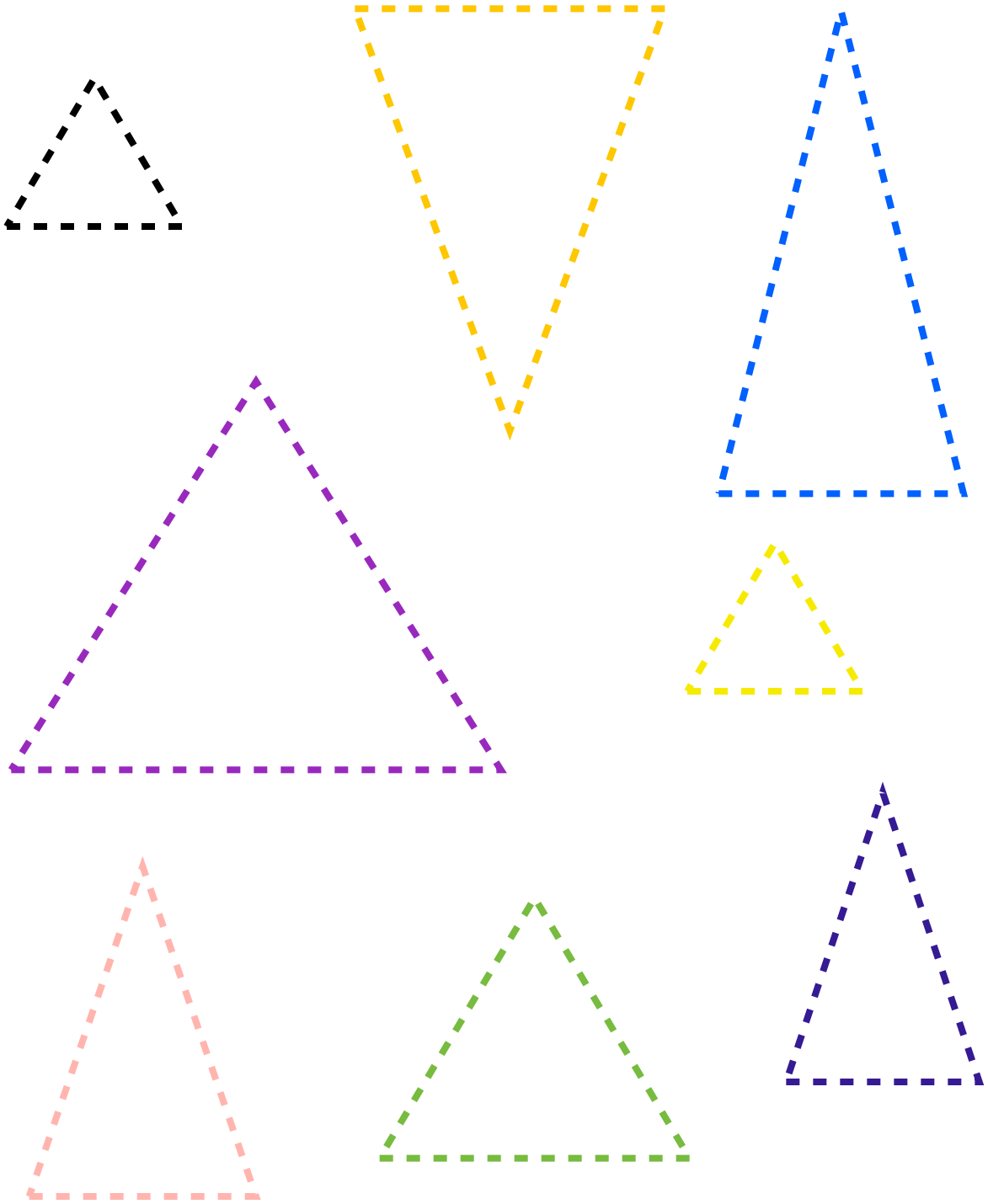

DIRECTIONS: Trace and color in the acute triangles.

RIGHT TRIANGLES

SHAPE PROFILE:

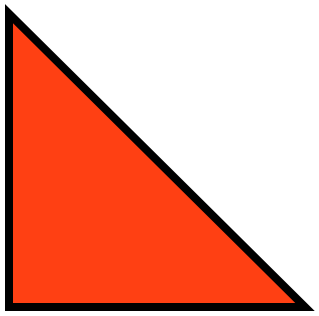

WHAT MAKES A RIGHT TRIANGLE?

1. It must be a closed figure.
2. It must have 3 straight lines.
3. It must have 1 right angle.
4. The interior angles add up to 180 degrees.

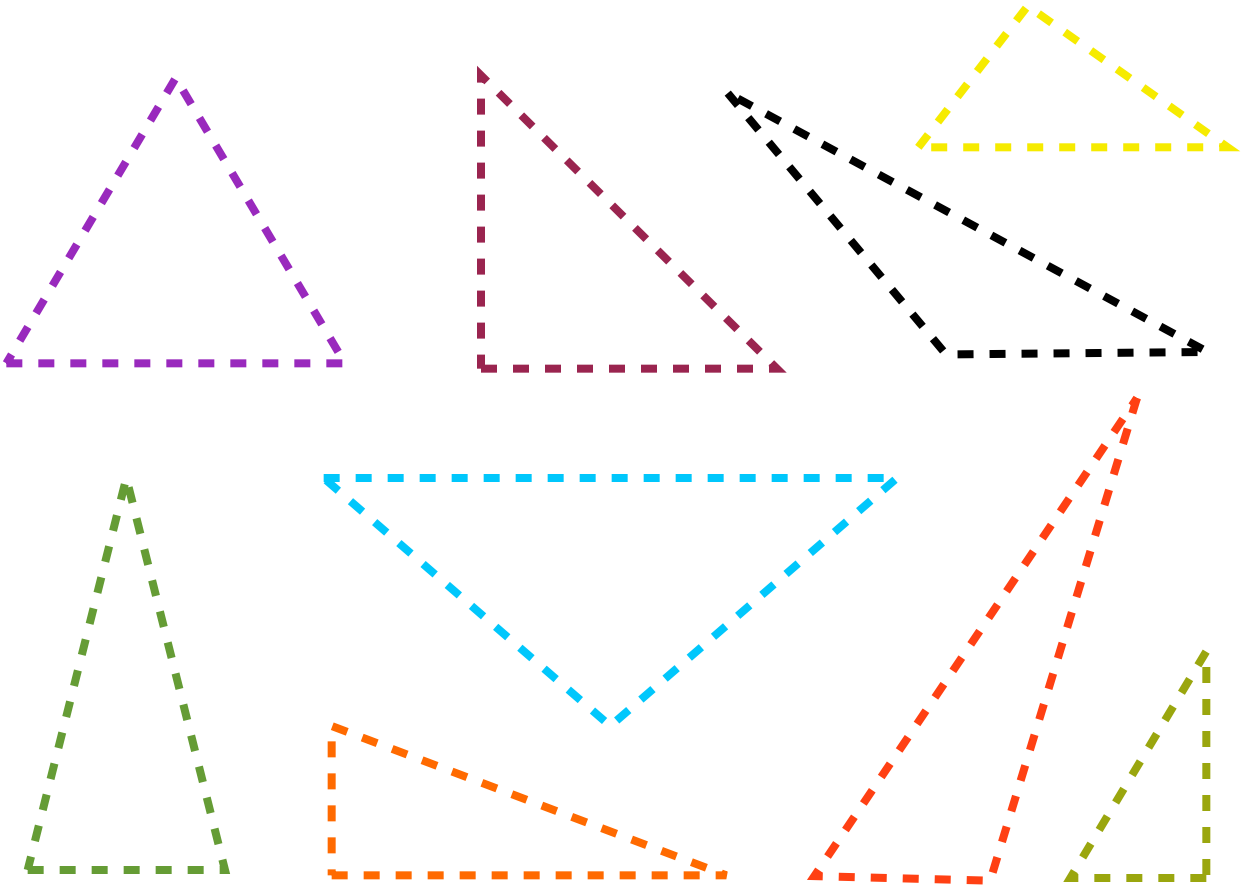

DIRECTIONS: Trace and color in ONLY the right triangles.

RIGHT TRIANGLES

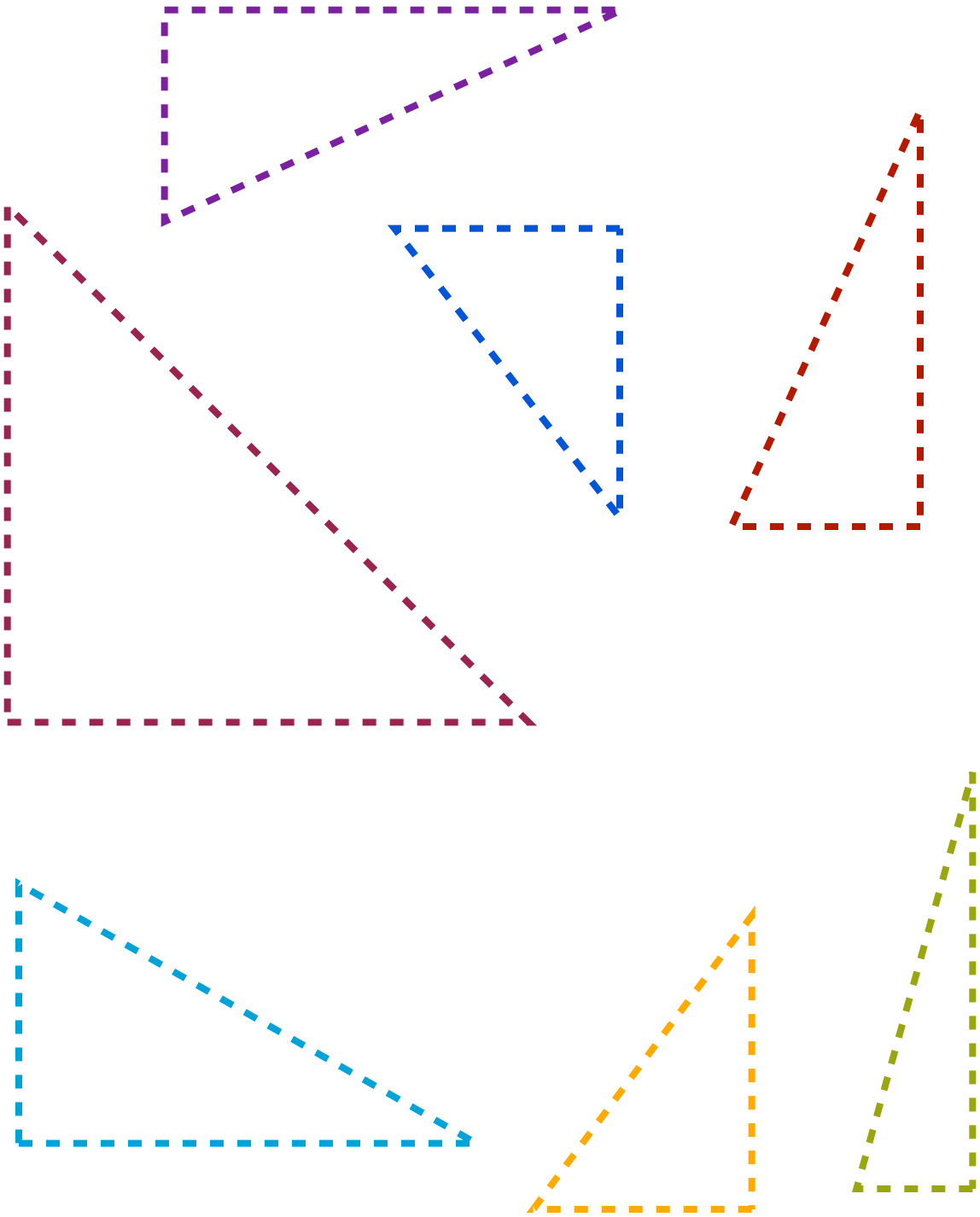

DIRECTIONS: Trace and color in the right triangles.

OBTUSE TRIANGLES

SHAPE PROFILE:

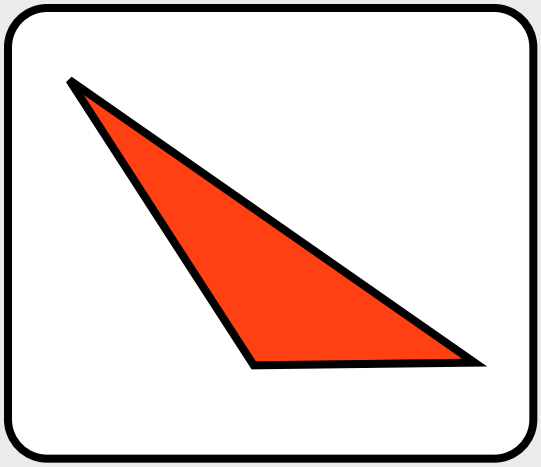

WHAT MAKES AN OBTUSE TRIANGLE?

1. It must be a closed figure.
2. It must have 3 straight lines.
3. It must have 1 obtuse angle.
4. The interior angles add up to 180 degrees.

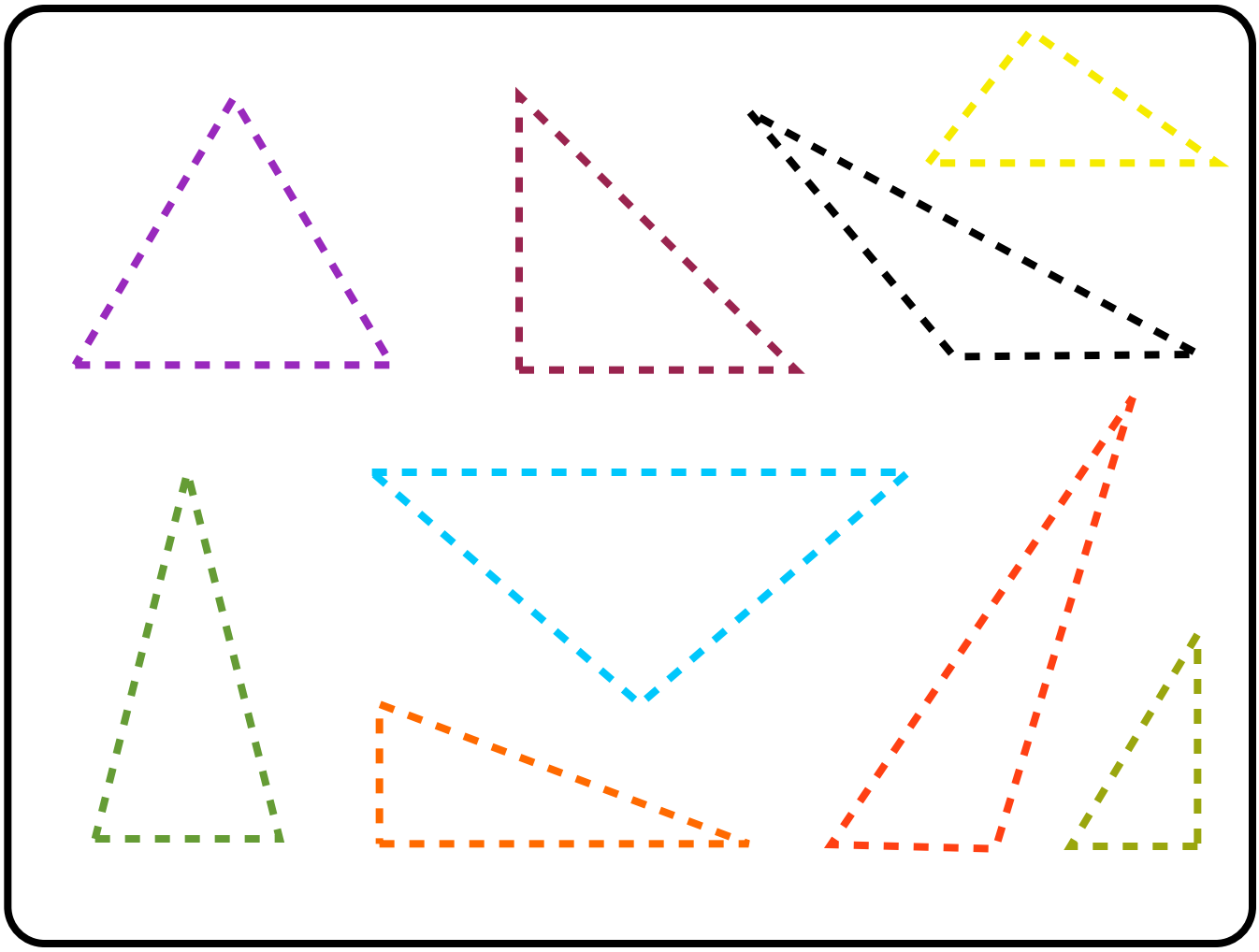

DIRECTIONS: Trace and color in ONLY the obtuse triangles.

OBTUSE TRIANGLES

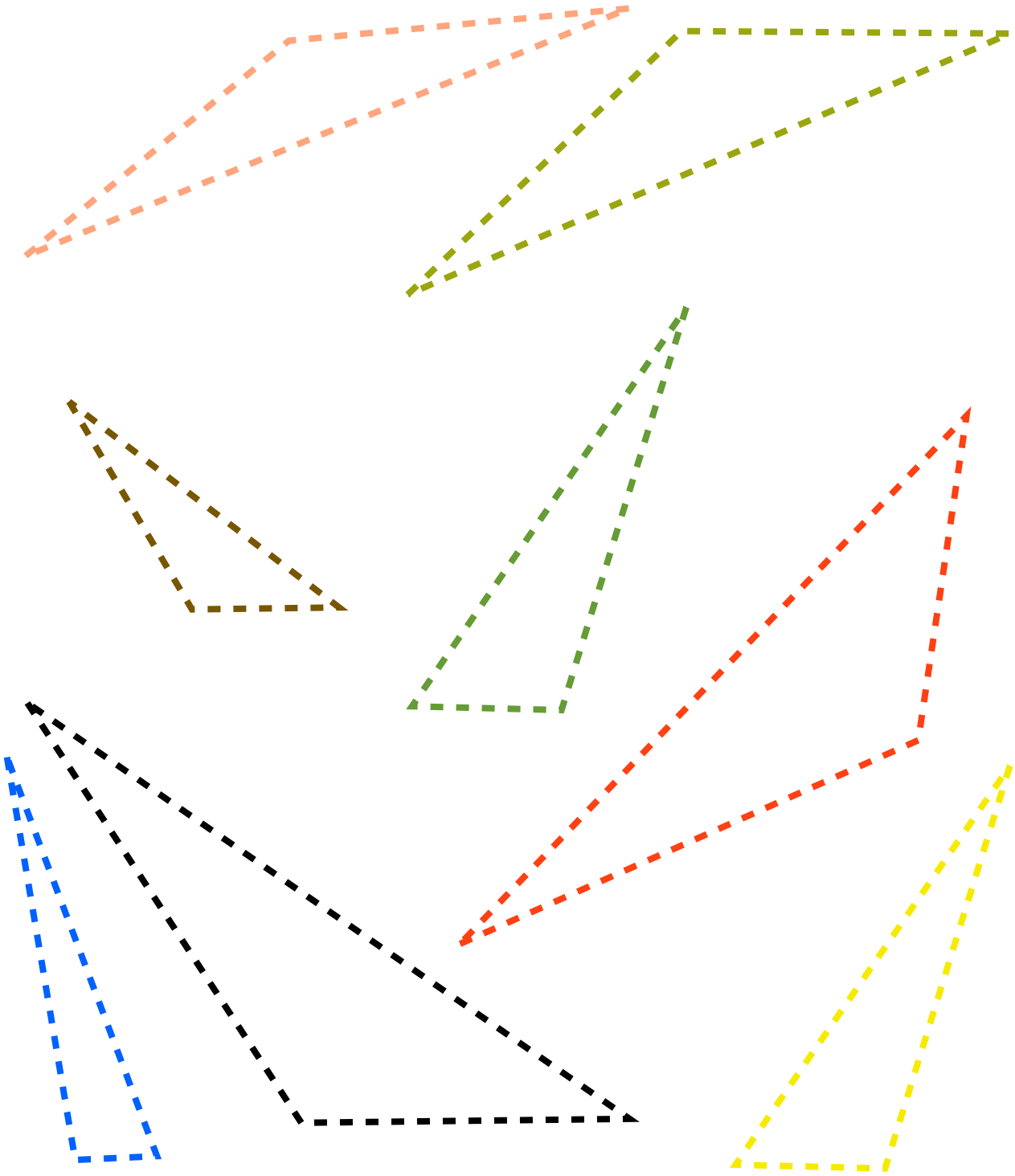

DIRECTIONS: Trace and color in the obtuse triangles.

EQUILATERAL TRIANGLES

SHAPE PROFILE:

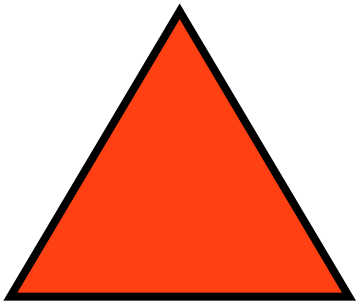

WHAT MAKES AN EQUILATERAL TRIANGLE?

1. It must be a closed figure.
2. It must have 3 straight lines.
3. All 3 sides must be the same length.
3. It must have 3 of the same angles.
4. The interior angles add up to 180 degrees.

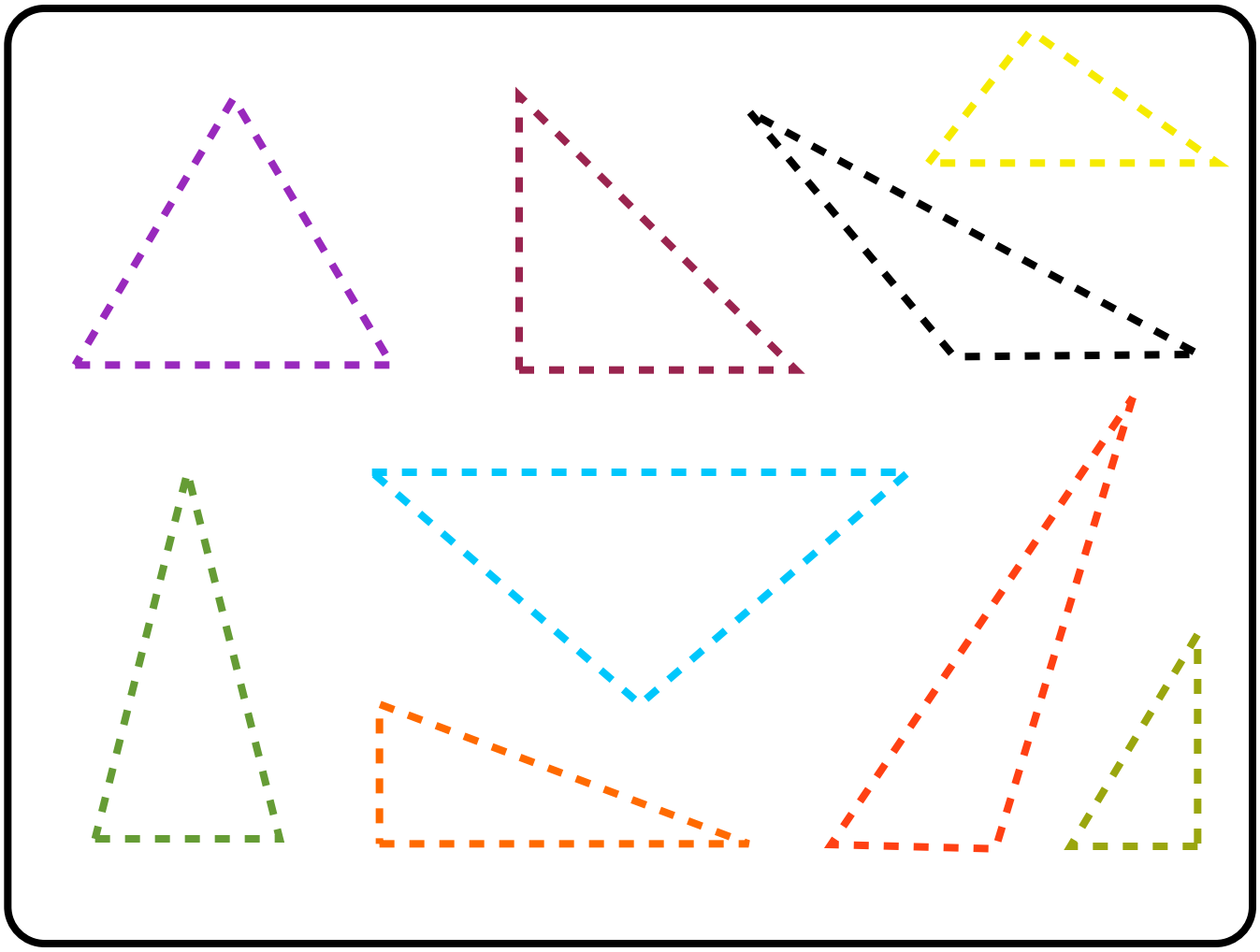

DIRECTIONS: Trace and color in ONLY the equilateral triangles.

EQUILATERAL TRIANGLES

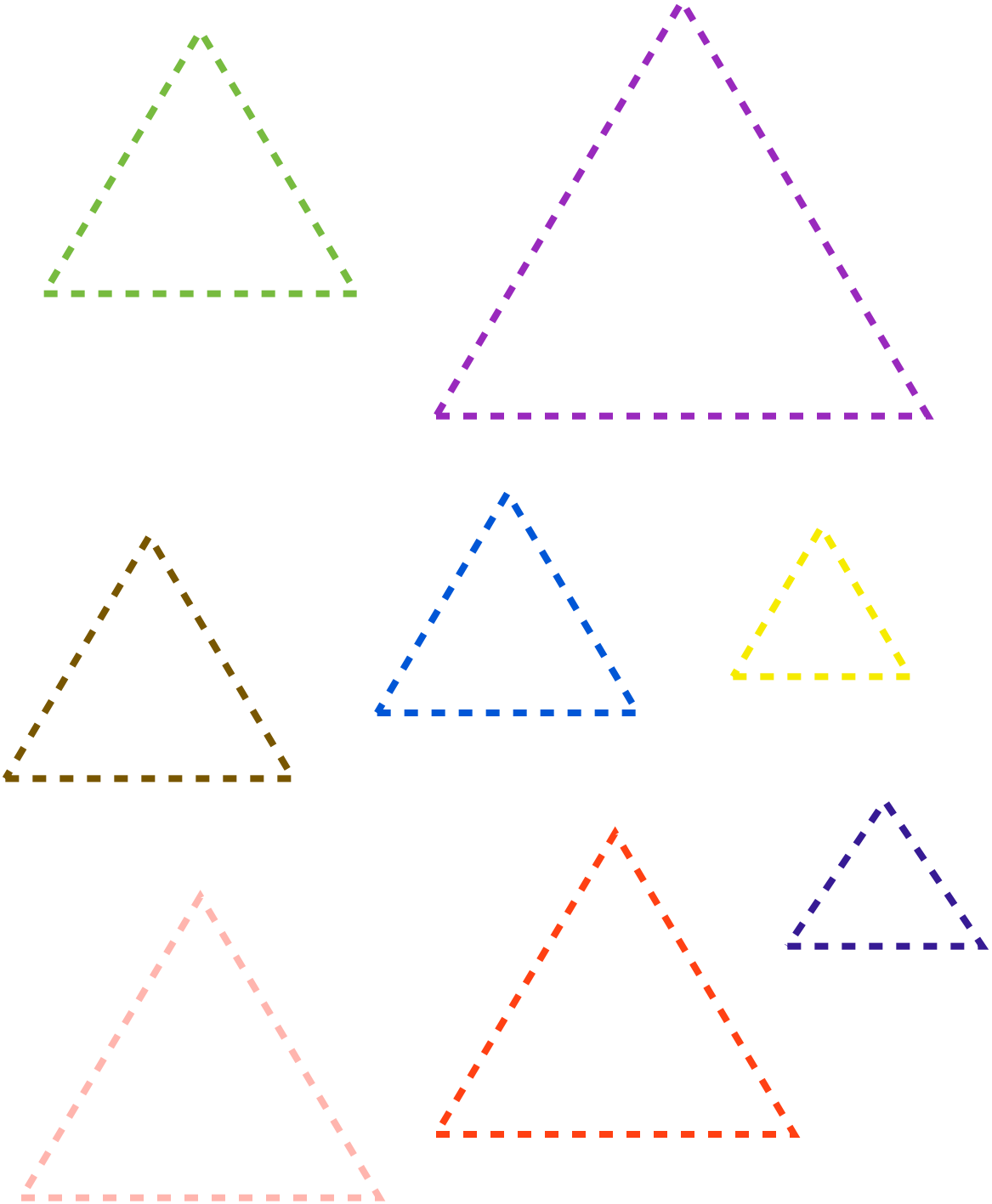

DIRECTIONS: Trace and color in the equilateral triangles.

ISOSCELES TRIANGLES

SHAPE PROFILE:

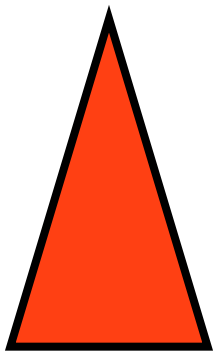

WHAT MAKES AN ISOSCELES TRIANGLE?

1. It must be a closed figure.
2. It must have 3 straight lines.
3. 2 sides are the same length.
4. 2 angles have the same measure.
5. The interior angles add up to 180 degrees.

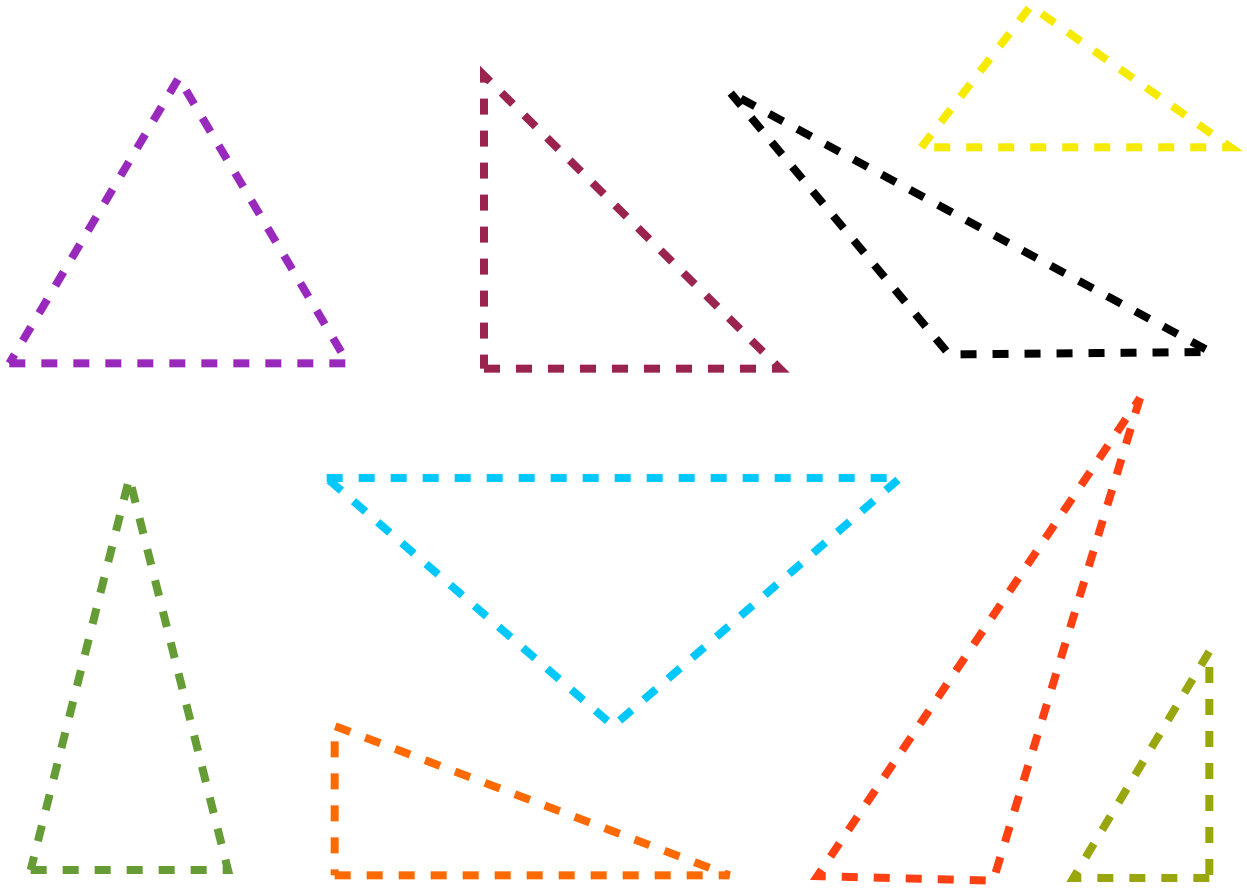

DIRECTIONS: Trace and color in ONLY the isosceles triangles.

ISOSCELES TRIANGLES

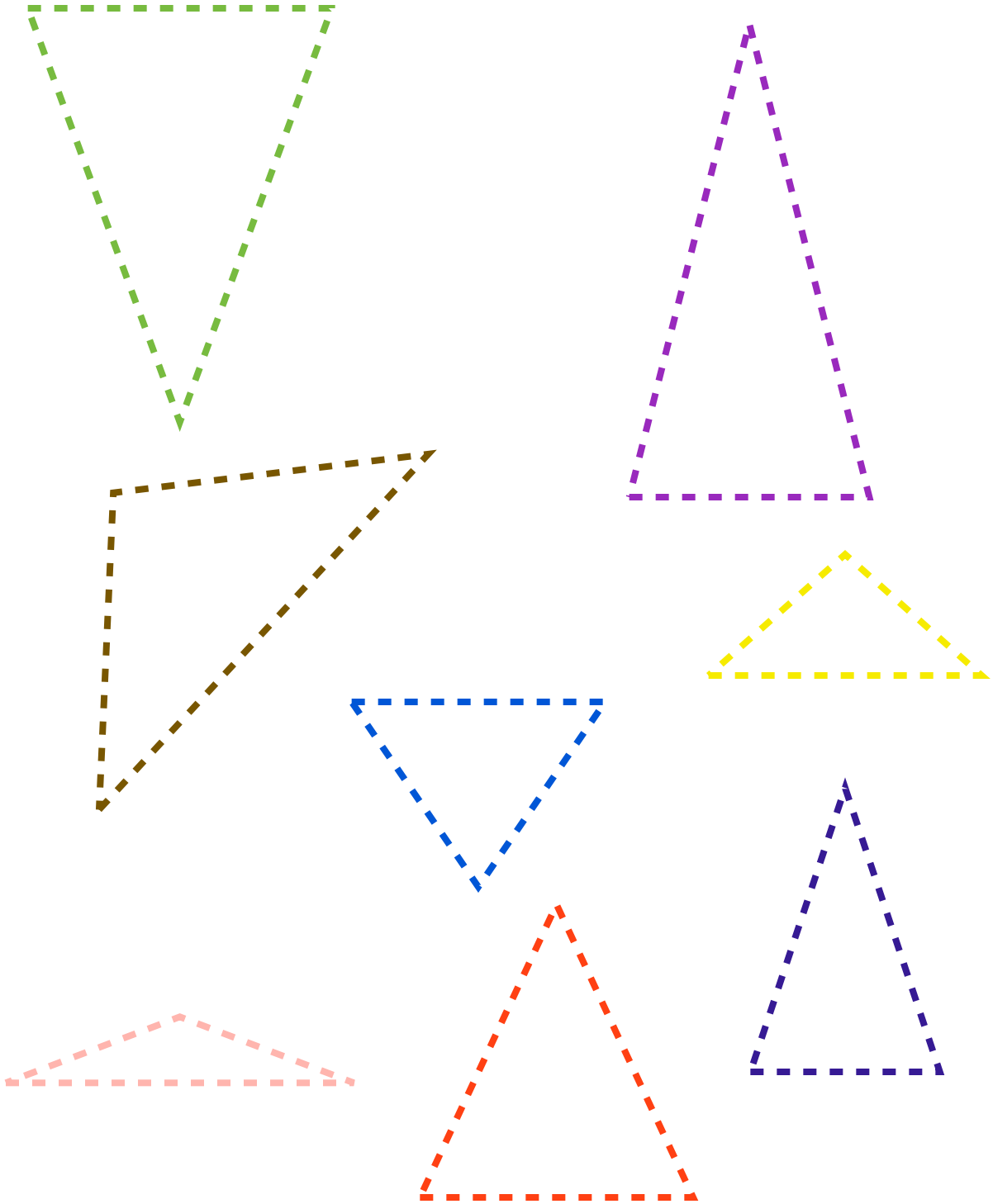

DIRECTIONS: Trace and color in the isosceles triangles.

SCALENE TRIANGLES

SHAPE PROFILE:

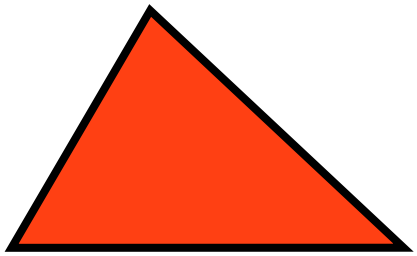

WHAT MAKES A SCALENE TRIANGLE?

1. It must be a closed figure.
2. It must have 3 straight lines.
3. All 3 sides must be different lengths.
4. All 3 angles are different measures.
5. The interior angles add up to 180 degrees.

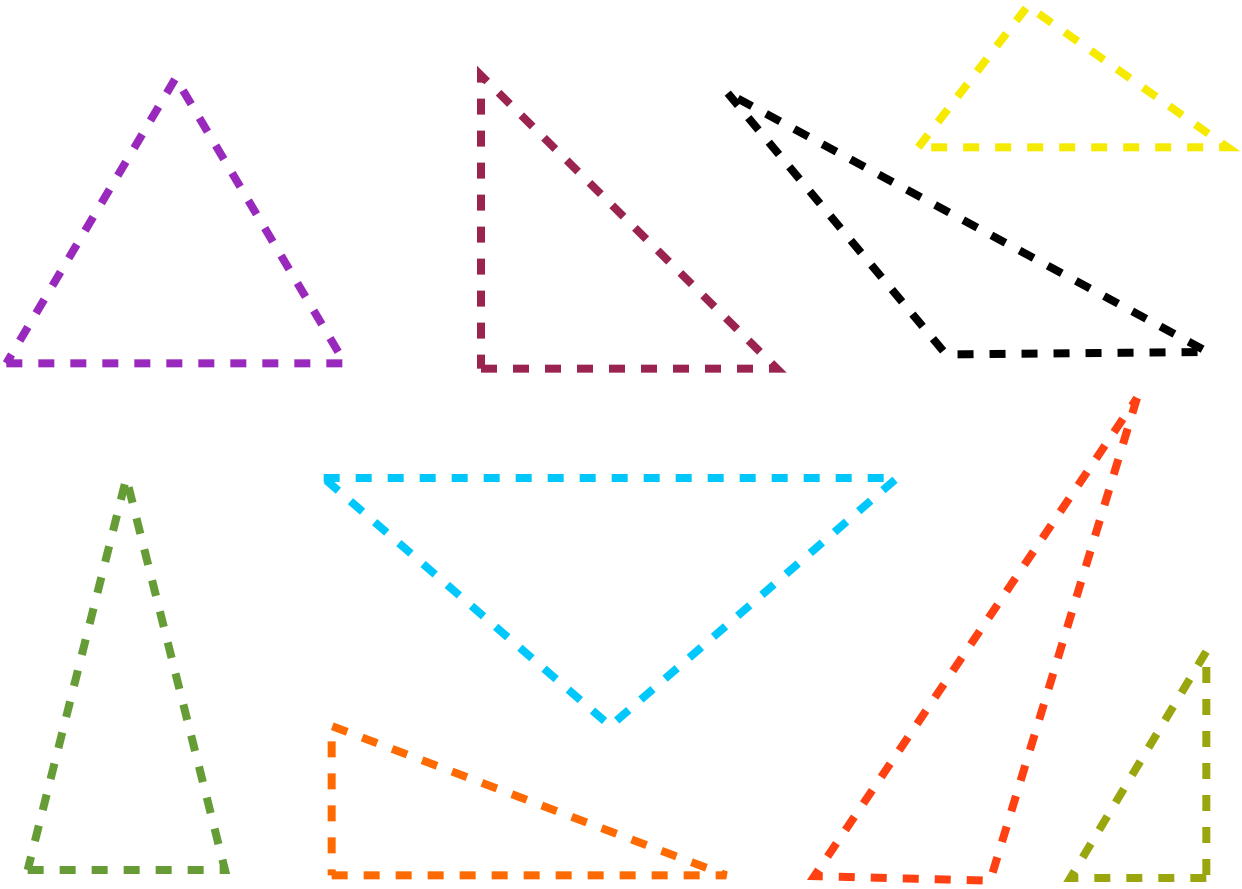

DIRECTIONS: Trace and color in ONLY the scalene triangles.

SCALENE TRIANGLES

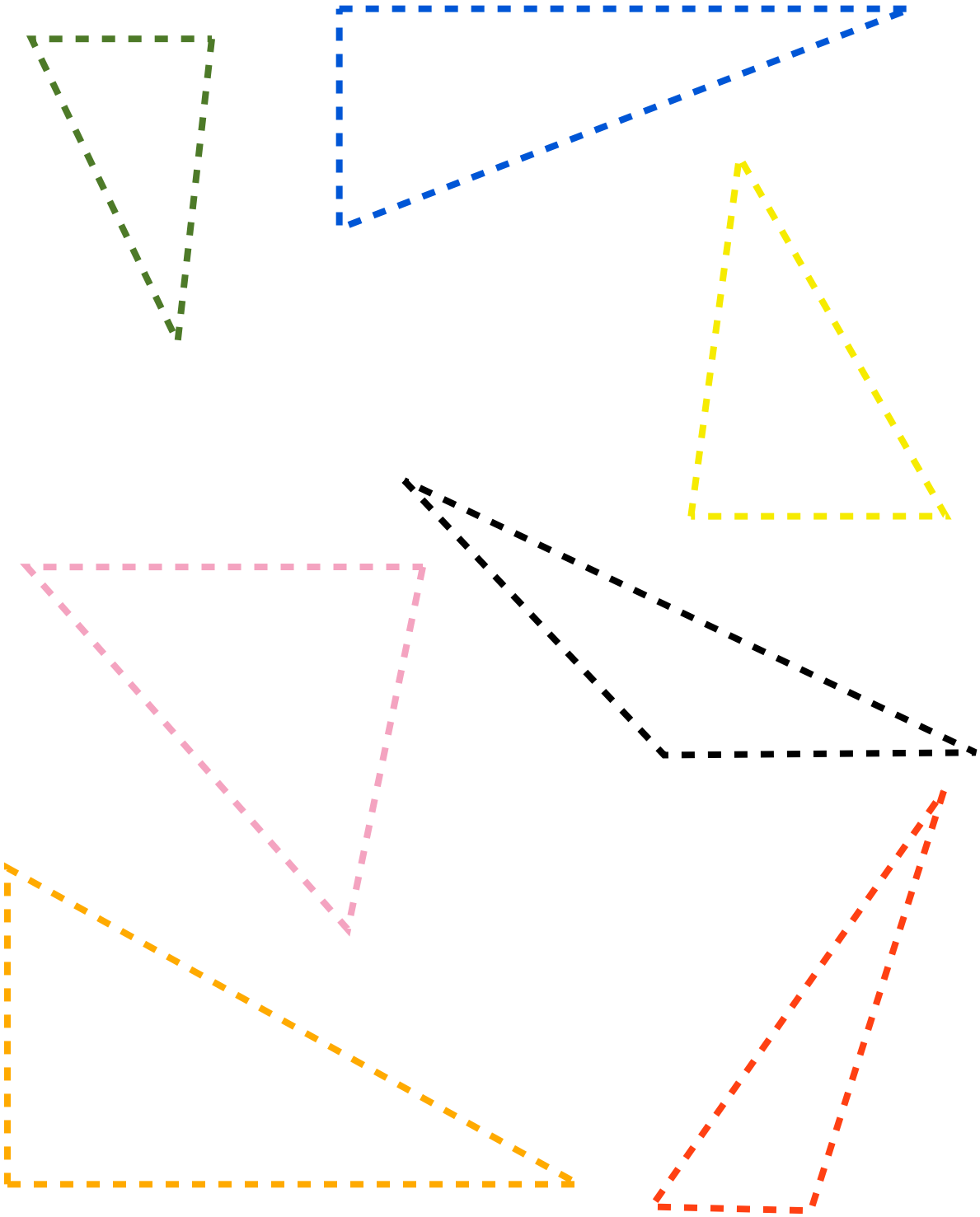

DIRECTIONS: Trace and color in the scalene triangles.

TRIANGLES

DIRECTIONS: Draw an example of each shape.

ACUTE TRIANGLE:

RIGHT TRIANGLE:

OBTUSE TRIANGLE:

EQUILATERAL TRIANGLE:

ISOSCELES TRIANGLE:

SCALENE TRIANGLE:

TRIANGLES

DIRECTIONS: Trace one of each shape. Then draw two more on your own.

ACUTE TRIANGLES:

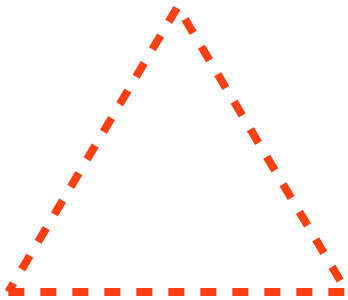

RIGHT TRIANGLES:

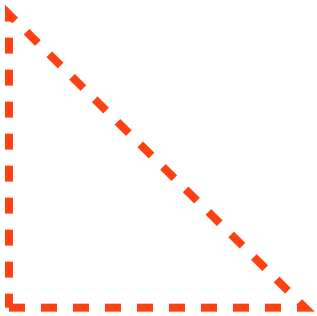

OBTUSE TRIANGLES:

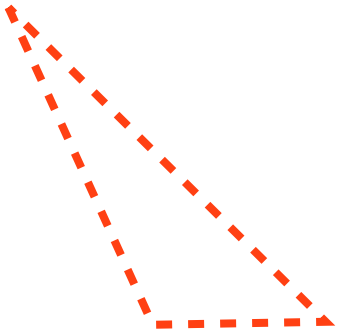

TRIANGLES

DIRECTIONS: Trace one of each shape. Then draw two more on your own.

EQUILATERAL TRIANGLES:

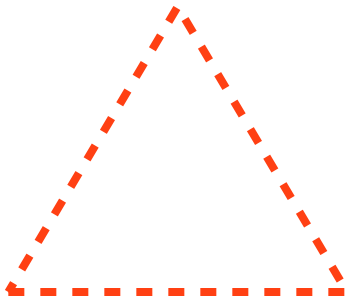

ISOSCELES TRIANGLES:

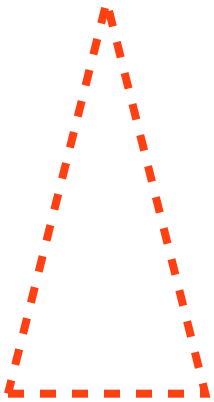

SCALENE TRIANGLES:

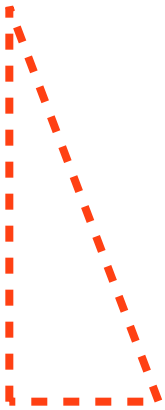

TRIANGLES

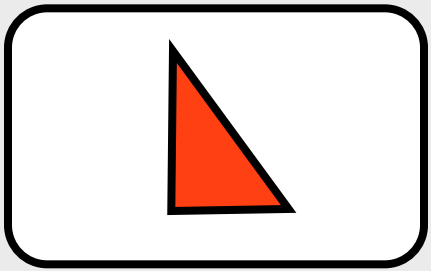

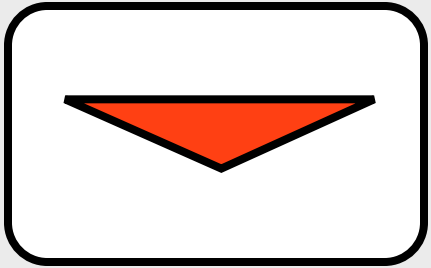

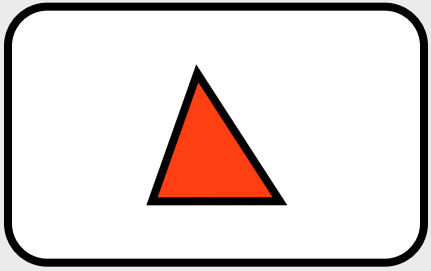

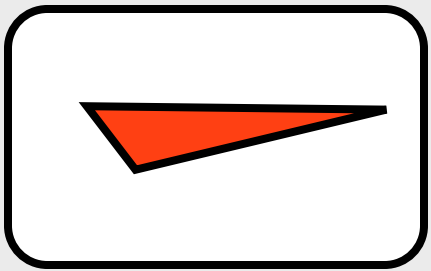

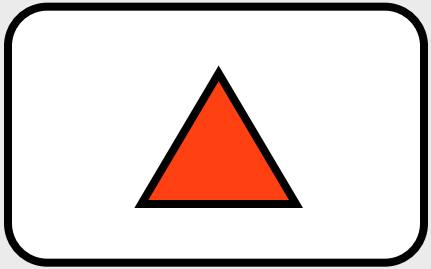

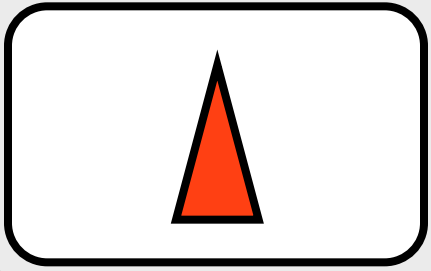

DIRECTIONS: Match the shapes to their names. There may be a few correct answers.

ACUTE TRIANGLE

RIGHT TRIANGLE

OBTUSE TRIANGLE

EQUILATERAL TRIANGLE

ISOSCELES TRIANGLE

SCALENE TRIANGLE

QUADRILATERALS

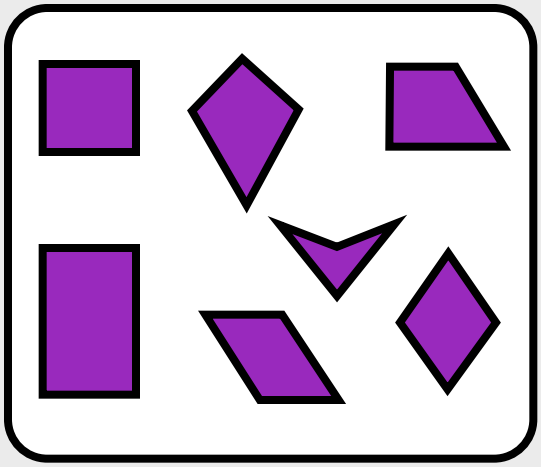

SHAPE PROFILE:

WHAT MAKES A QUADRILATERAL?

1. It must be a closed figure.
2. It must have 4 straight lines.
3. It must have 4 angles of any measure.
4. The sides can be any length.
5. It may or may not have parallel sides.
6. The interior angles add up to 360 degrees.

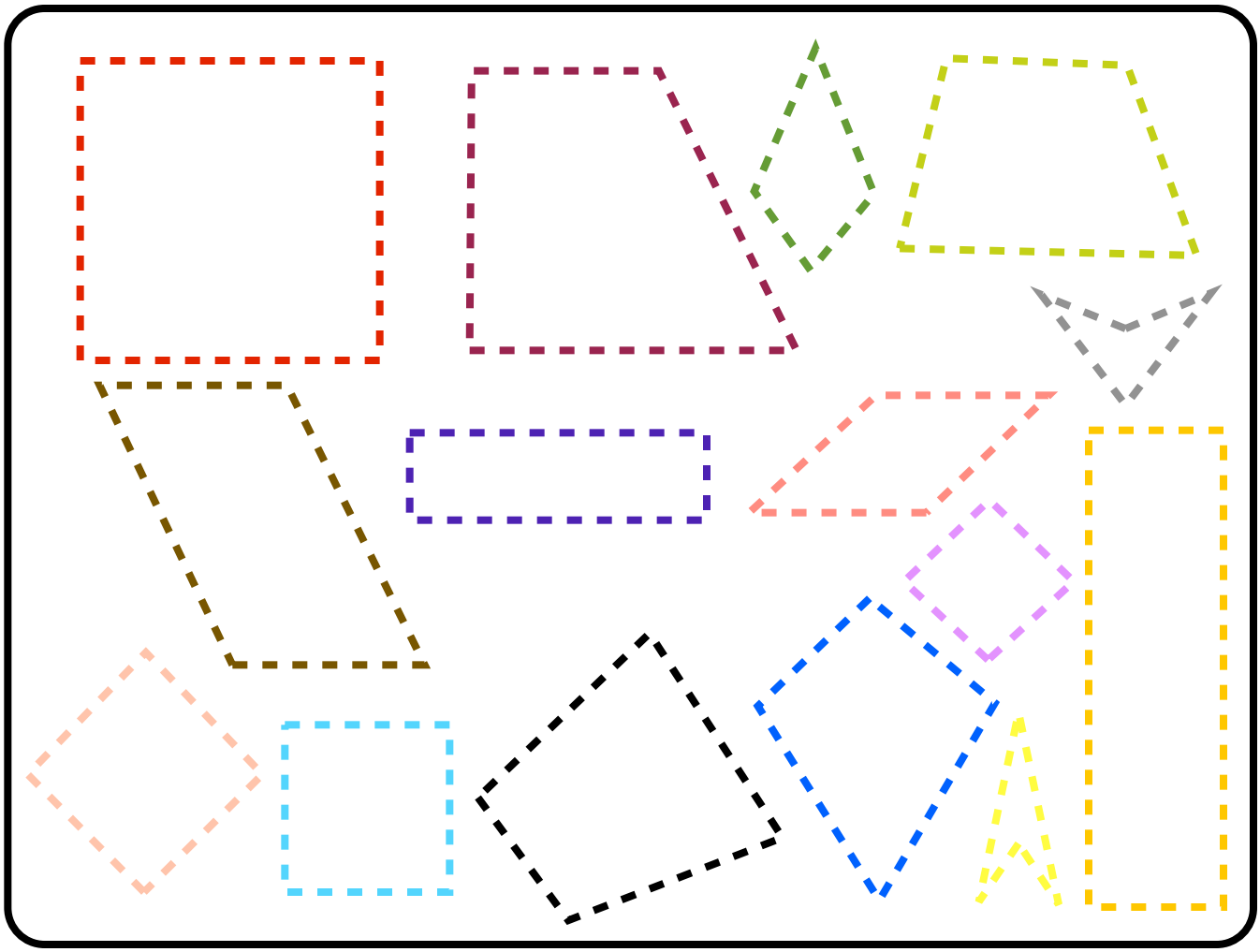

DIRECTIONS: Trace all of the quadrilaterals and then color them in.

SQUARES

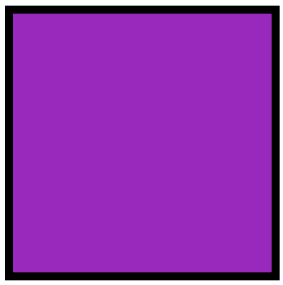

SHAPE PROFILE:

WHAT MAKES A SQUARE?

1. It must be a closed figure.
2. It must have 4 straight lines.
3. It must have 4 right angles.
4. All 4 sides must be the same length.
5. It must have 2 pairs of parallel sides.
6. The interior angles add up to 360 degrees.

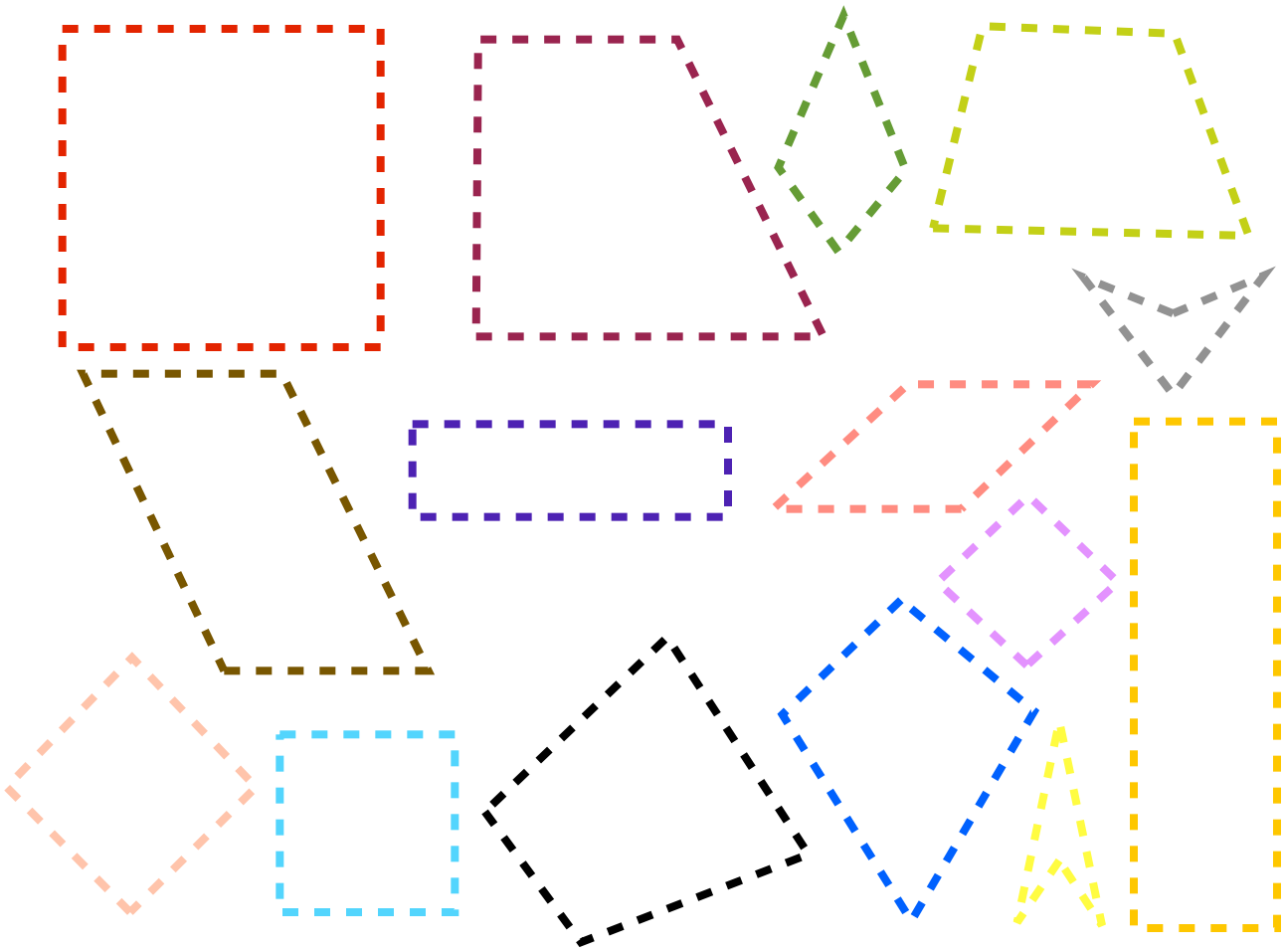

DIRECTIONS: Trace and color in ONLY the squares.

SQUARES

DIRECTIONS: Trace and color in the squares.

RECTANGLES

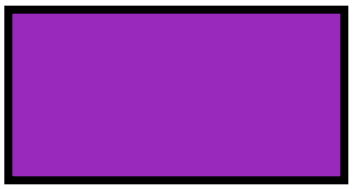

SHAPE PROFILE:

WHAT MAKES A RECTANGLE?

1. It must be a closed figure.
2. It must have 4 straight lines.
3. It must have 4 right angles.
4. It must have 2 pairs of parallel sides.
5. Opposite sides are the same length.
6. The interior angles add up to 360 degrees.

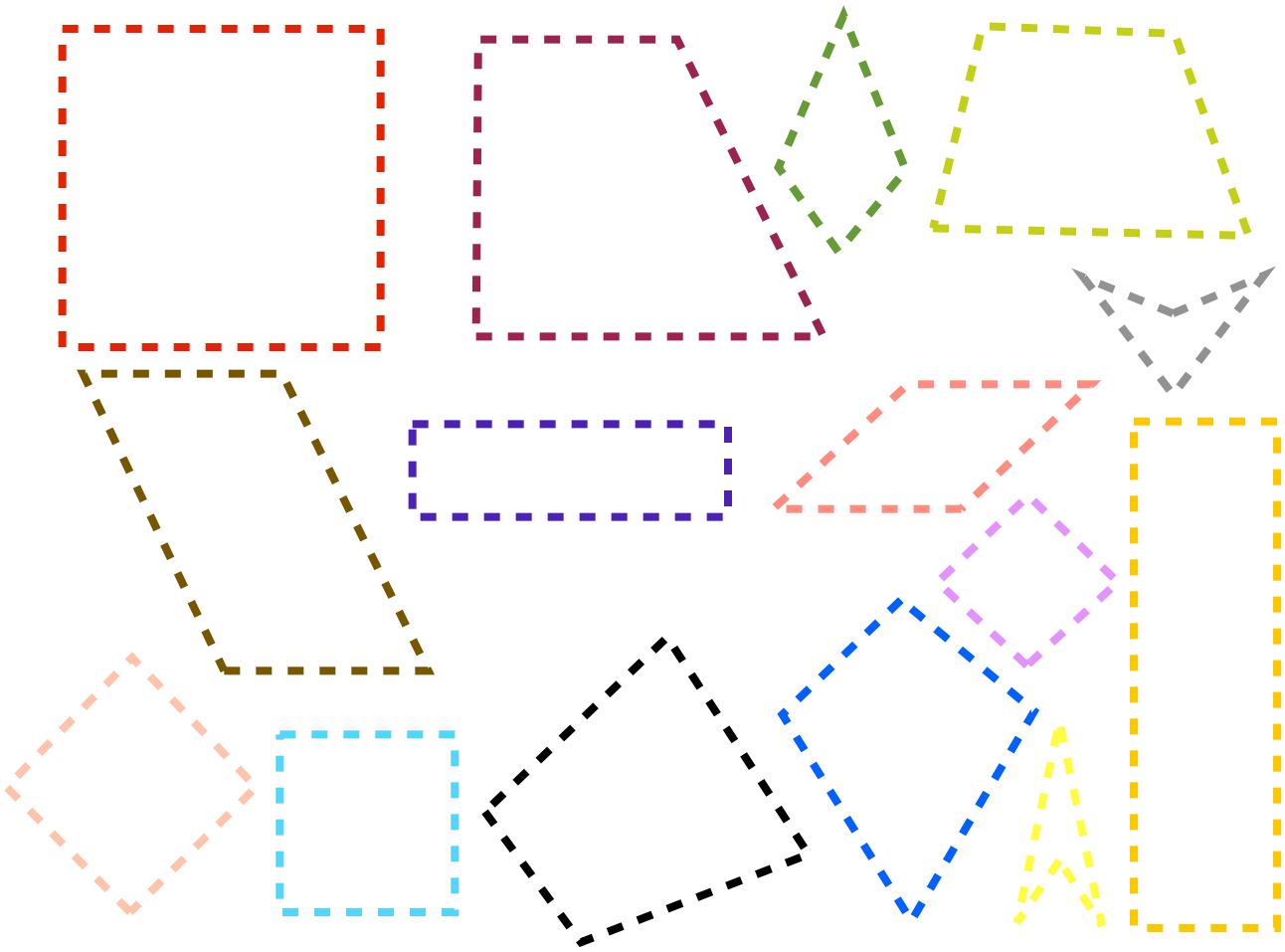

DIRECTIONS: Trace and color in ONLY the rectangles.

RECTANGLES

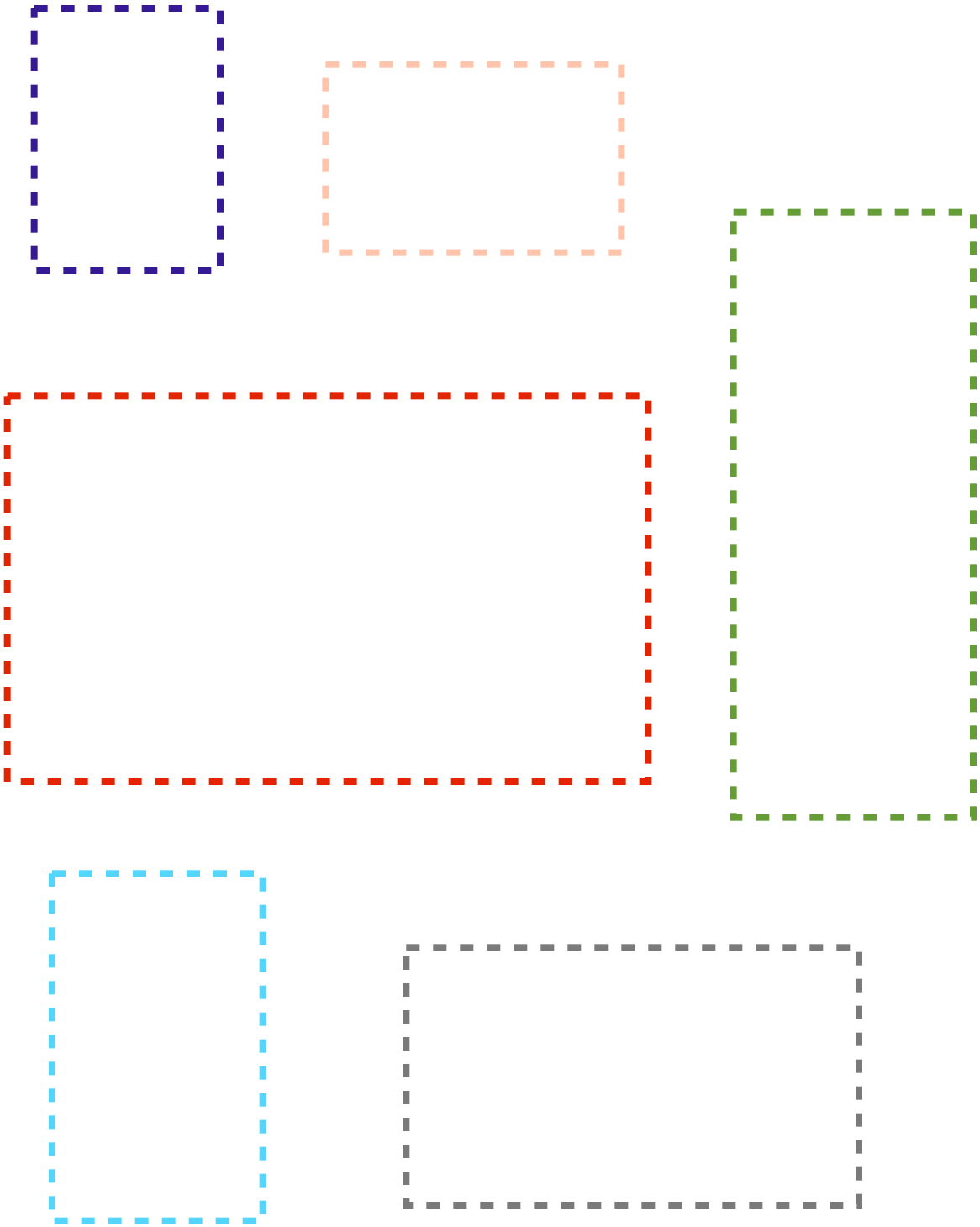

DIRECTIONS: Trace and color in the rectangles.

PARALLELOGRAMS

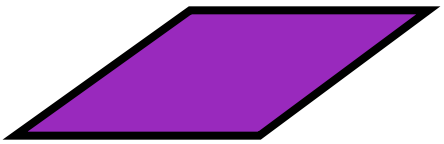

SHAPE PROFILE:

WHAT MAKES A PARALLELOGRAM?

1. It must be a closed figure.
2. It must have 4 straight lines.
3. It must have 4 angles.
4. It must have 2 pairs of parallel sides.
5. Opposite sides are the same length.
6. The interior angles add up to 360 degrees.

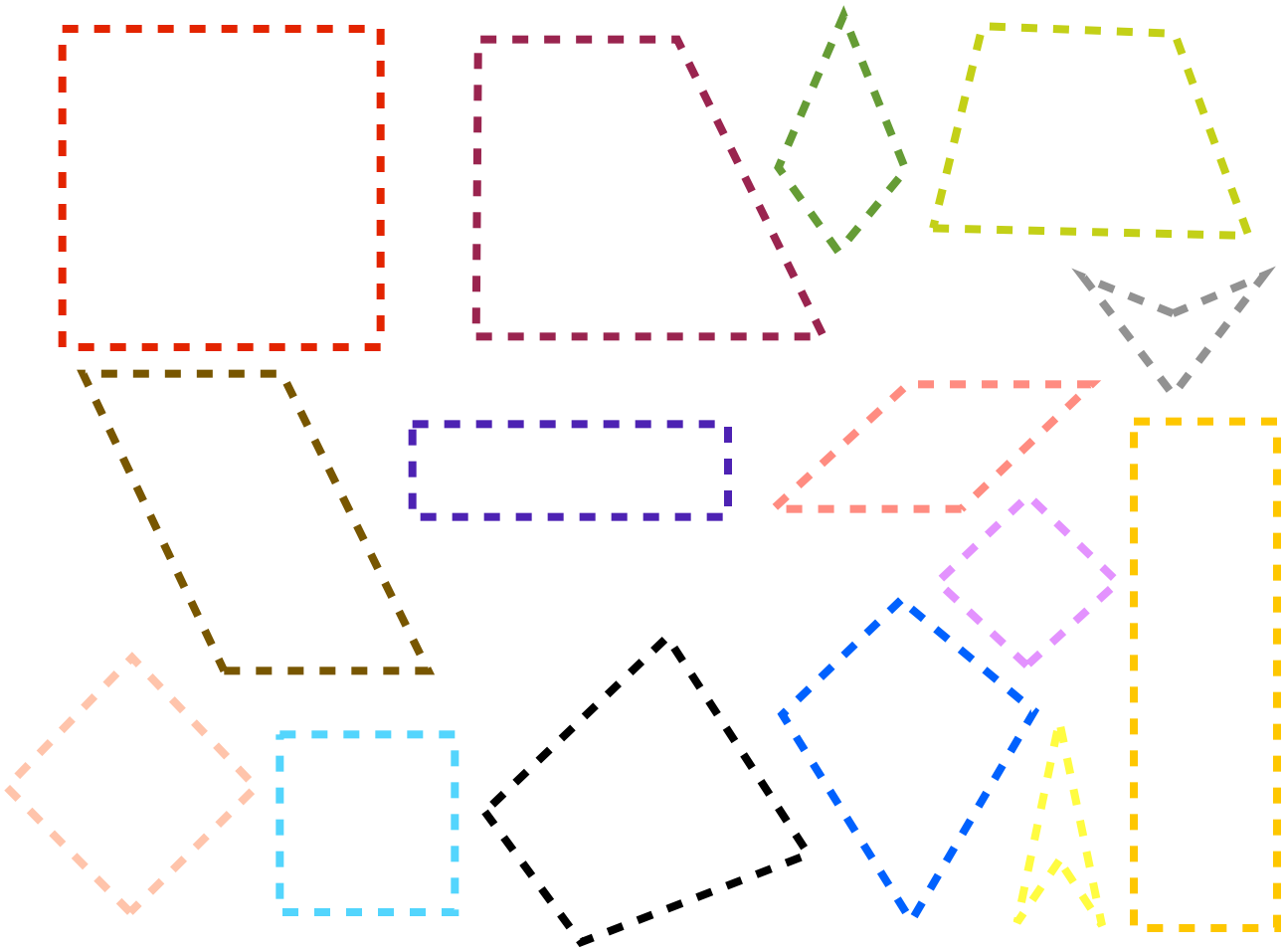

DIRECTIONS: Trace and color in ONLY the parallelograms.

PARALLELOGRAMS

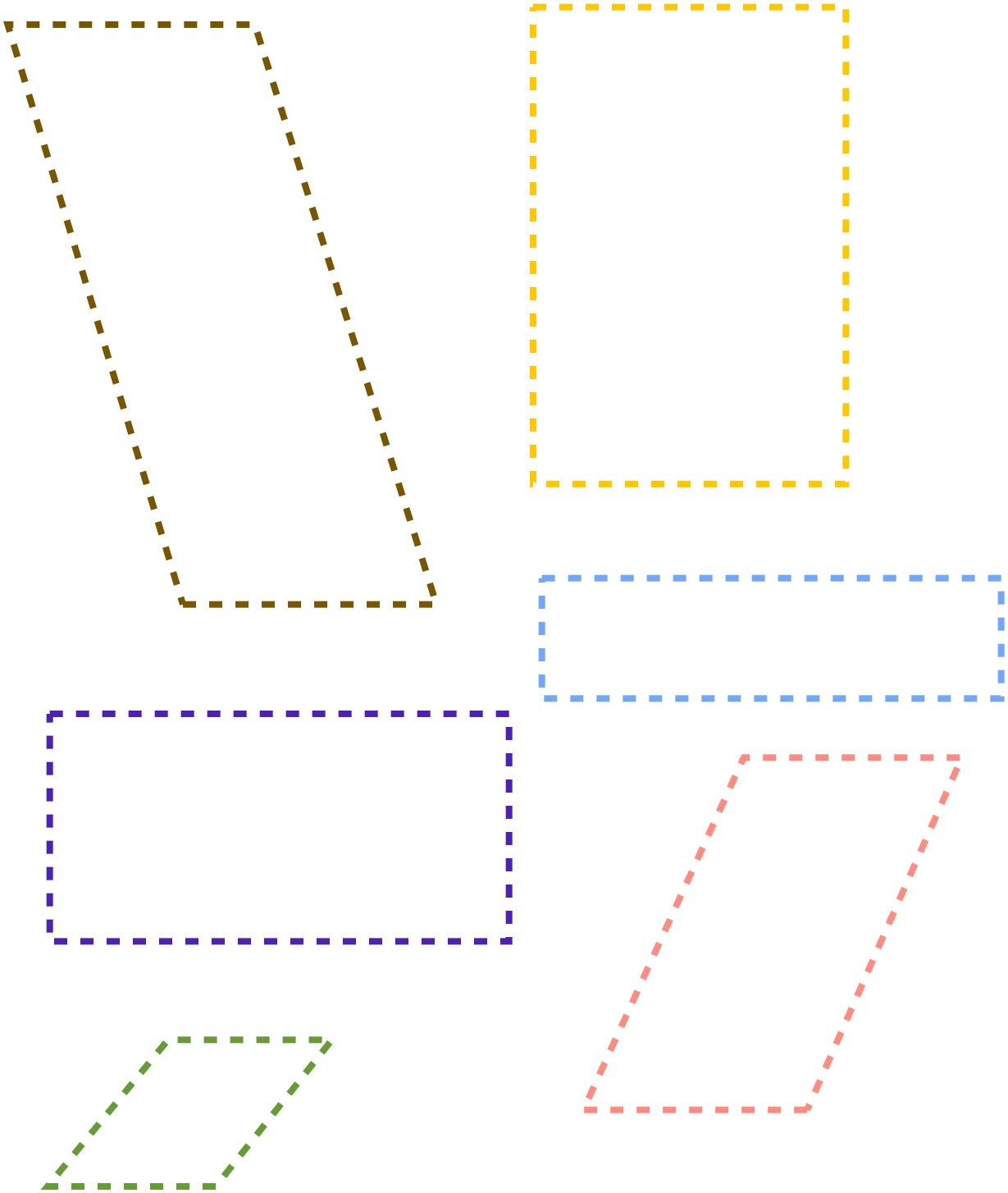

DIRECTIONS: Trace and color in the parallelograms.

RHOMBUSES

SHAPE PROFILE:

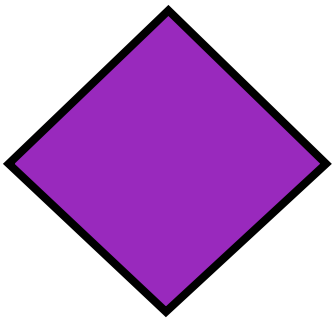

WHAT MAKES A RHOMBUS?

1. It must be a closed figure.
2. It must have 4 straight lines.
3. It must have 4 angles.
4. All 4 sides must be the same length.
5. Opposite angles must be the same measure.
6. The interior angles add up to 360 degrees.

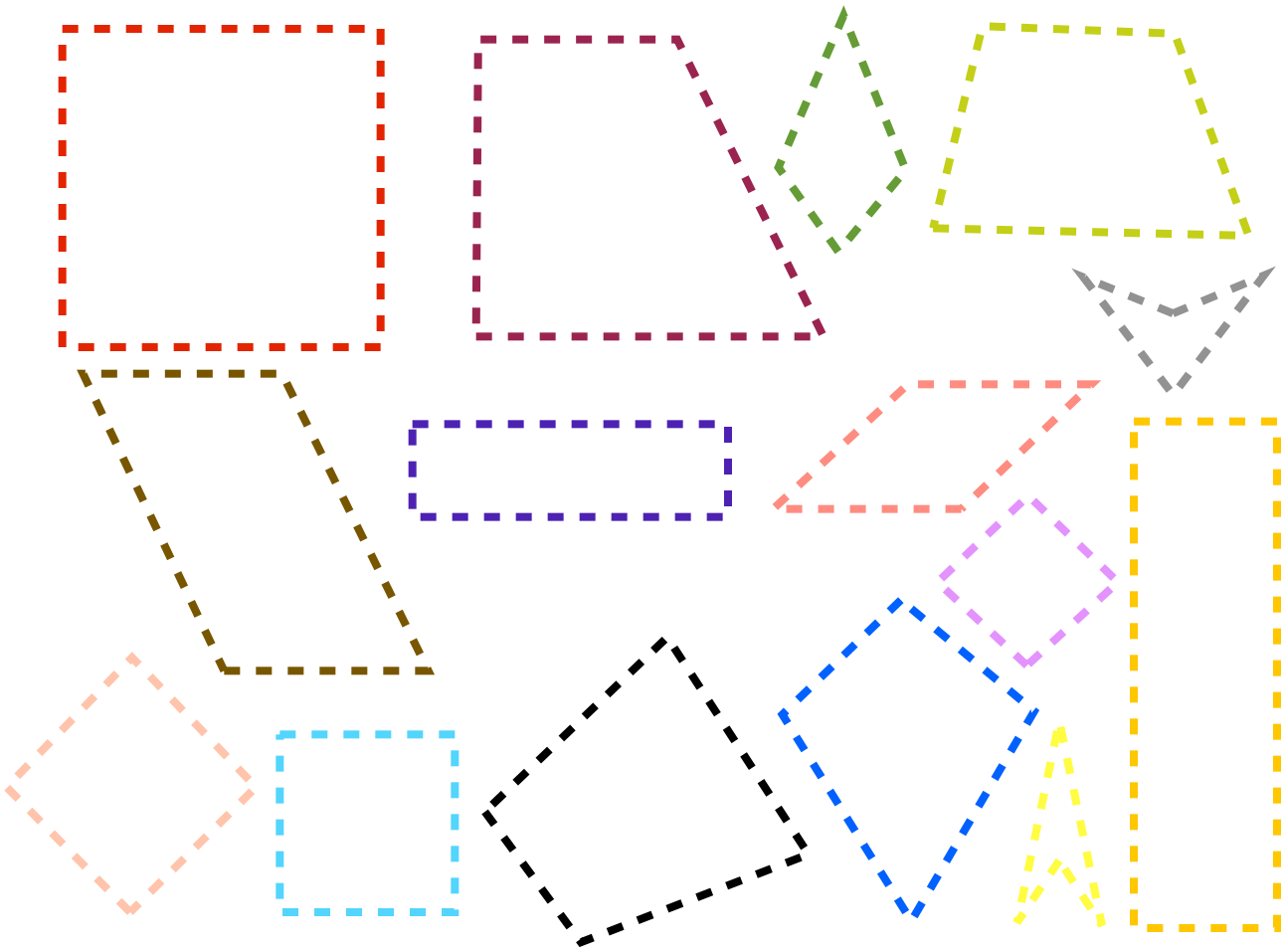

DIRECTIONS: Trace and color in ONLY the rhombuses.

RHOMBUSES

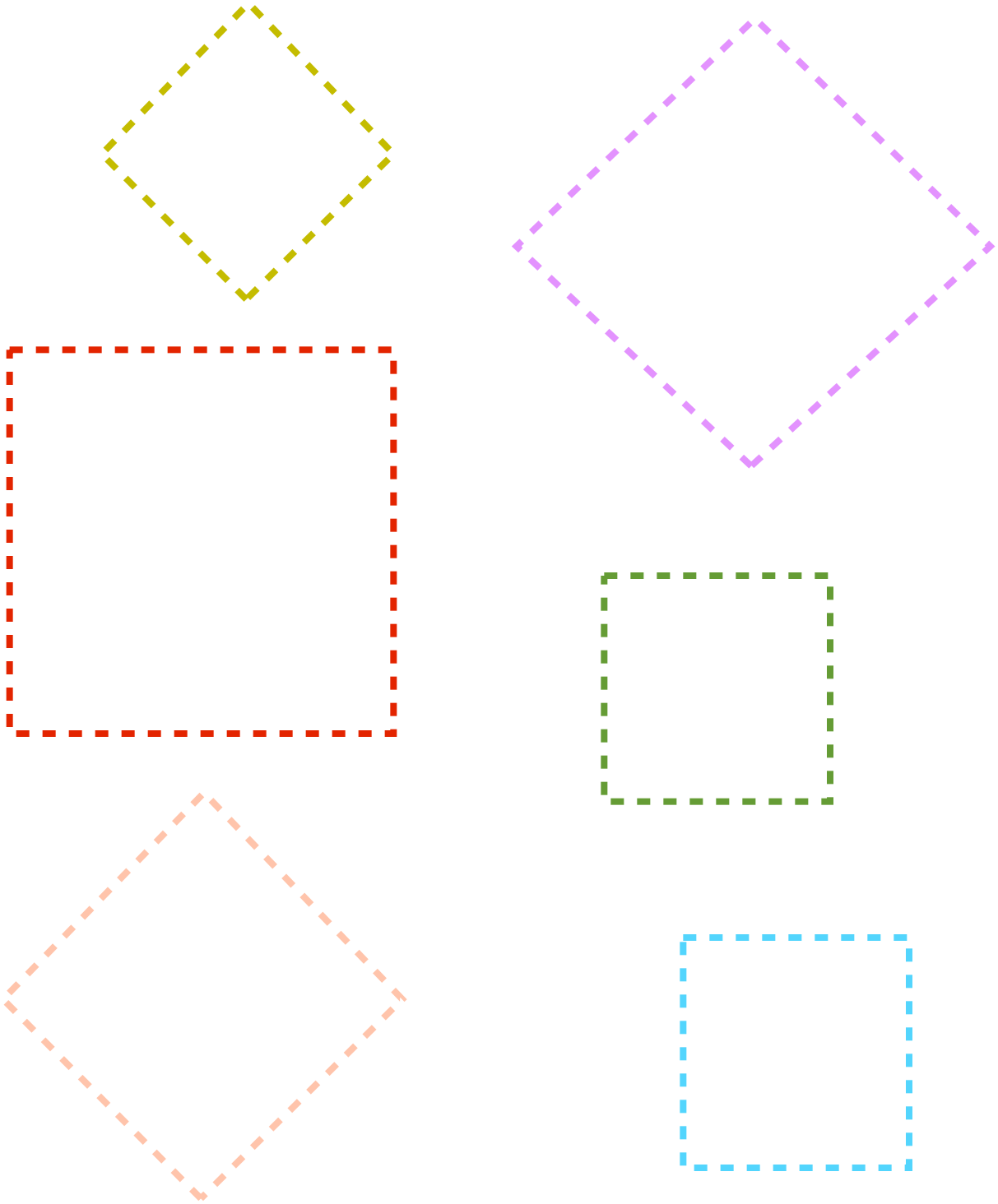

DIRECTIONS: Trace and color in the rhombuses.

TRAPEZOIDS

SHAPE PROFILE:

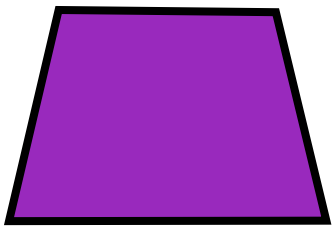

WHAT MAKES A TRAPEZOID?

1. It must be a closed figure.
2. It must have 4 straight lines.
3. It must have 4 angles.
4. It must have 1 pair of parallel sides.
5. It may have a right angle.
6. It may have 2 opposite sides of the same length.
7. The interior angles add up to 360 degrees.

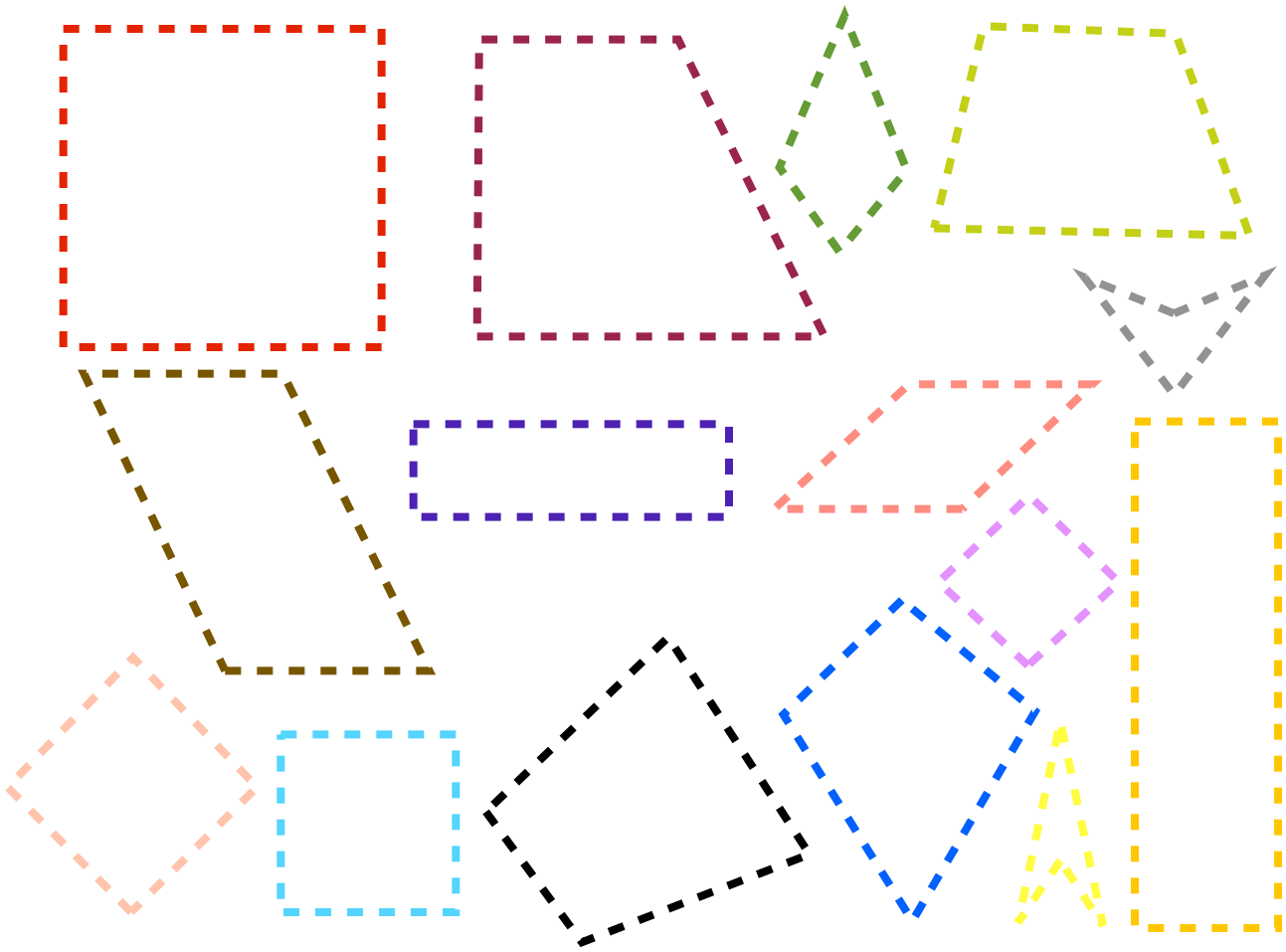

DIRECTIONS: Trace and color in ONLY the trapezoids.

TRAPEZOIDS

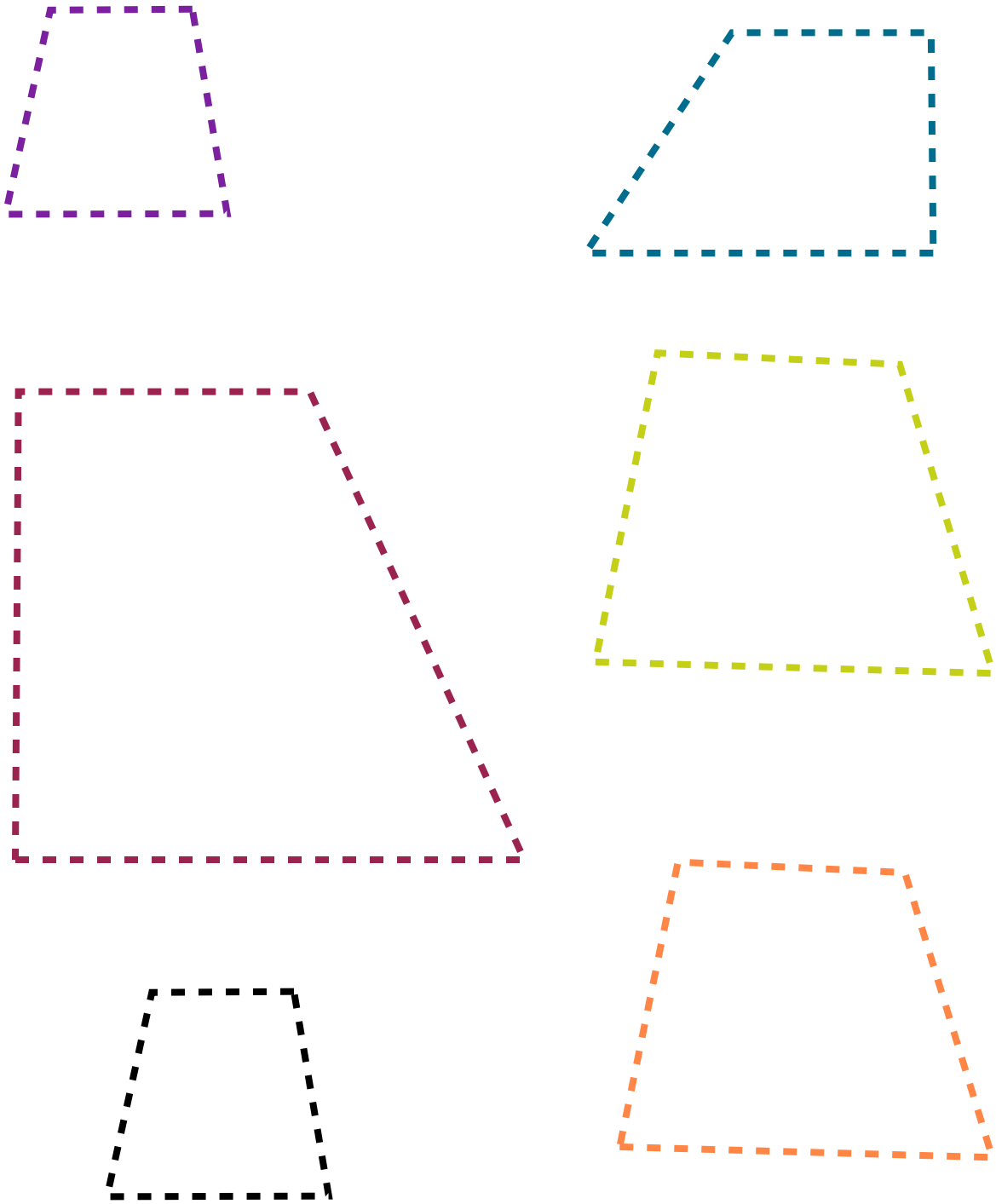

DIRECTIONS: Trace and color in the trapezoids.

KITES

SHAPE PROFILE:

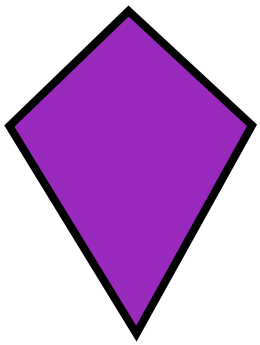

WHAT MAKES A KITE?

1. It must be a closed figure.
2. It must have 4 straight lines.
3. It must have 4 angles.
4. It has no parallel sides.
5. Two pairs of adjacent sides are the same length.
6. The interior angles add up to 360 degrees.

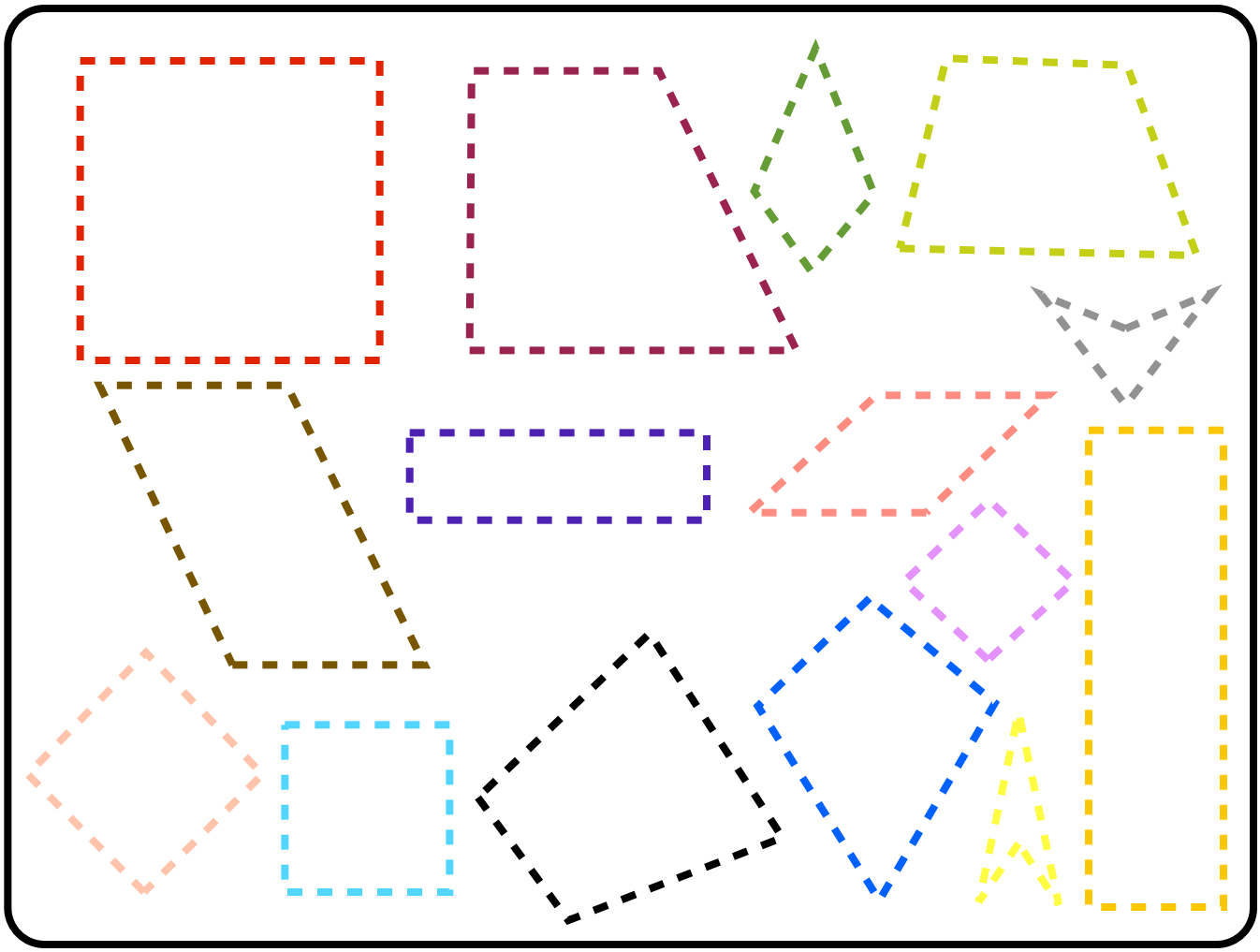

DIRECTIONS: Trace and color in ONLY the kites.

KITES

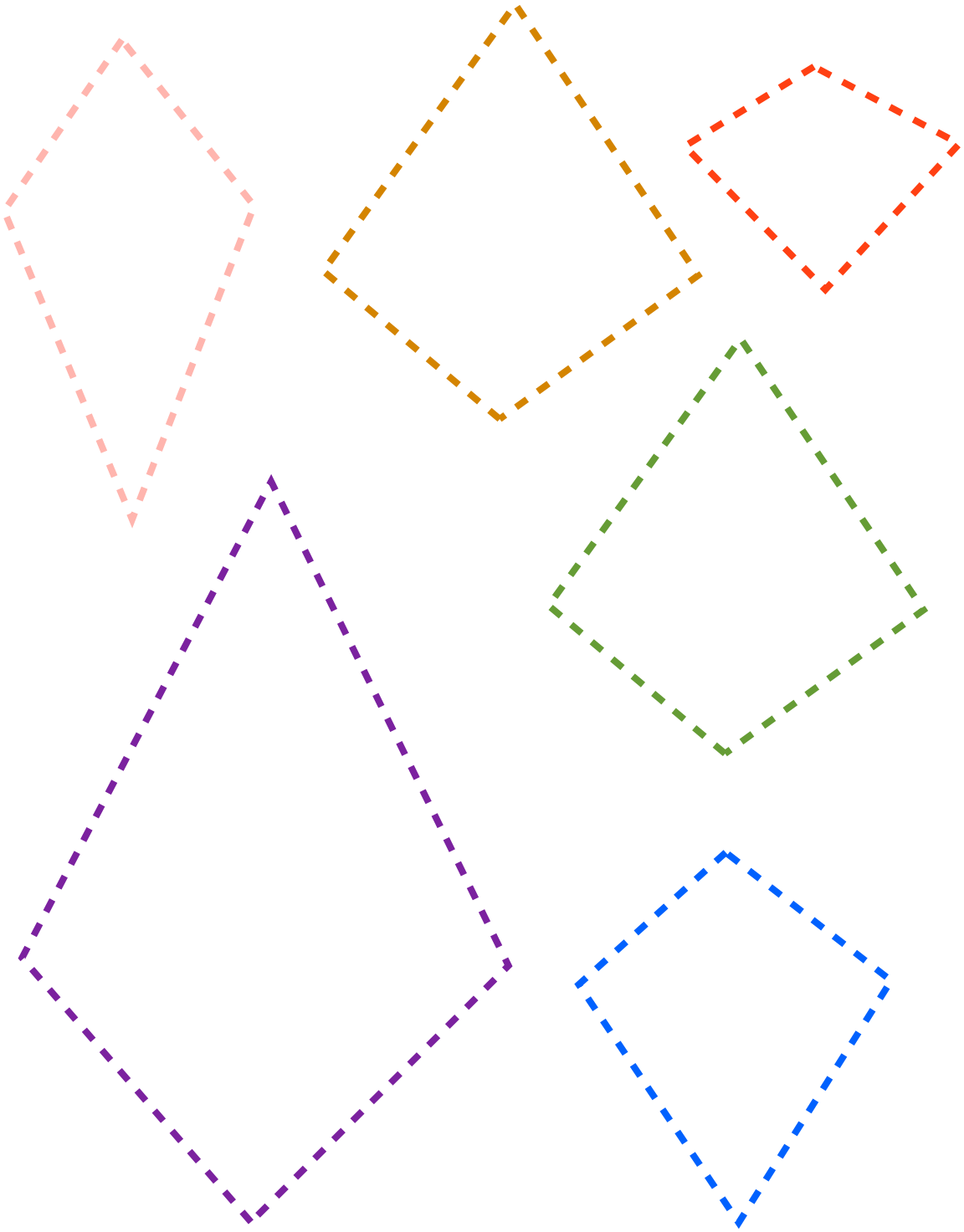

DIRECTIONS: Trace and color in the kites.

DARTS

SHAPE PROFILE:

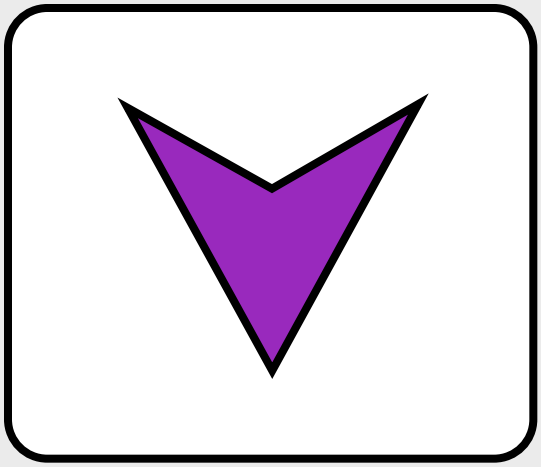

WHAT MAKES A DART?

1. It must be a closed figure.
2. It must have 4 straight lines.
3. It must have 4 angles.
4. It must have 1 obtuse angle.
5. It must be concave.
6. The interior angles add up to 360 degrees.

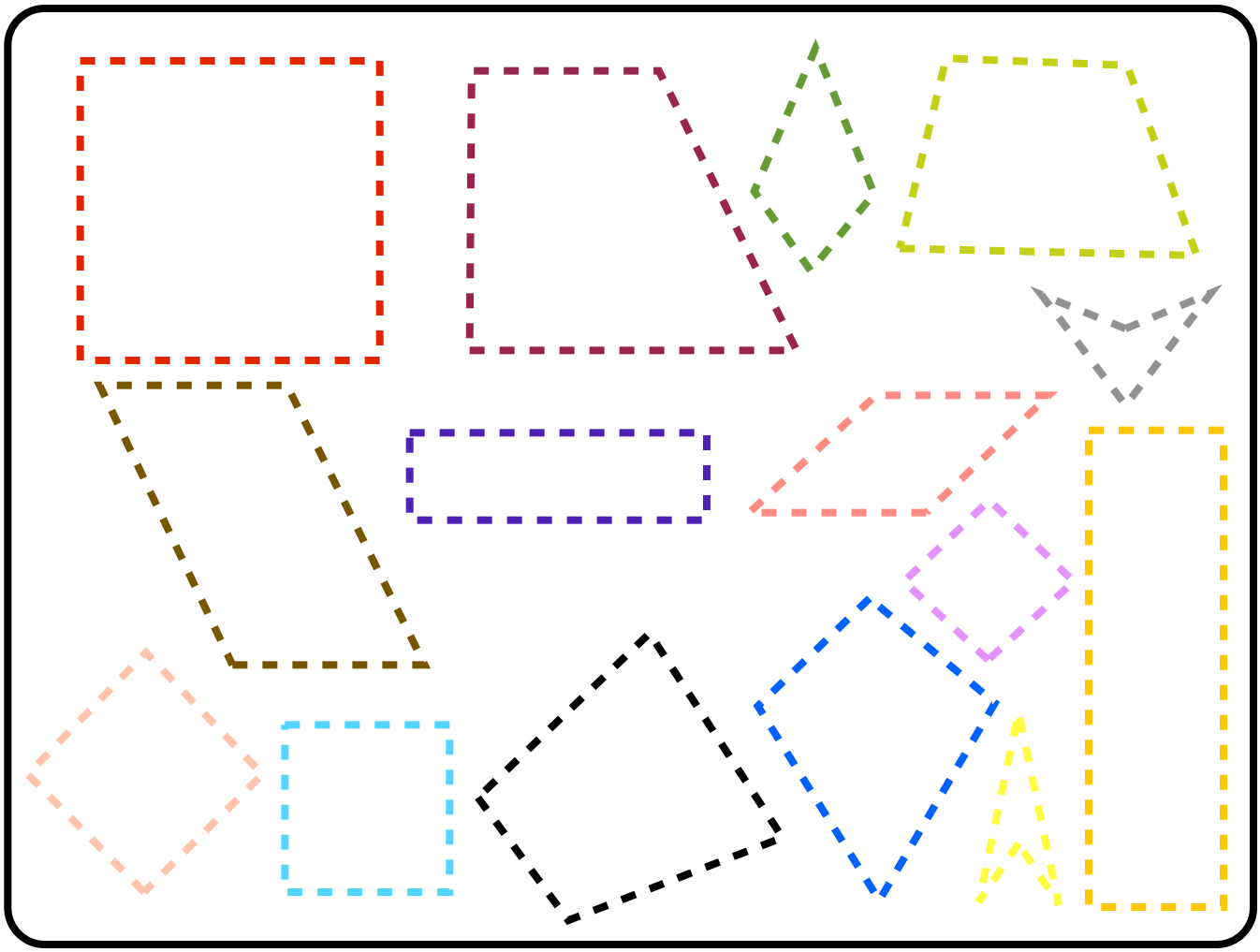

DIRECTIONS: Trace and color in ONLY the darts.

DARTS

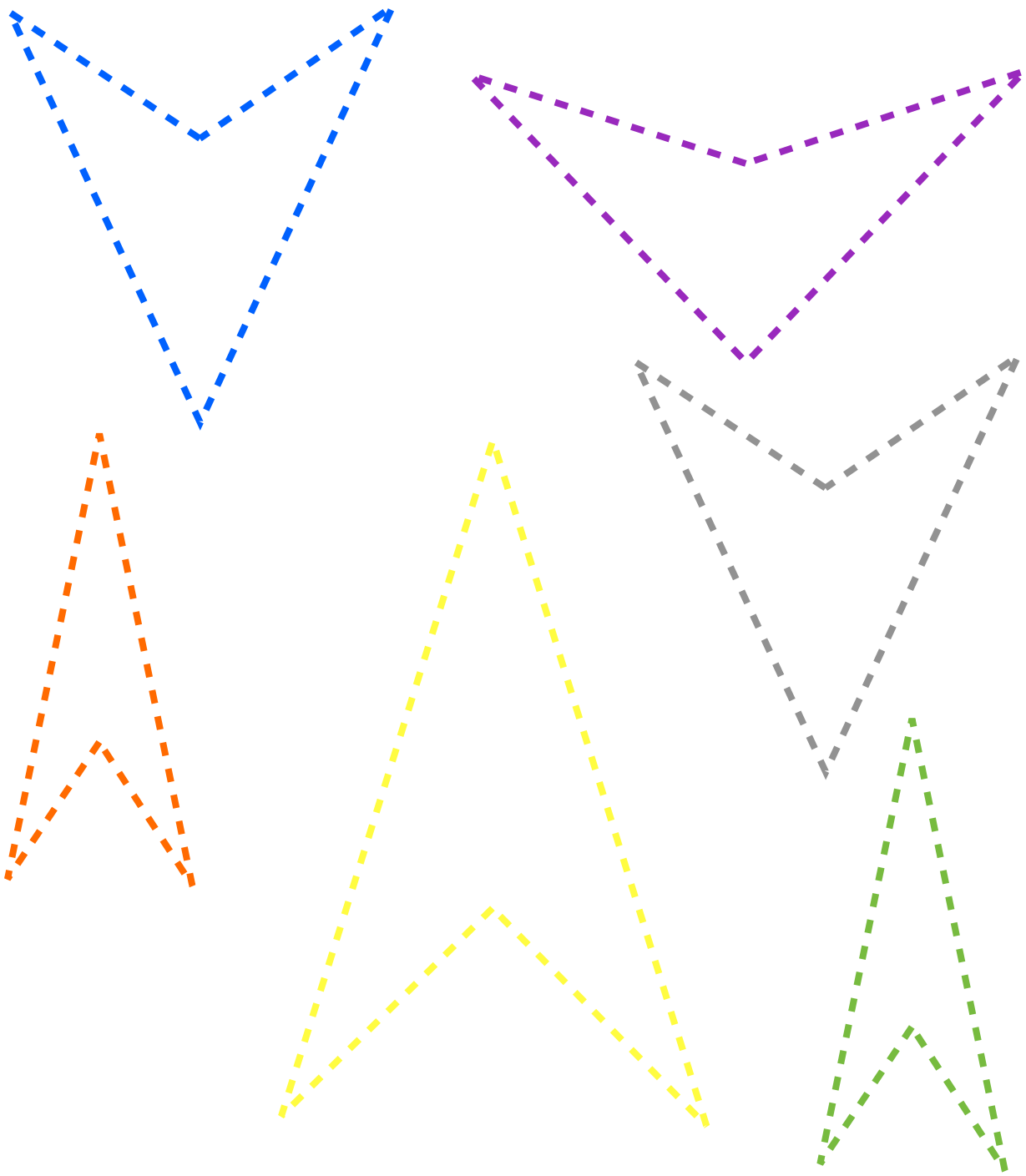

DIRECTIONS: Trace and color in the darts.

QUADRILATERALS

DIRECTIONS: Draw an example of each shape.

SQUARE:

RECTANGLE:

PARALLELOGRAM:

RHOMBUS:

TRAPEZOID:

KITE:

DART:

DRAW YOUR OWN:

DRAW YOUR OWN:

QUADRILATERALS

DIRECTIONS: Trace one of each shape. Then draw two more on your own.

SQUARES:

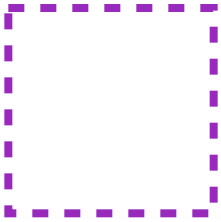

RECTANGLES:

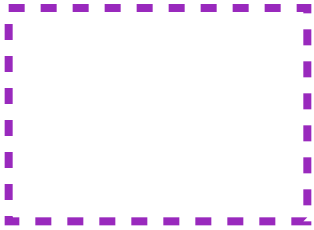

PARALLELOGRAMS:

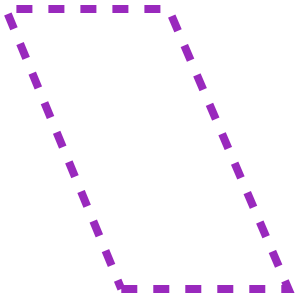

QUADRILATERALS

DIRECTIONS: Trace one of each shape. Then draw two more on your own.

RHOMBUSES:

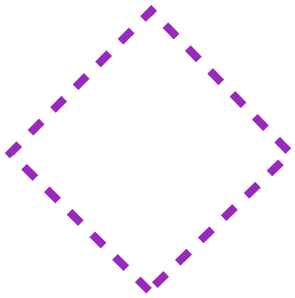

TRAPEZOIDS:

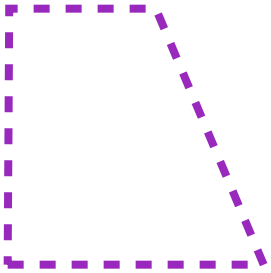

KITES:

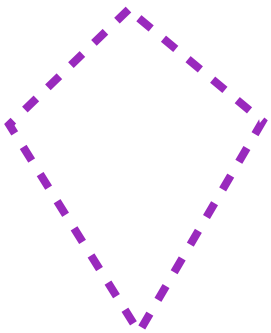

QUADRILATERALS

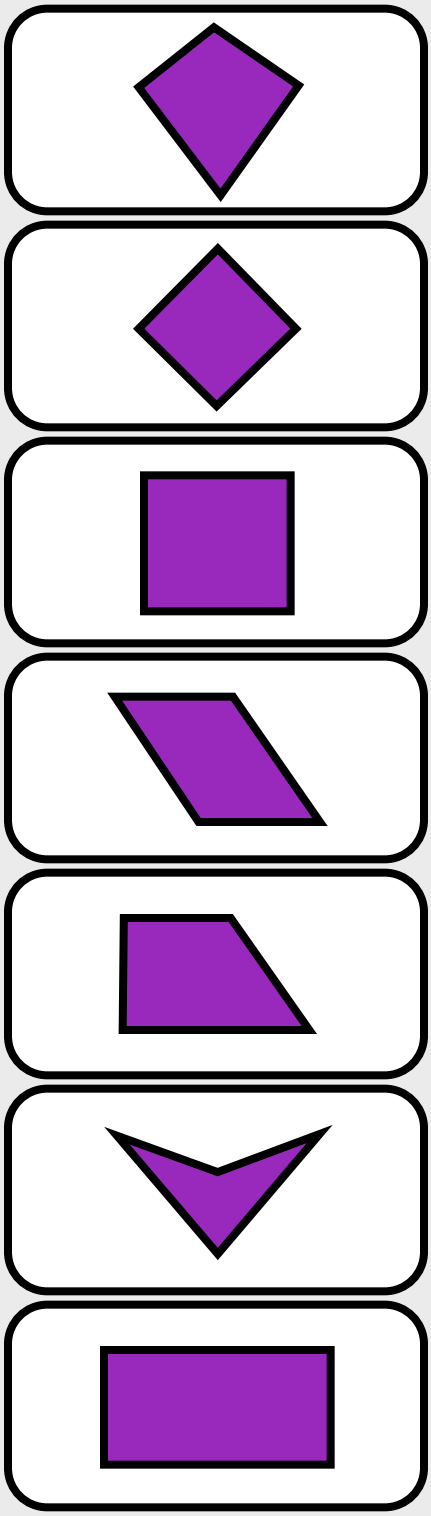

DIRECTIONS: Match the shapes to their names. There may be a few correct answers.

SQUARE

RECTANGLE

PARALLELOGRAM

RHOMBUS

TRAPEZOID

KITE

DART

POLYGONS

SHAPE PROFILE:

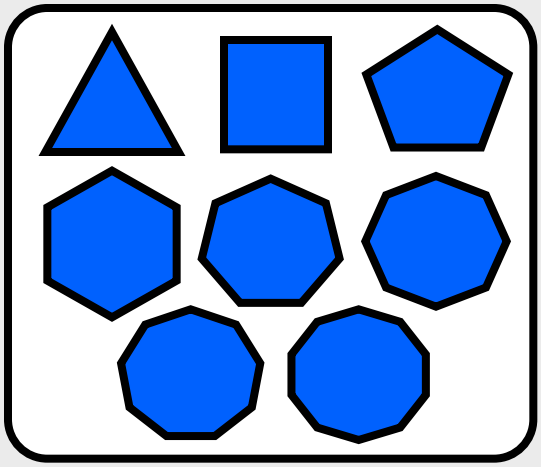

WHAT MAKES A POLYGON?

1. It must be a closed figure.
2. It must have 3 or more lines.
3. It must have 3 or more angles.

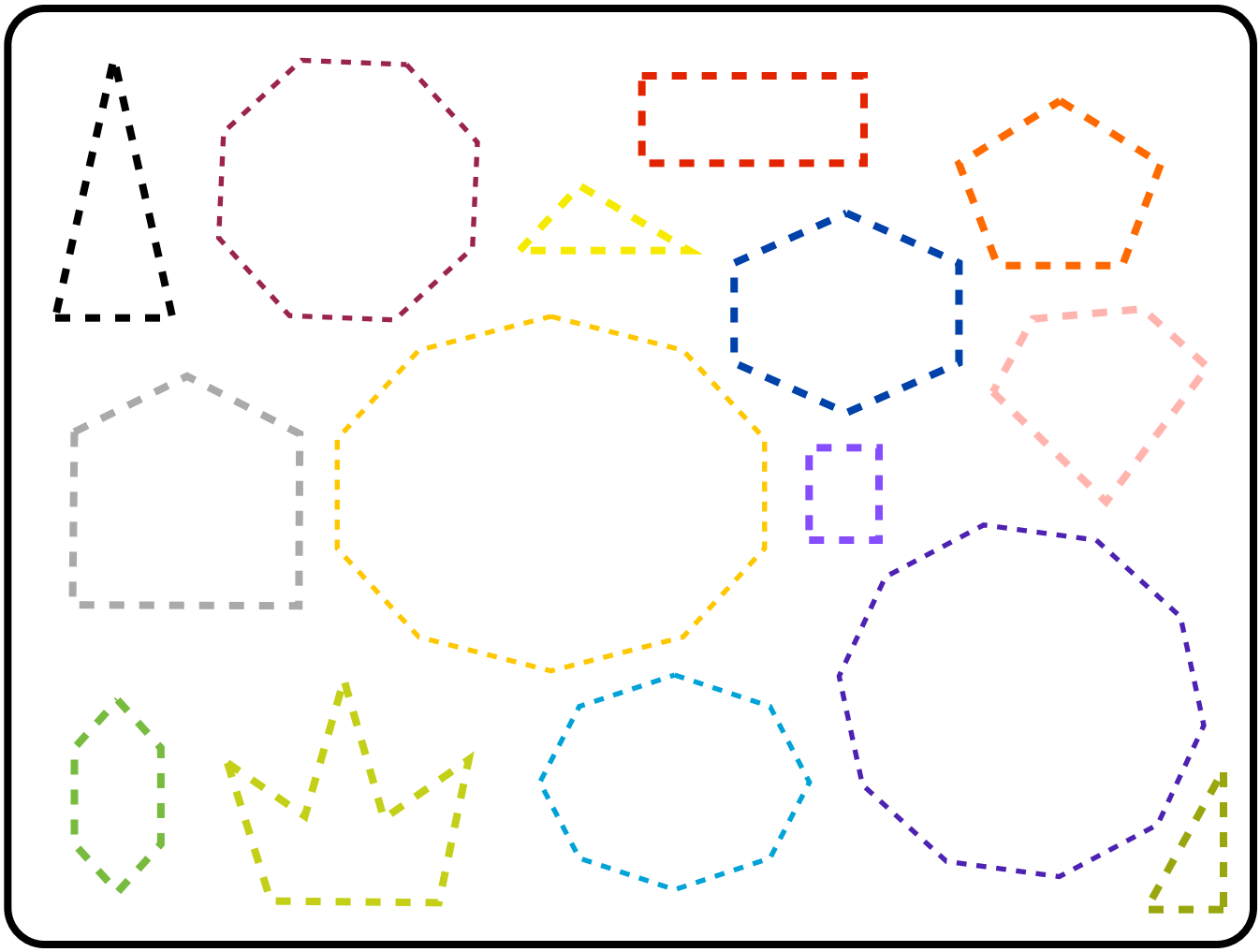

DIRECTIONS: Trace all of the polygons and then color them in.

TRIANGLES

SHAPE PROFILE:

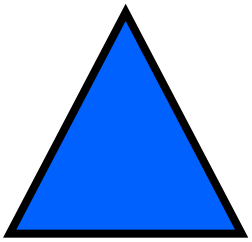

WHAT MAKES A TRIANGLE?

1. It must be a closed figure.
2. It must have 3 straight lines.
3. It must have 3 angles of any measure.
4. The interior angles add up to 180 degrees.

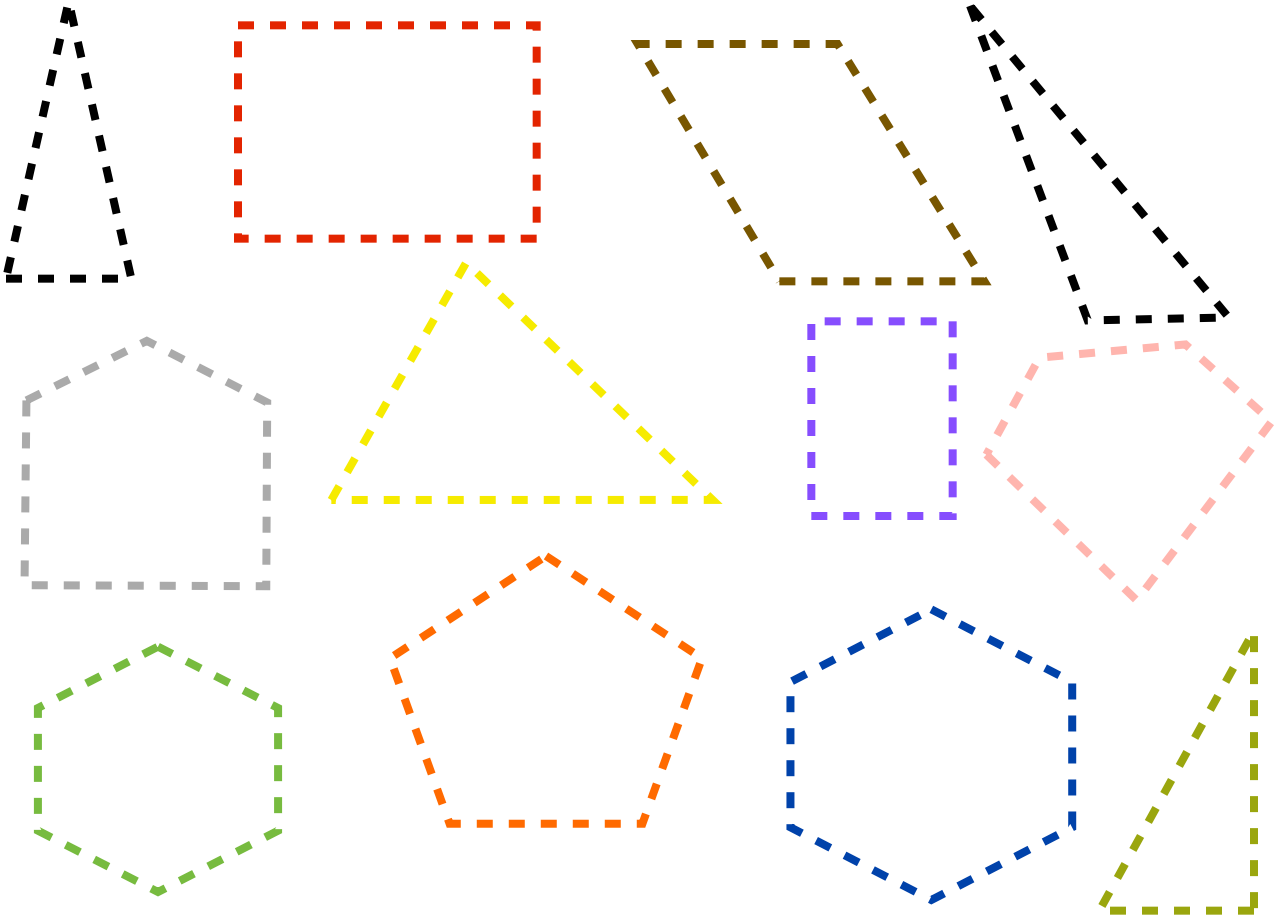

DIRECTIONS: Trace and color in ONLY the triangles.

TRIANGLES

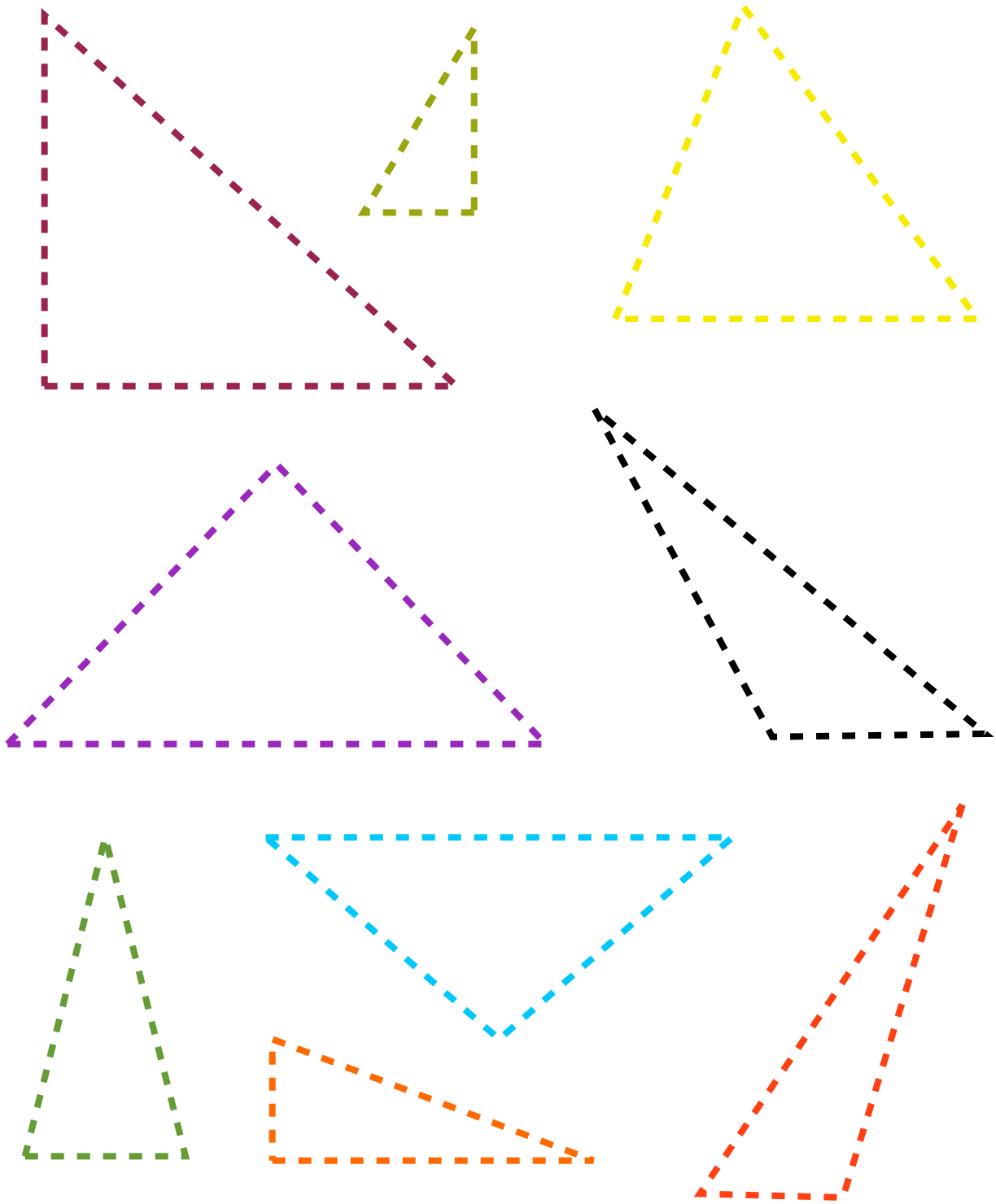

DIRECTIONS: Trace and color in the triangles.

QUADRILATERALS

SHAPE PROFILE:

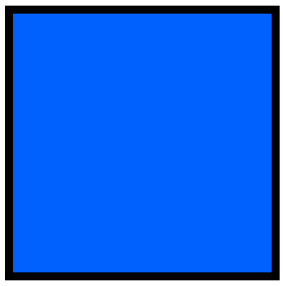

WHAT MAKES A QUADRILATERAL?

1. It must be a closed figure.
2. It must have 4 straight lines.
3. It must have 4 angles of any measure.
4. The sides can be any length.
5. It may or may not have parallel sides.
6. The interior angles add up to 360 degrees.

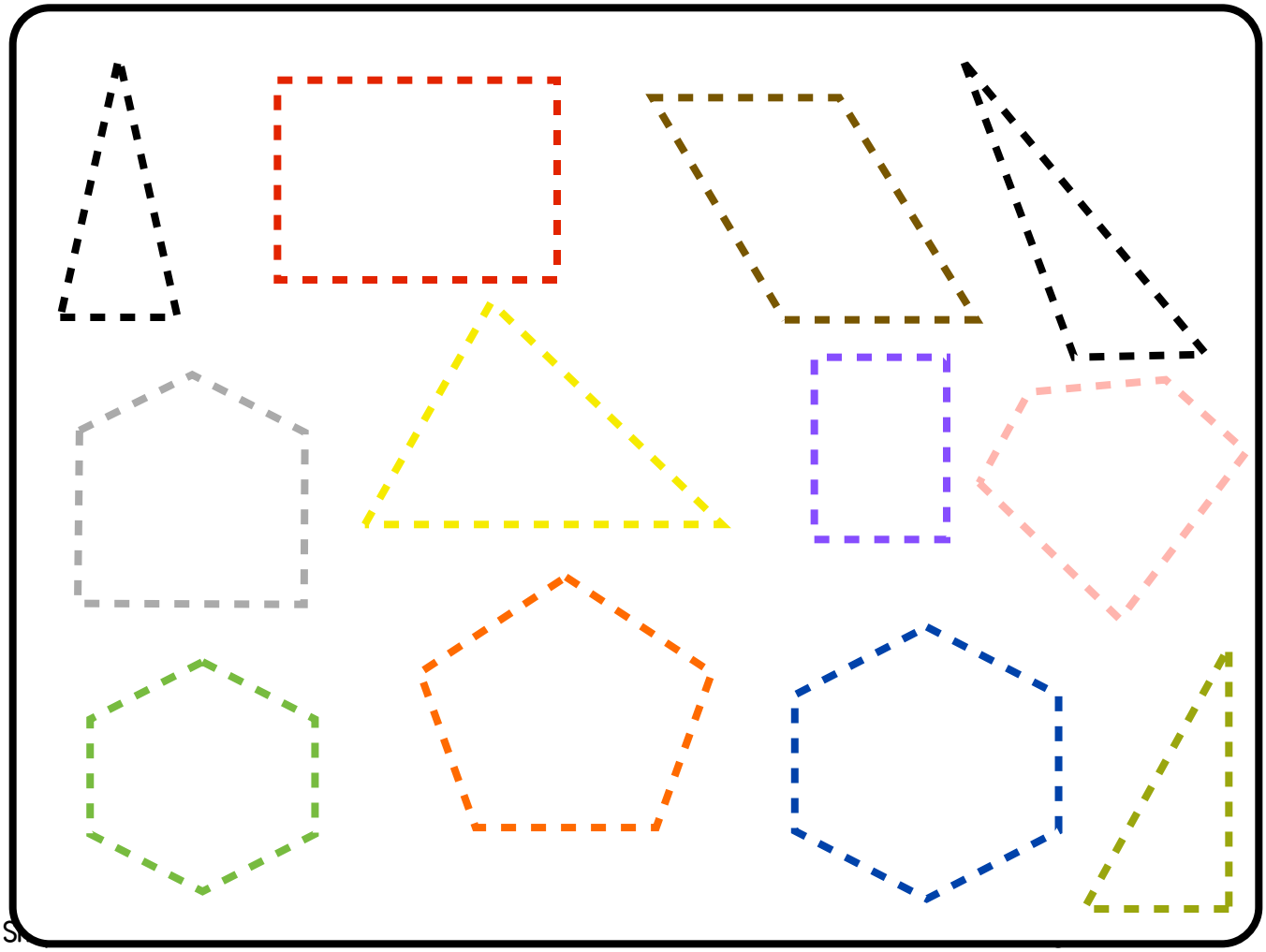

DIRECTIONS: Trace and color in ONLY the quadrilaterals.

QUADRILATERALS

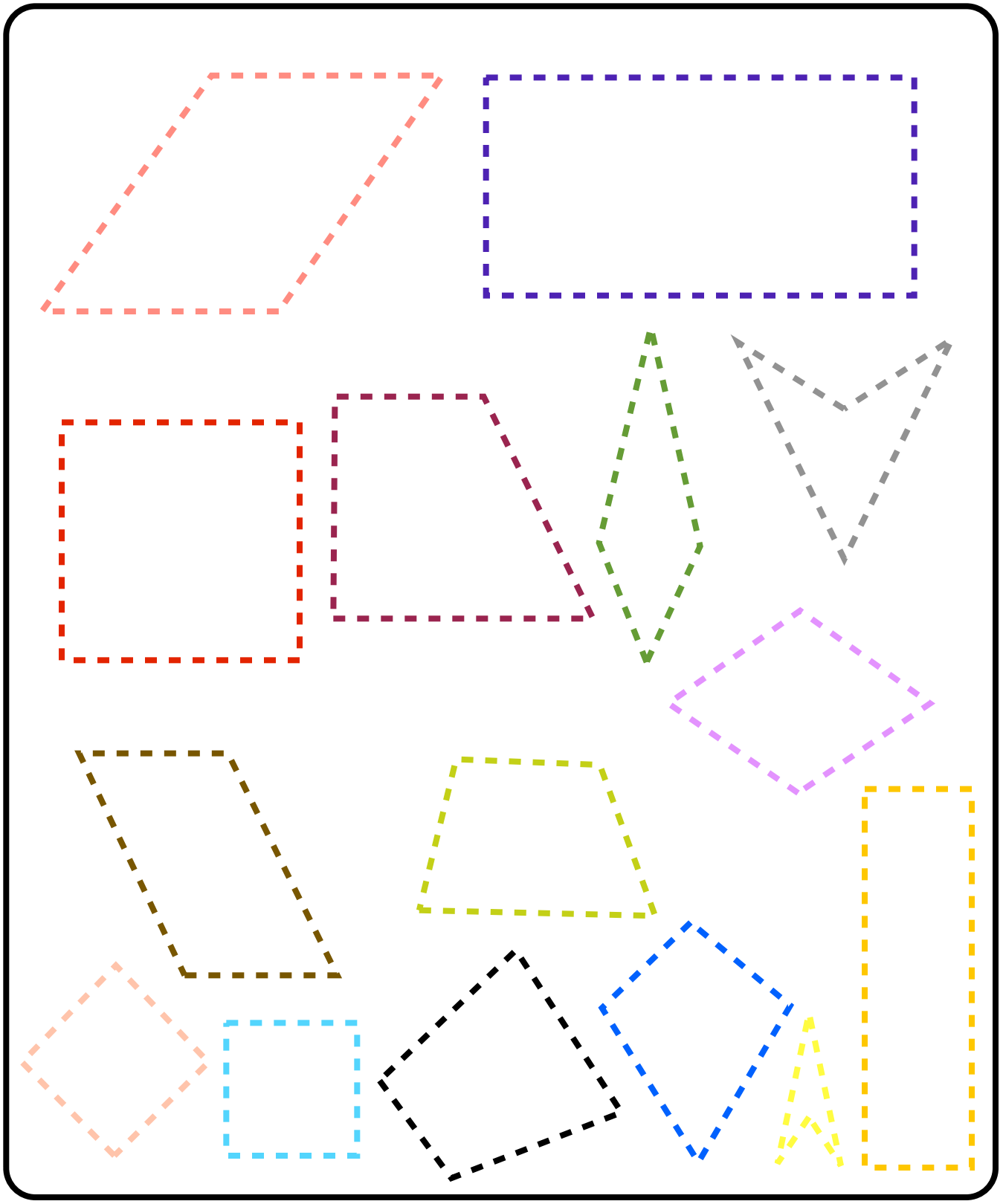

DIRECTIONS: Trace and color in the quadrilaterals.

PENTAGONS

SHAPE PROFILE:

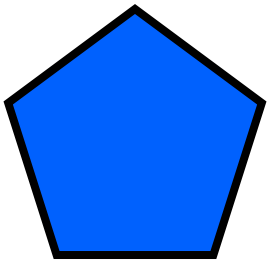

WHAT MAKES A PENTAGON?

1. It must be a closed figure.
2. It must have 5 straight lines.
3. The lines can be any length.
3. It must have 5 angles.
4. The angles can be any measure.
5. There may be 1 set of parallel sides.
6. The interior angles add up to 540 degrees.

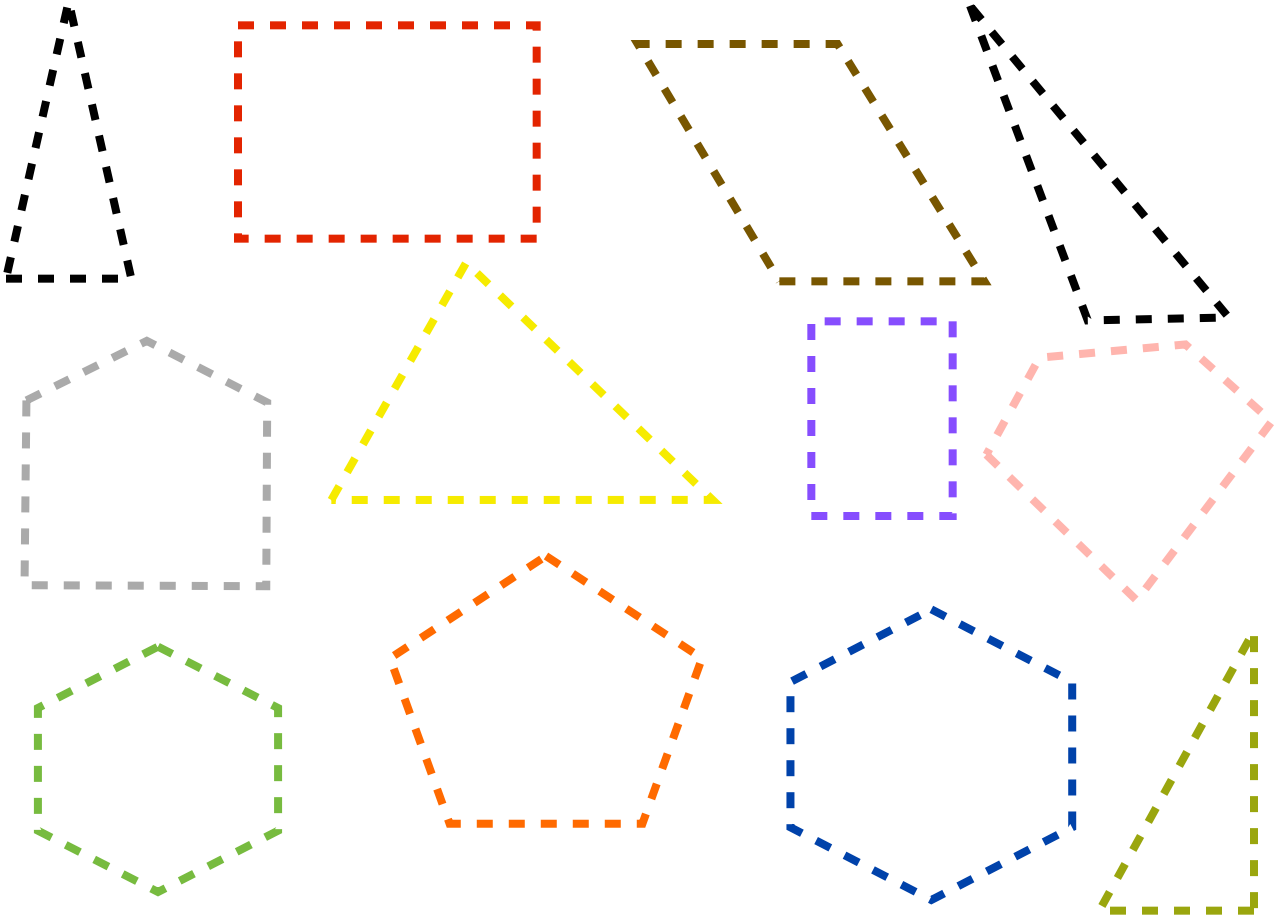

DIRECTIONS: Trace and color in ONLY the pentagons.

PENTAGONS

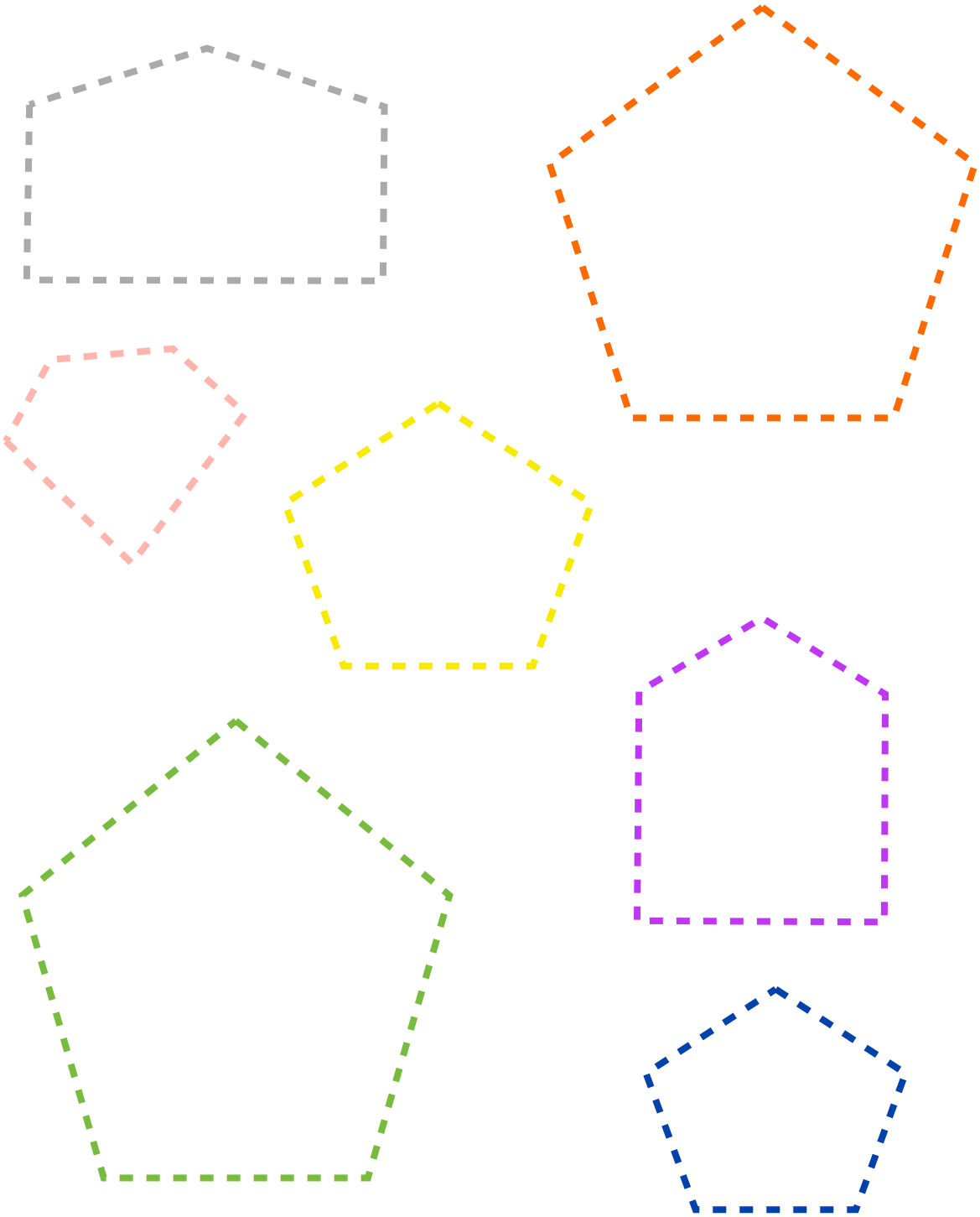

DIRECTIONS: Trace and color in the pentagons.

HEXAGONS

SHAPE PROFILE:

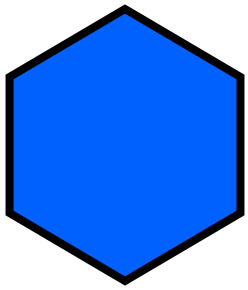

WHAT MAKES A HEXAGON?

1. It must be a closed figure.
2. It must have 6 straight lines.
3. The lines can be any length.
3. It must have 6 angles.
4. The angles can be any measure.
5. There may be 1 or more sets of parallel sides.
6. The interior angles add up to 720 degrees.

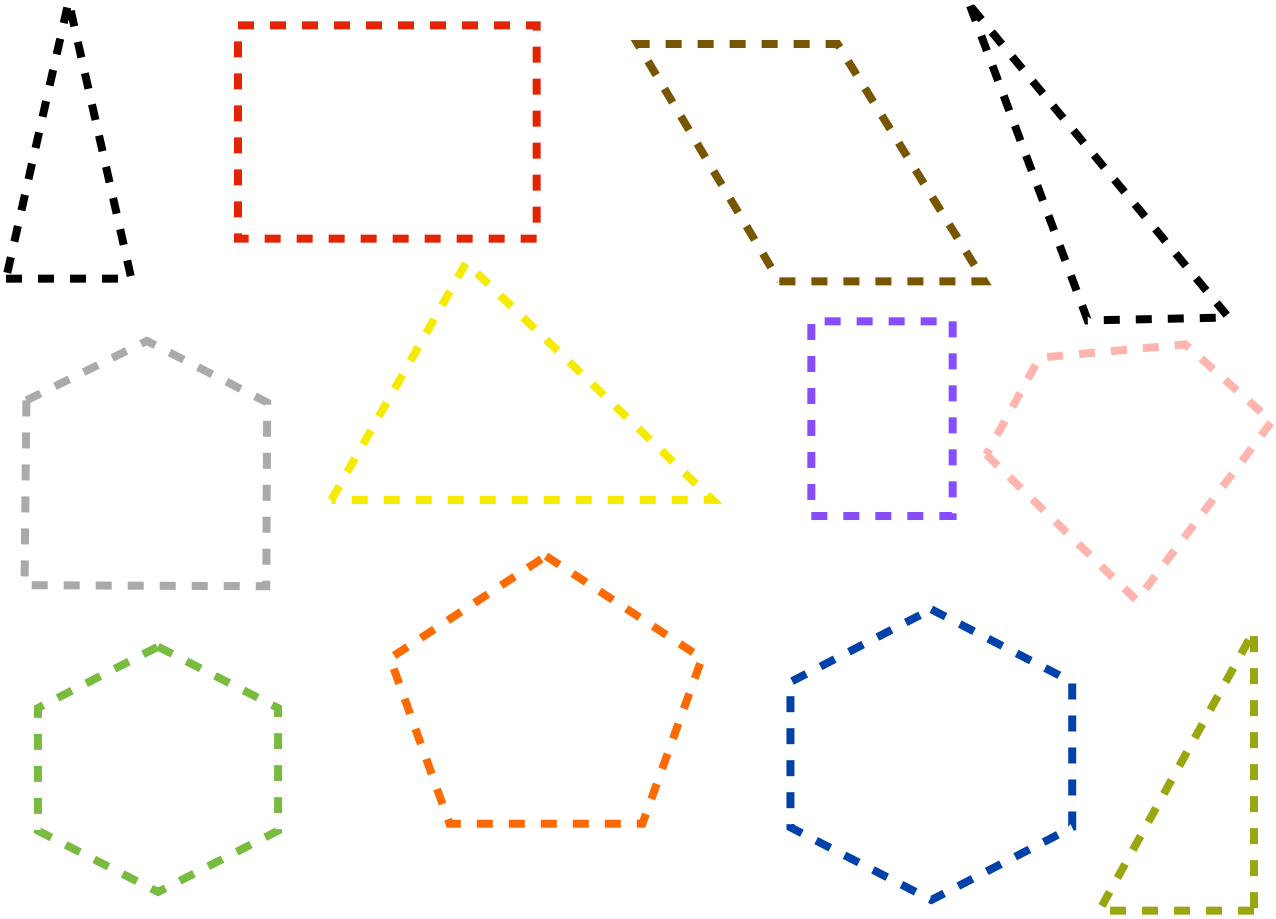

DIRECTIONS: Trace and color in ONLY the hexagons.

HEXAGONS

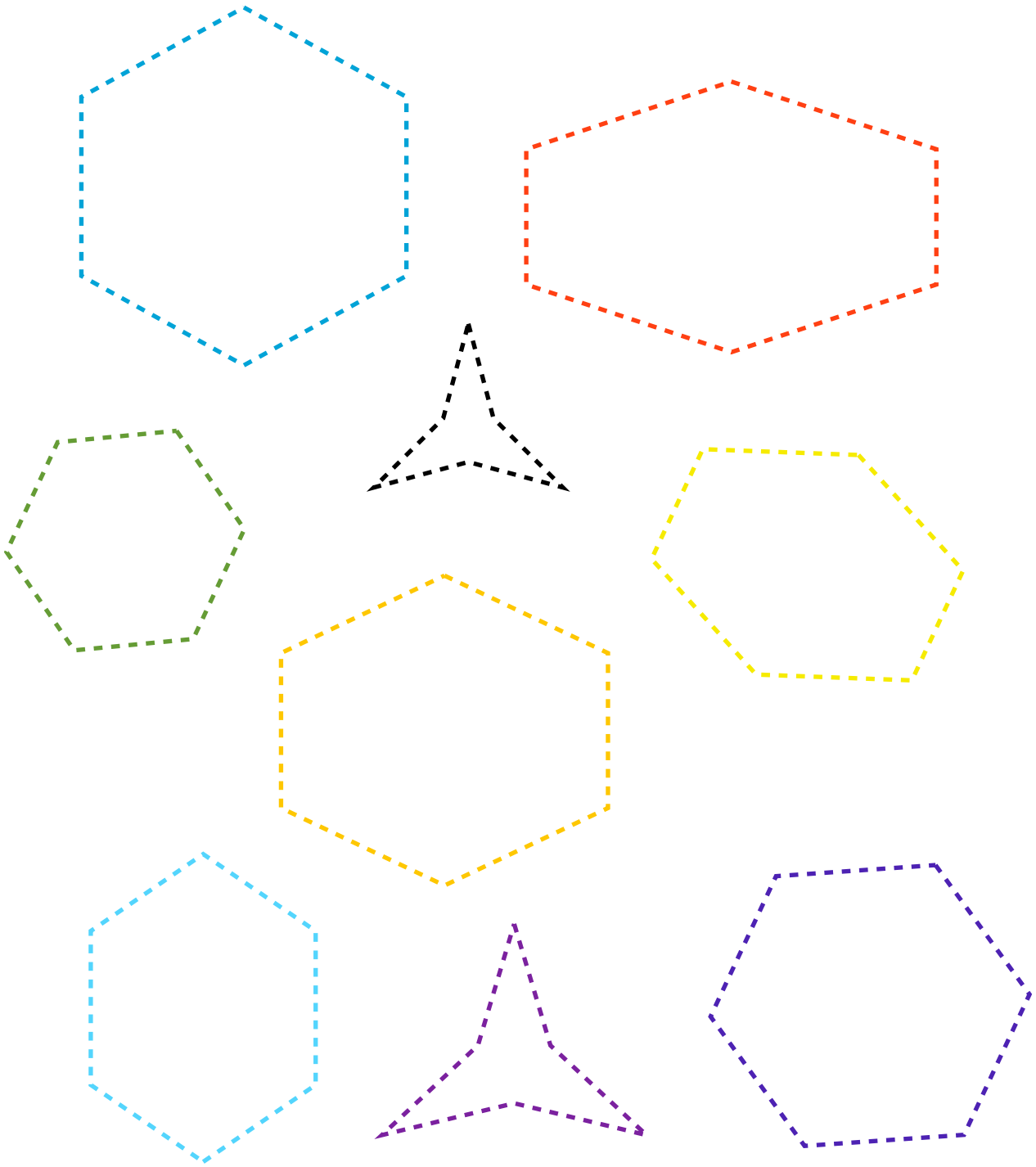

DIRECTIONS: Trace and color in the hexagons.

HEPTAGONS

SHAPE PROFILE:

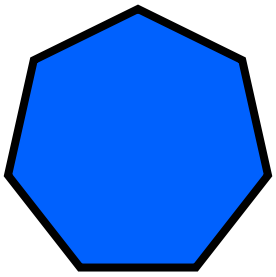

WHAT MAKES A HEPTAGON?

1. It must be a closed figure.
2. It must have 7 straight lines.
3. The lines can be any length.
3. It must have 7 angles.
4. The angles can be any measure.
5. There may be 1 or more sets of parallel sides.
6. The interior angles add up to 900 degrees.

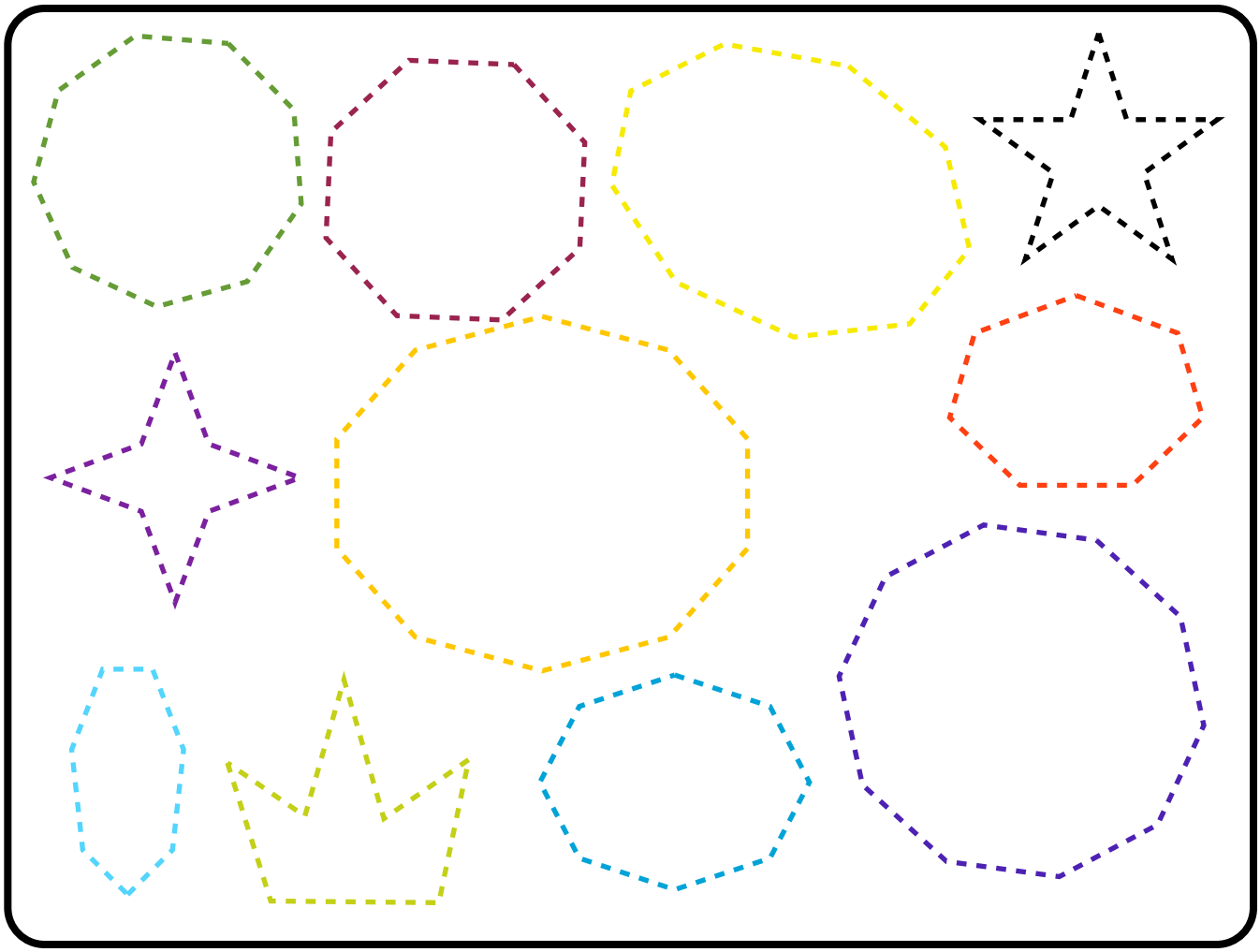

DIRECTIONS: Trace and color in ONLY the heptagons.

HEPTAGONS

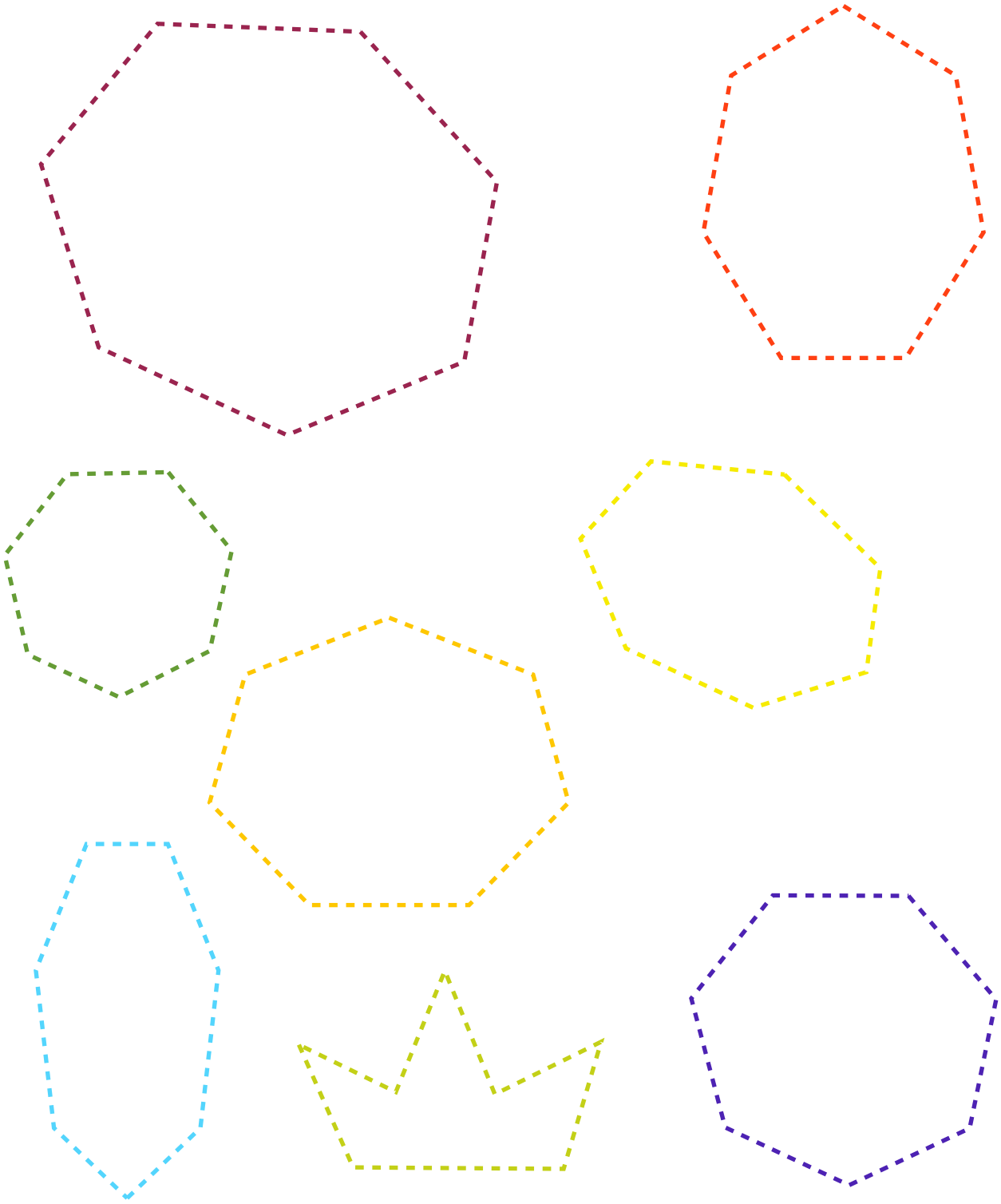

DIRECTIONS: Trace and color in the heptagons.

OCTAGONS

SHAPE PROFILE:

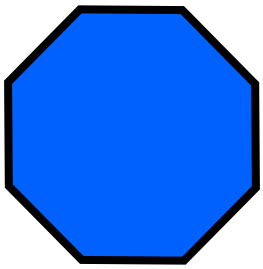

WHAT MAKES AN OCTAGON?

1. It must be a closed figure.
2. It must have 8 straight lines.
3. The lines can be any length.
3. It must have 8 angles.
4. The angles can be any measure.
5. There may be 1 or more sets of parallel sides.
6. The interior angles add up to 1080 degrees.

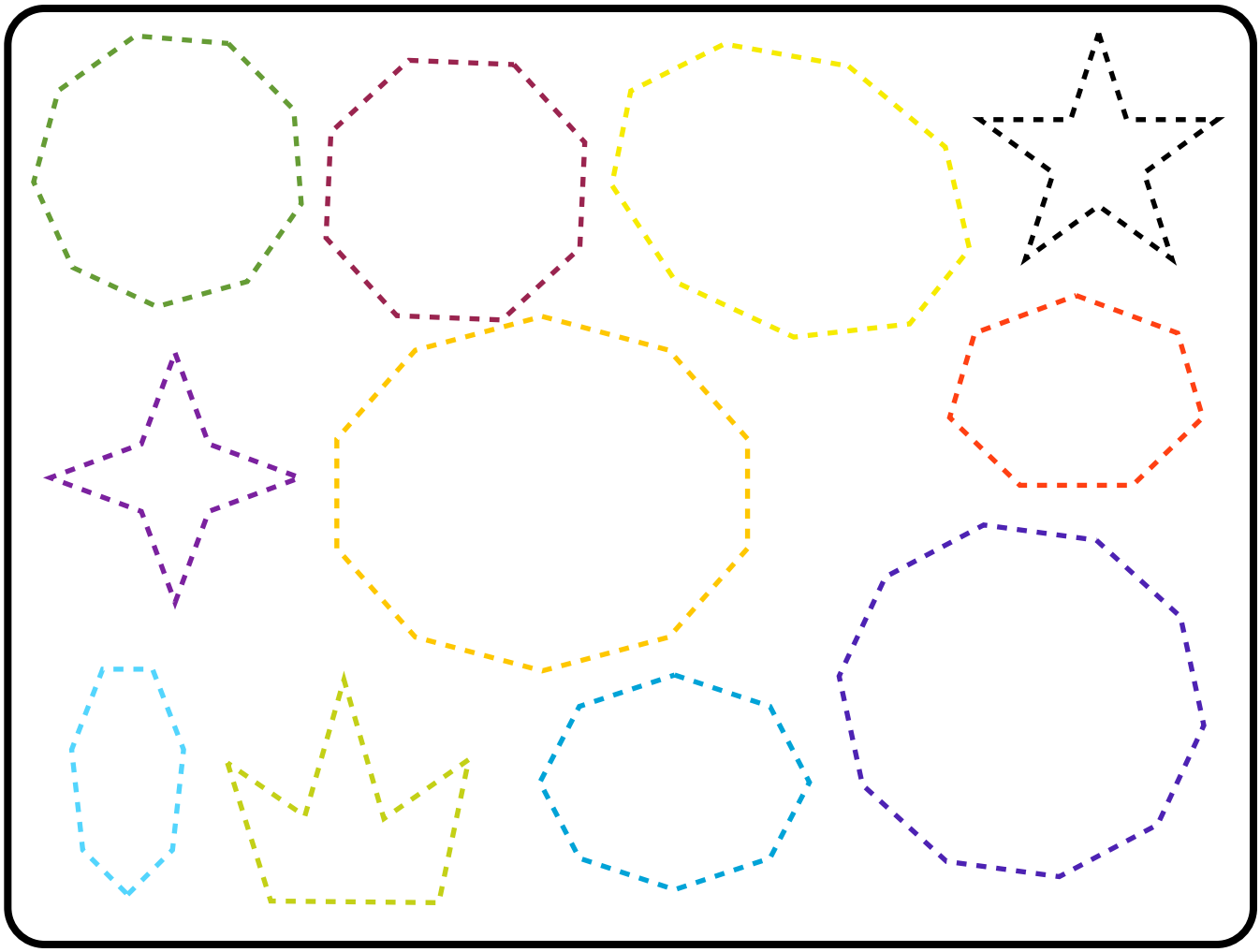

DIRECTIONS: Trace and color in ONLY the octagons.

OCTAGONS

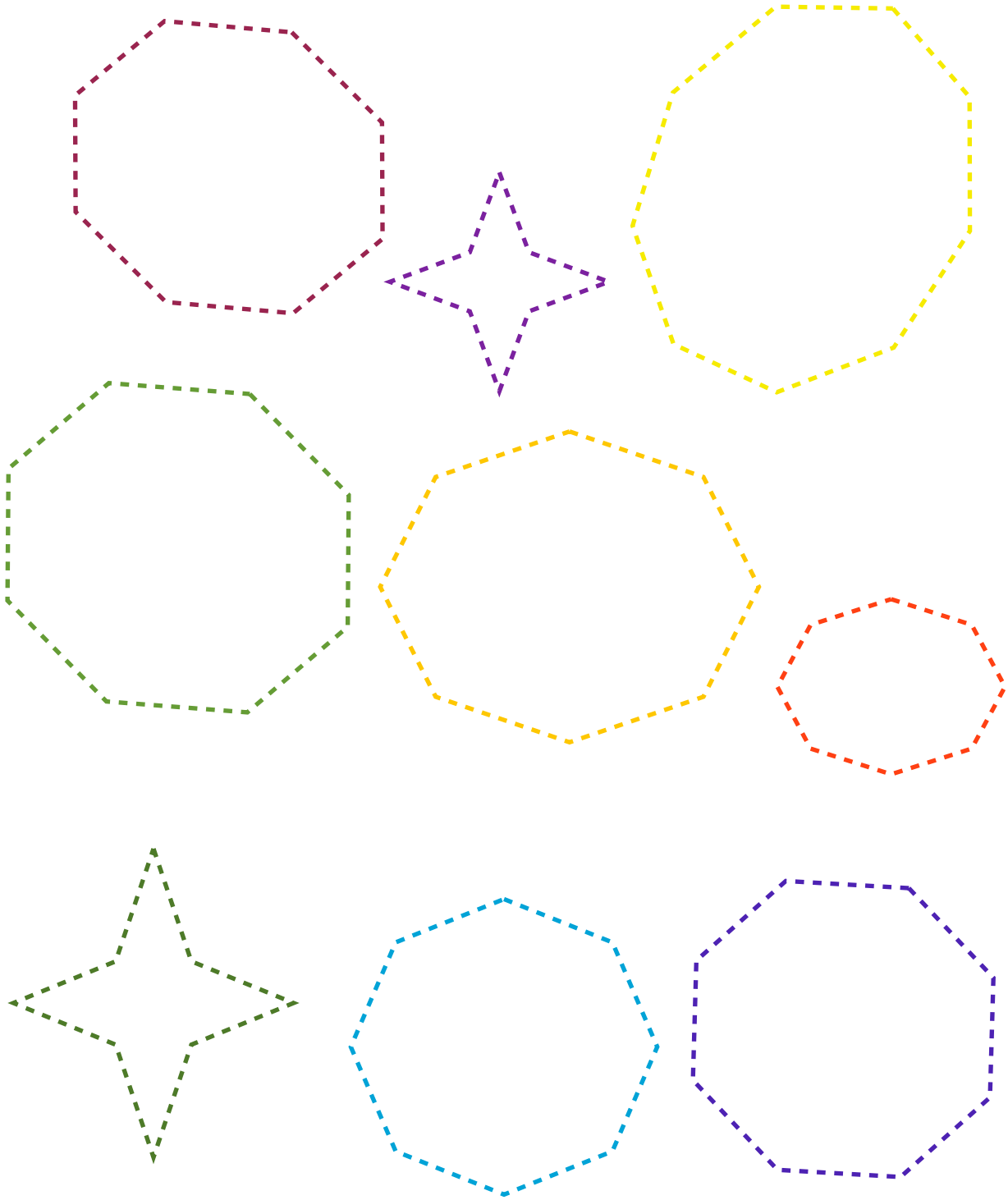

DIRECTIONS: Trace and color in the octagons.

NONAGONS

SHAPE PROFILE:

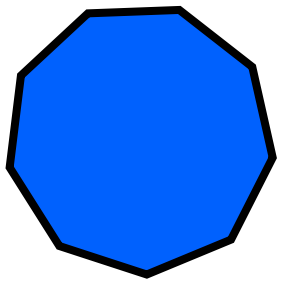

WHAT MAKES AN NONAGON?

1. It must be a closed figure.
2. It must have 9 straight lines.
3. The lines can be any length.
3. It must have 9 angles.
4. The angles can be any measure.
5. There may be 1 or more sets of parallel sides.
6. The interior angles add up to 1260 degrees.

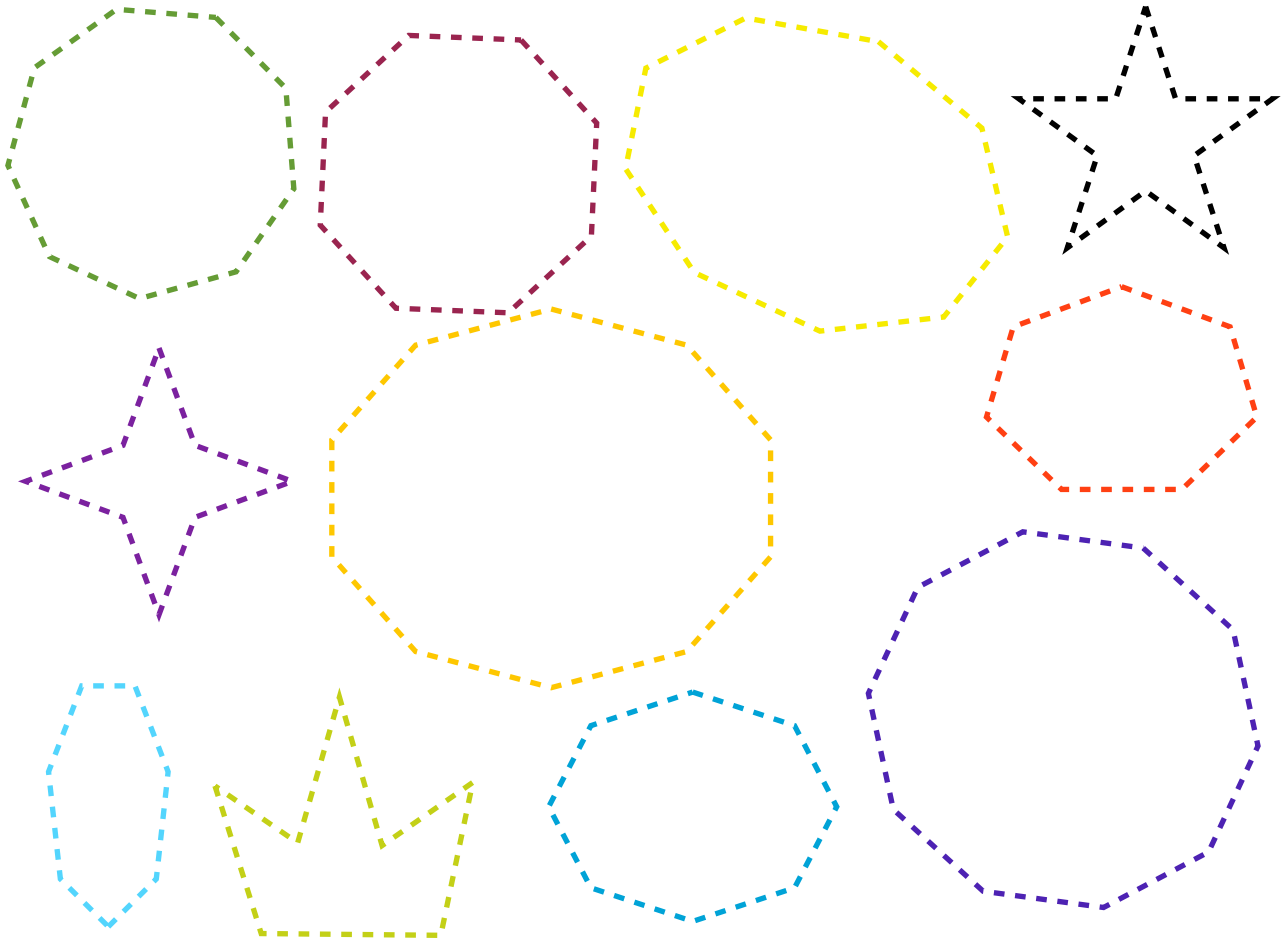

DIRECTIONS: Trace and color in ONLY the nonagons.

NONAGONS

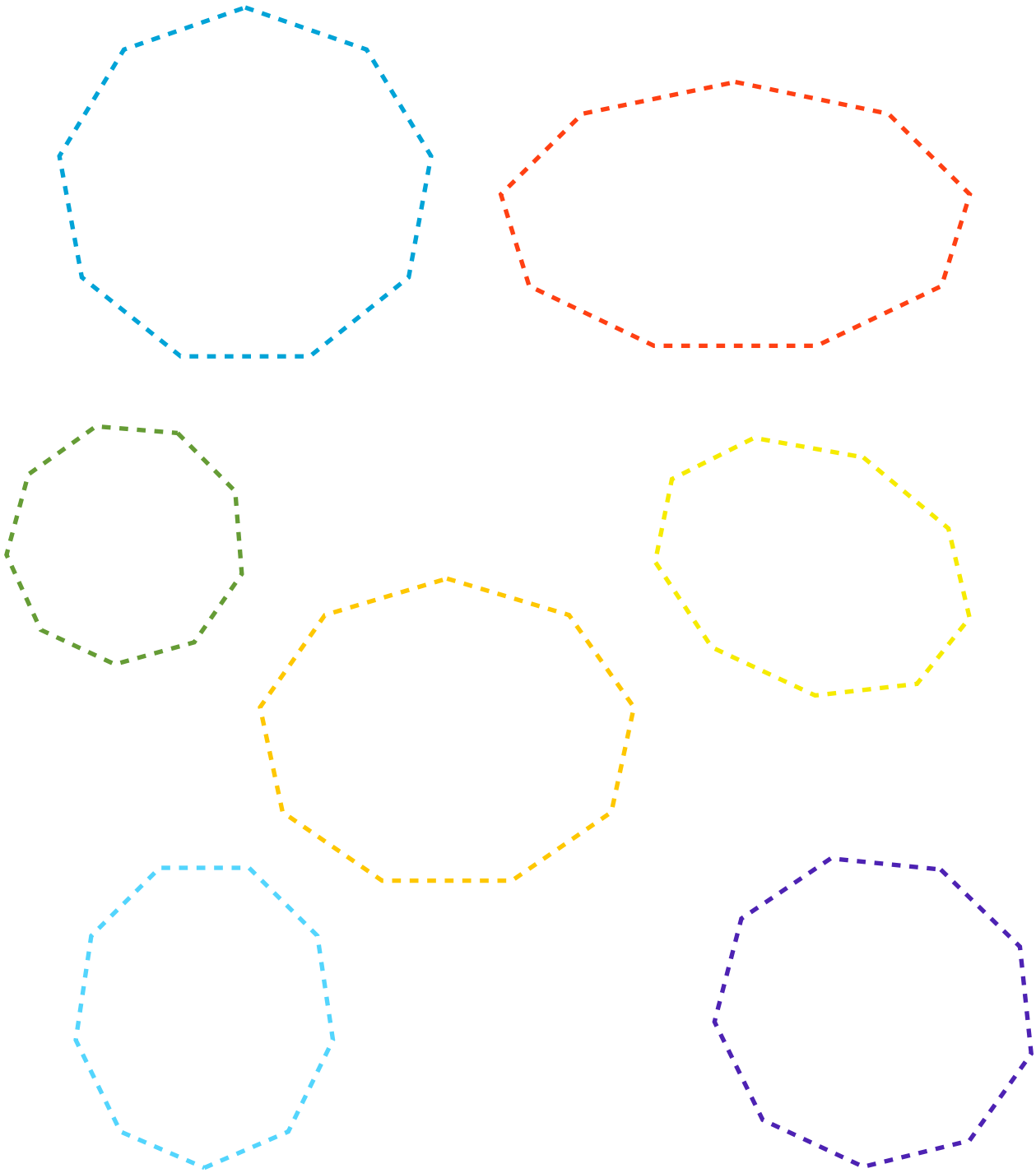

DIRECTIONS: Trace and color in the nonagons.

DECAGONS

SHAPE PROFILE:

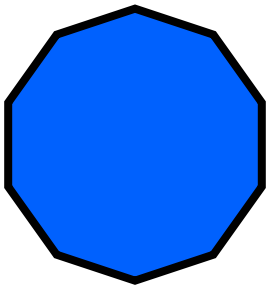

WHAT MAKES A DECAGON?

1. It must be a closed figure.
2. It must have 10 straight lines.
3. The lines can be any length.
3. It must have 10 angles.
4. The angles can be any measure.
5. There may be 1 or more sets of parallel sides.
6. The interior angles add up to 1440 degrees.

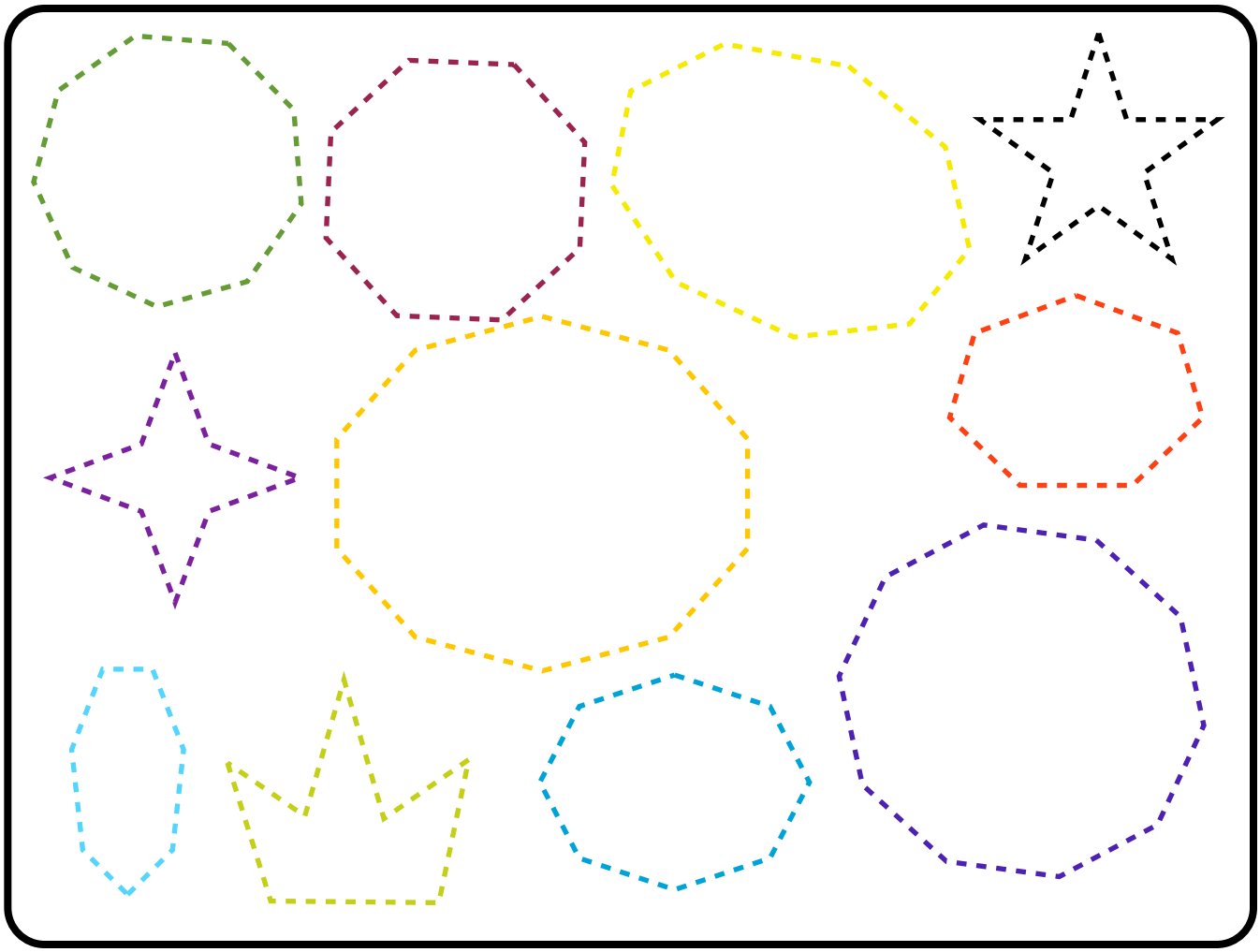

DIRECTIONS: Trace and color in ONLY the decagons.

DECAGONS

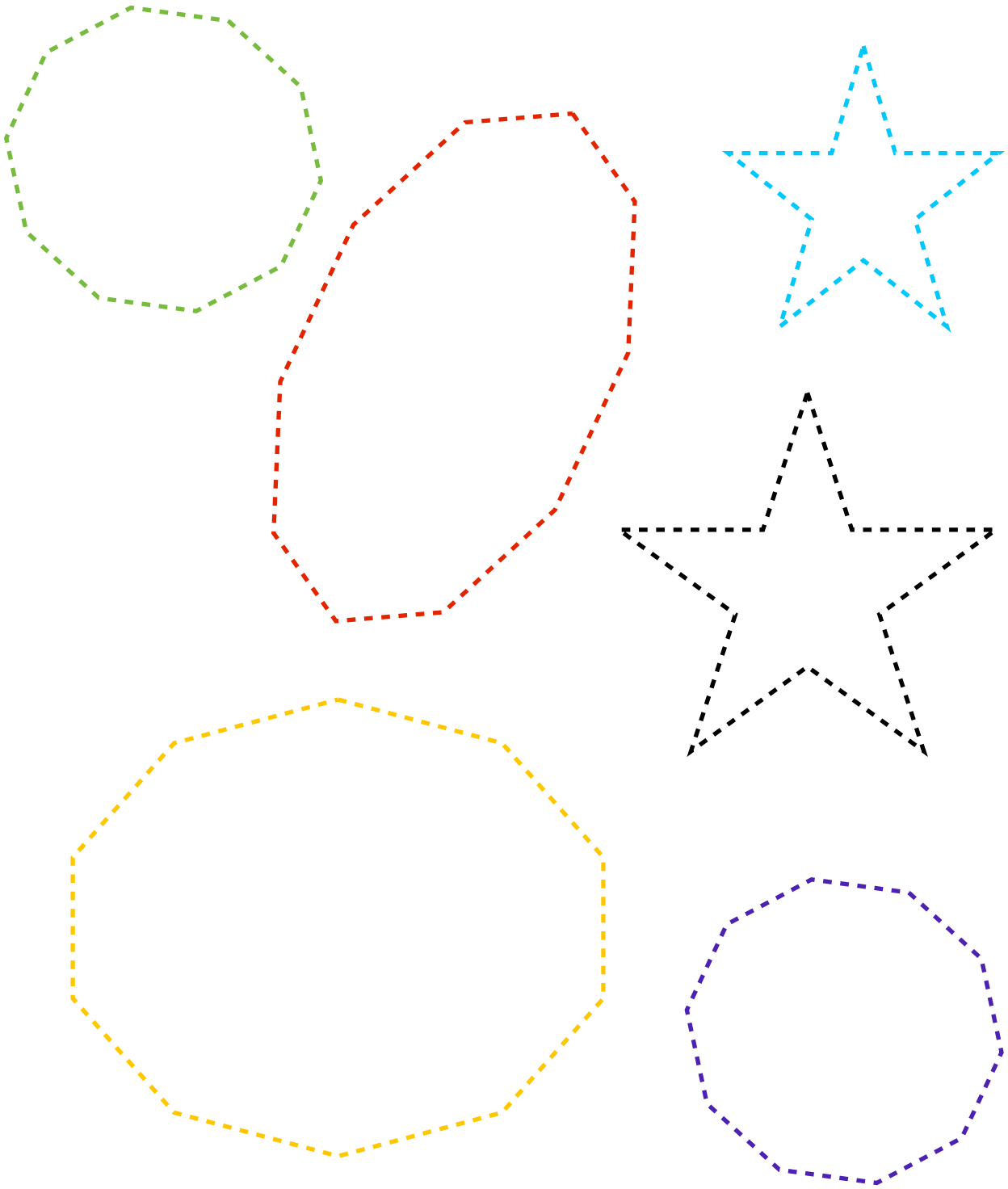

DIRECTIONS: Trace and color in the decagons.

POLYGONS

DIRECTIONS: Draw an example of each shape.

TRIANGLE:

QUADRILATERAL:

PENTAGON:

HEXAGON:

HEPTAGON:

OCTAGON:

NONAGON:

DECAGON:

DRAW YOUR OWN:

POLYGONS

DIRECTIONS: Trace one of each shape. Then draw two more on your own.

TRIANGLES:

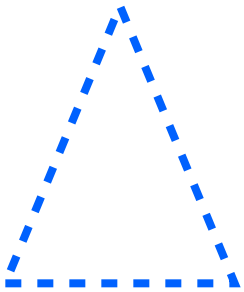

QUADRILATERALS:

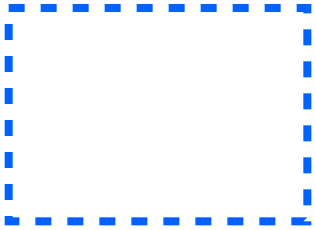

PENTAGONS:

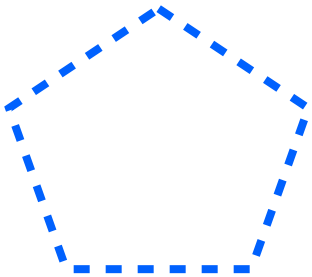

POLYGONS

DIRECTIONS: Trace one of each shape. Then draw two more on your own.

HEXAGONS:

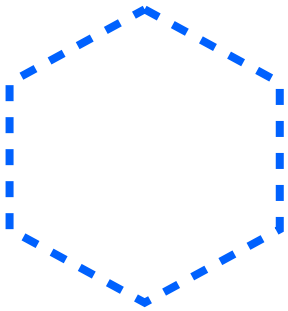

HEPTAGONS:

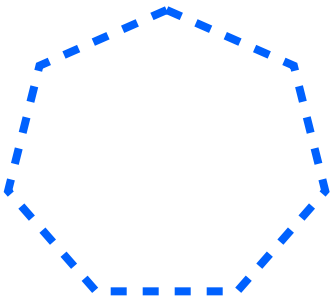

OCTAGONS:

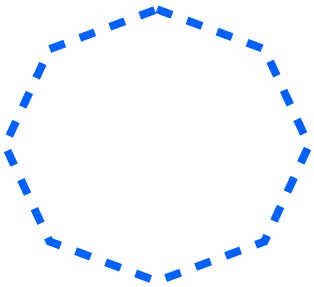

POLYGONS

DIRECTIONS: Trace one of each shape. Then draw two more on your own.

NONAGONS:

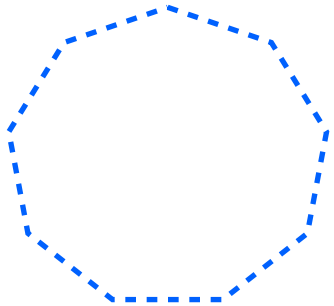

DECAGONS:

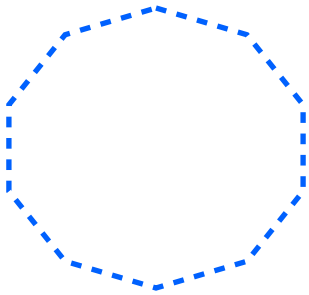

DRAW YOUR OWN:

POLYGONS

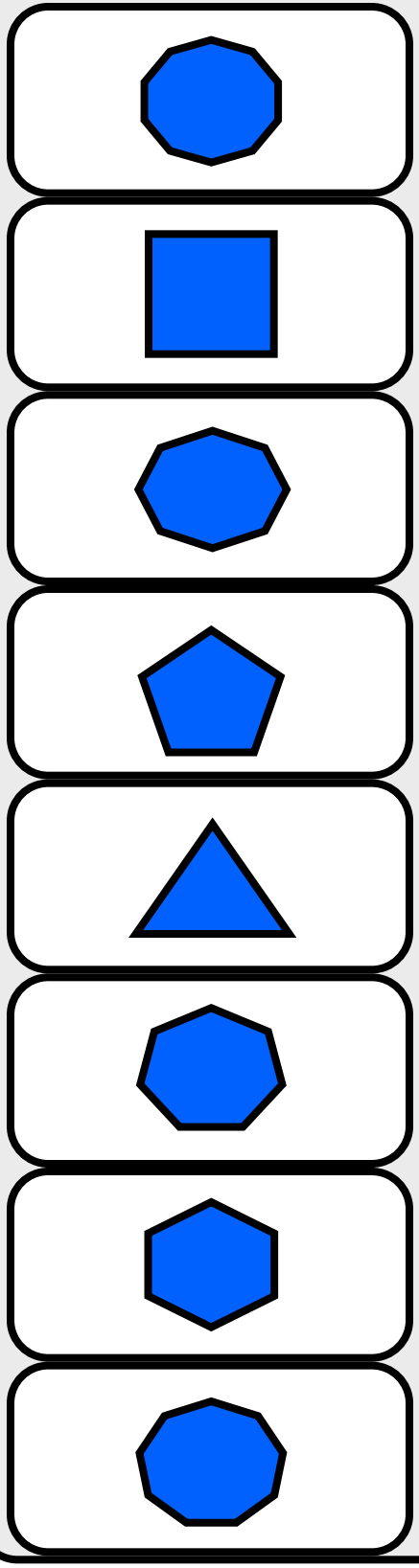

DIRECTIONS: Match the shapes to their names.

TRIANGLE

QUADRILATERAL

PENTAGON

HEXAGON

OCTAGON

DECAGON

HEPTAGON

NONAGON